Rural Training Center – Thailand (RTC-TH)

REEEPP

F 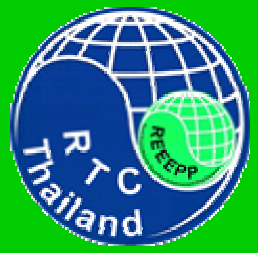 CUS

An innovative, non-traditional community-based environmental education program integrating math, science, geography, English language, and technology lessons for environmental stewardship using interactive experiential learning in outdoor settings at Ban Na Fa Elementary School, Nan Province, Thailand.

© 2007, G.K Lee & S. Lee

BASIC

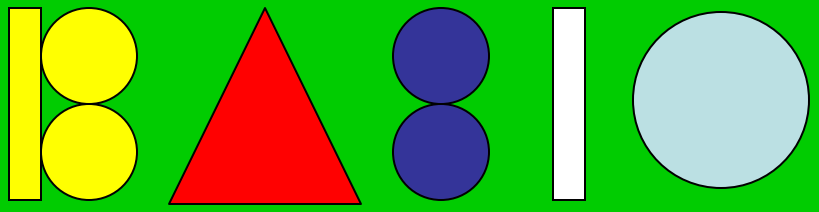

SHAPES

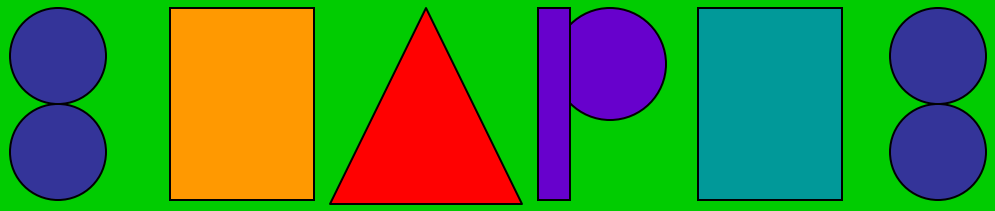

© 2007, G.K Lee & S. Lee

Created by G.K. Lee for the RTC-TH REEEPP

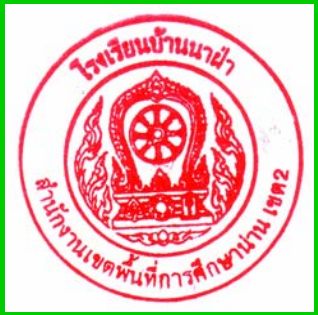

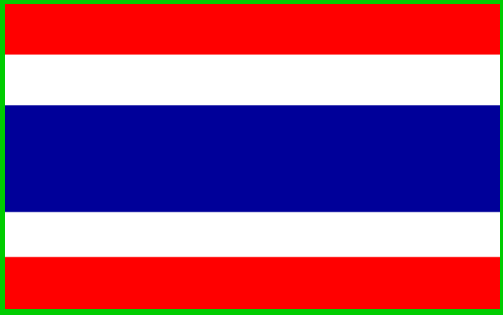

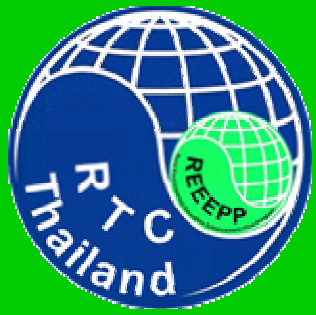

This is an English Language Training module of

REEEPP

Rural Environmental Education Enhancement Pilot Program

presented by

The Rural Training Center-Thailand

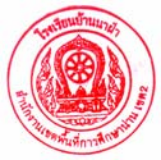

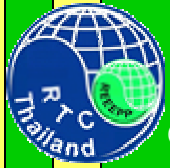

E-mail: rtc2k5@gmail.com

www.neighborhoodlink.com/org/rtct

© 2007, G.K Lee & S. Lee

This is a square.

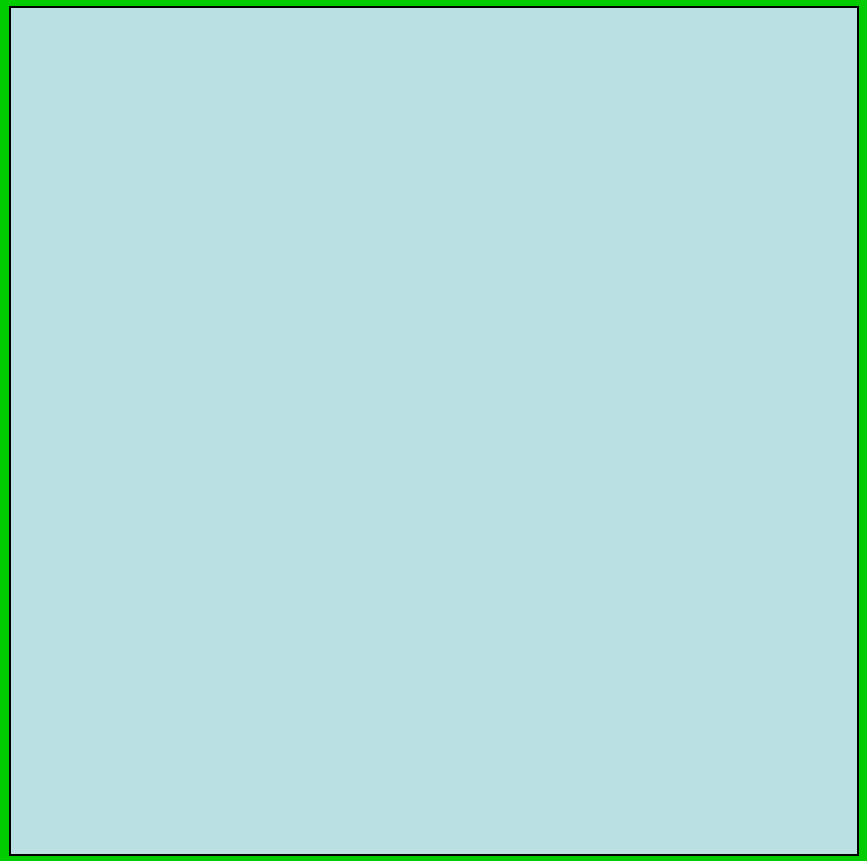

© 2007, G.K Lee & S. Lee

A square has four sides.

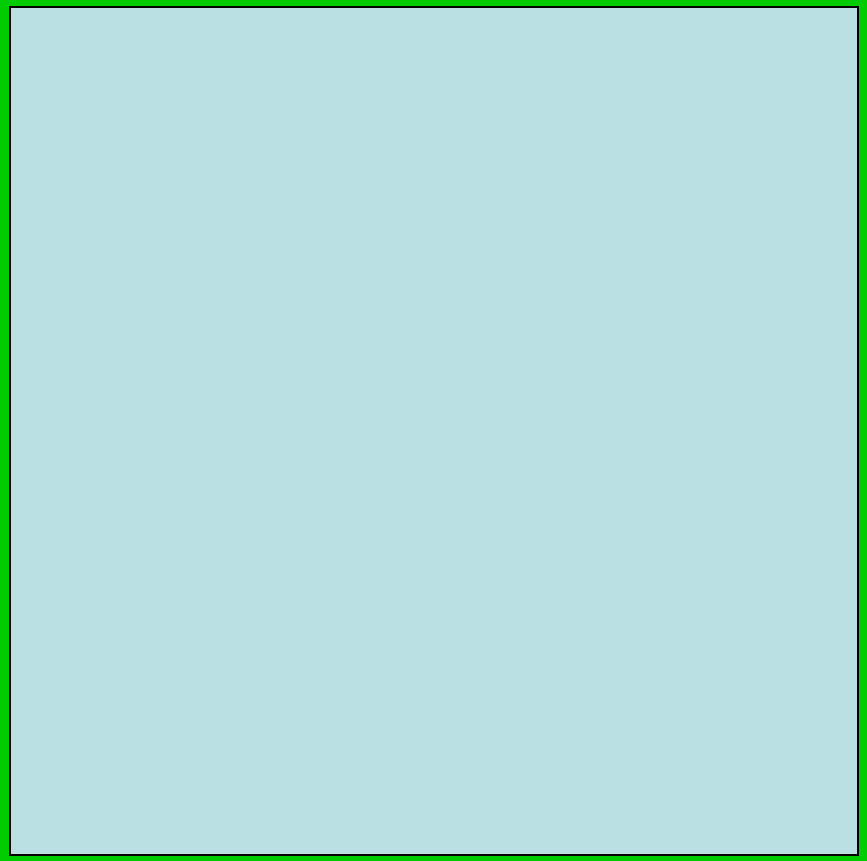

© 2007, G.K Lee & S. Lee

Each side of a square is the same length.

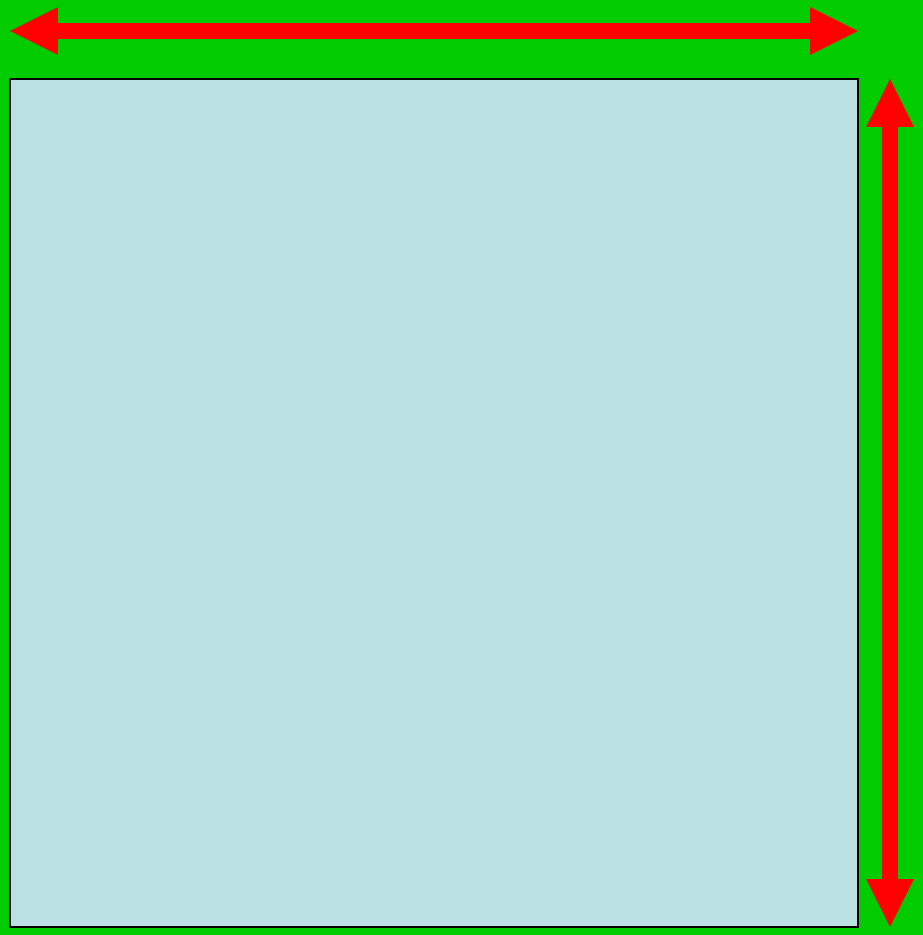

© 2007, G.K Lee & S. Lee

This is a rectangle.

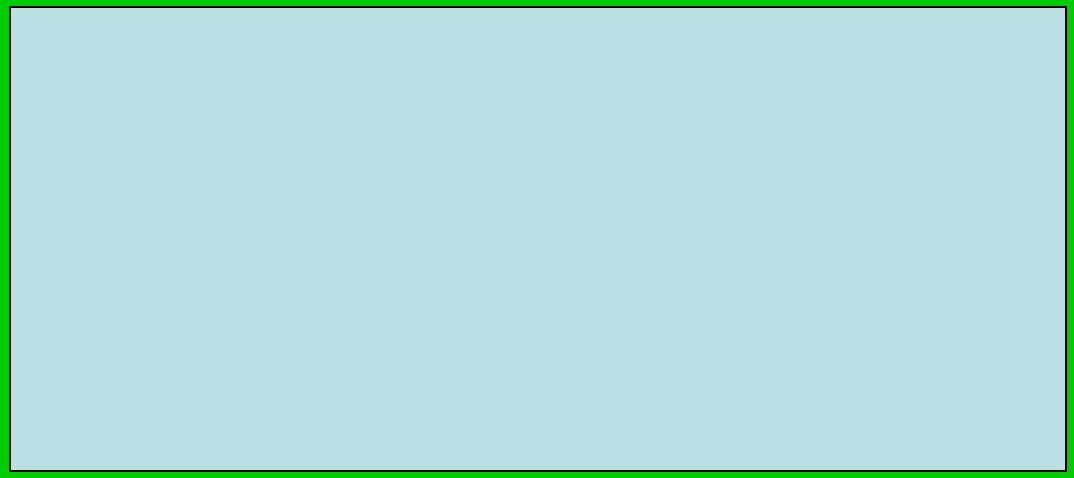

It also has four sides.

But the sides are not all equal.

© 2007, G.K Lee & S. Lee

In a rectangle, only the sides opposite each other are equal.

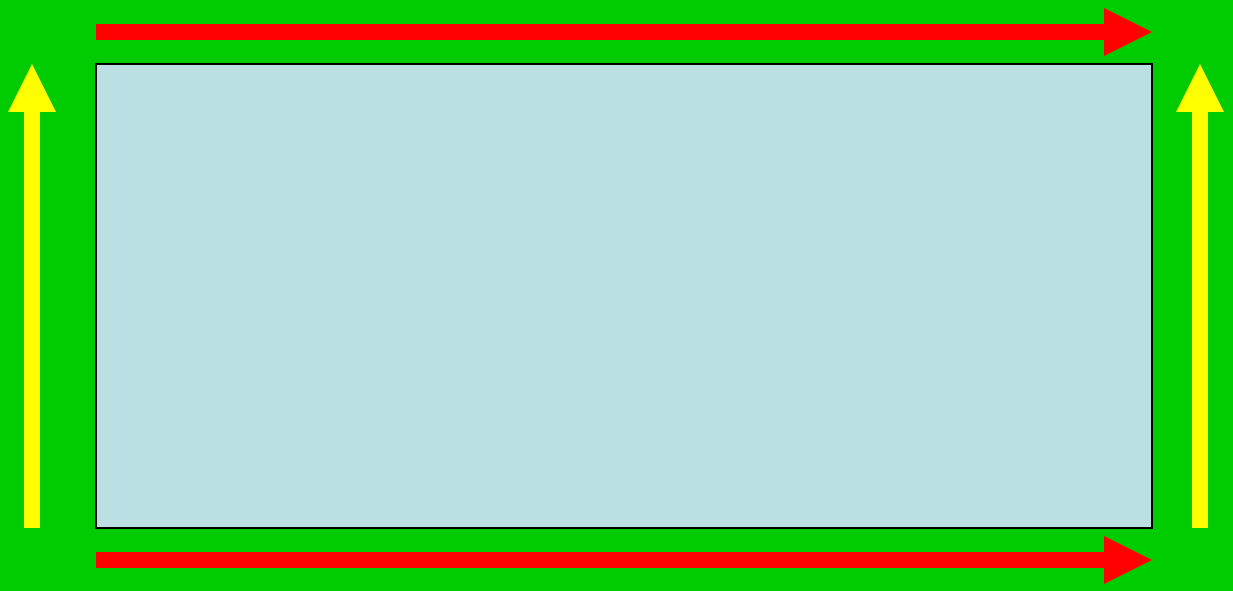

© 2007, G.K Lee & S. Lee

This is a circle.

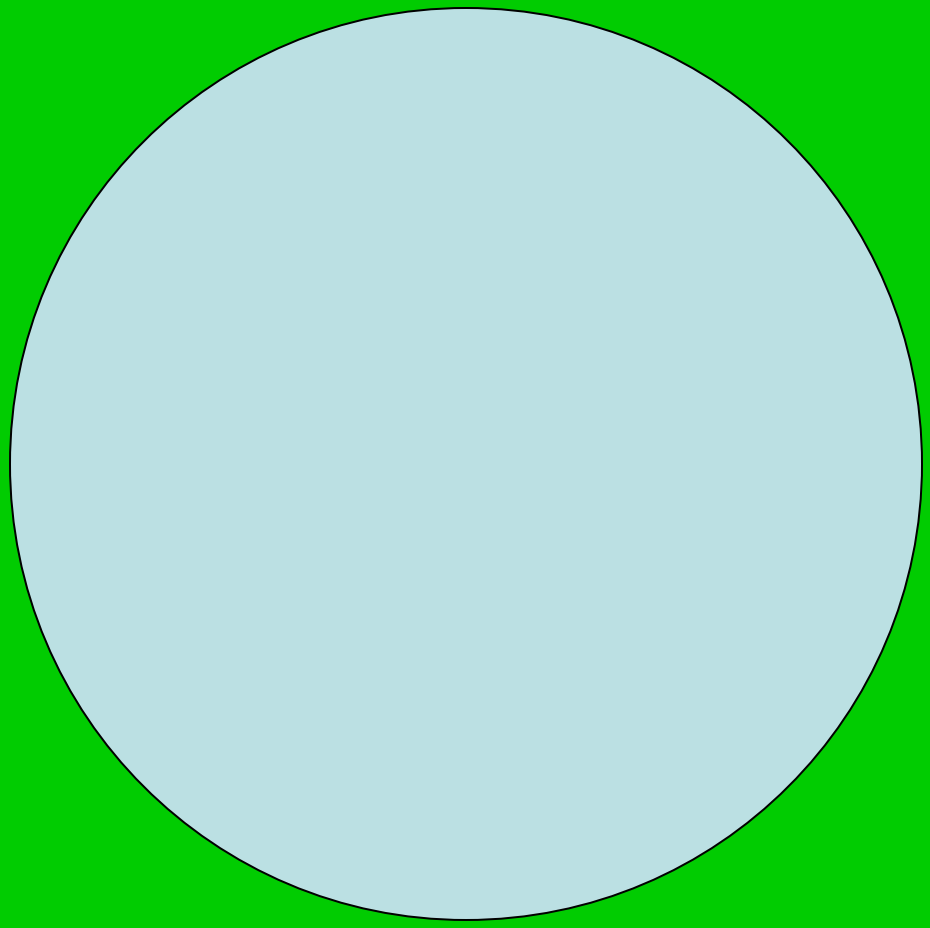

© 2007, G.K Lee & S. Lee

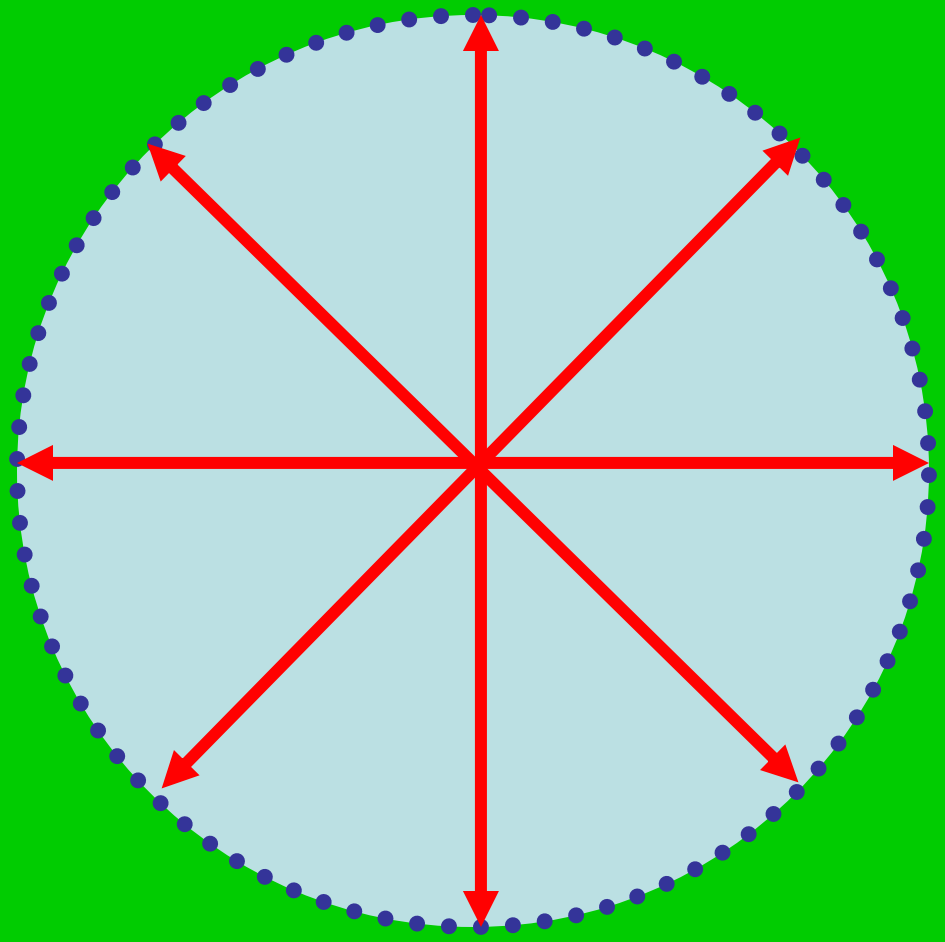

All points on the edge of the circle are the same distance from the center.

© 2007, G.K Lee & S. Lee

This is a triangle.

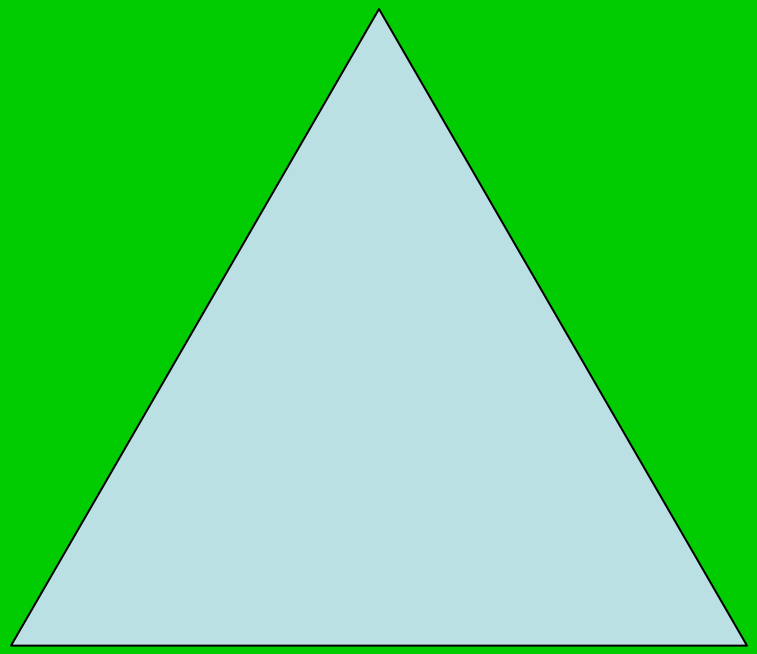

© 2007, G.K Lee & S. Lee

A triangle has three sides.

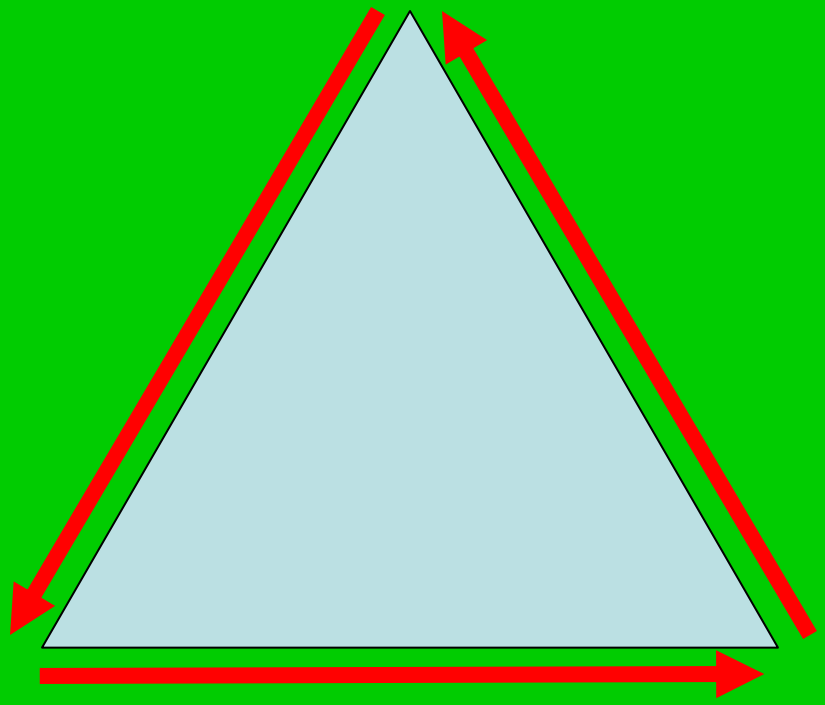

© 2007, G.K Lee & S. Lee

These are all triangles.

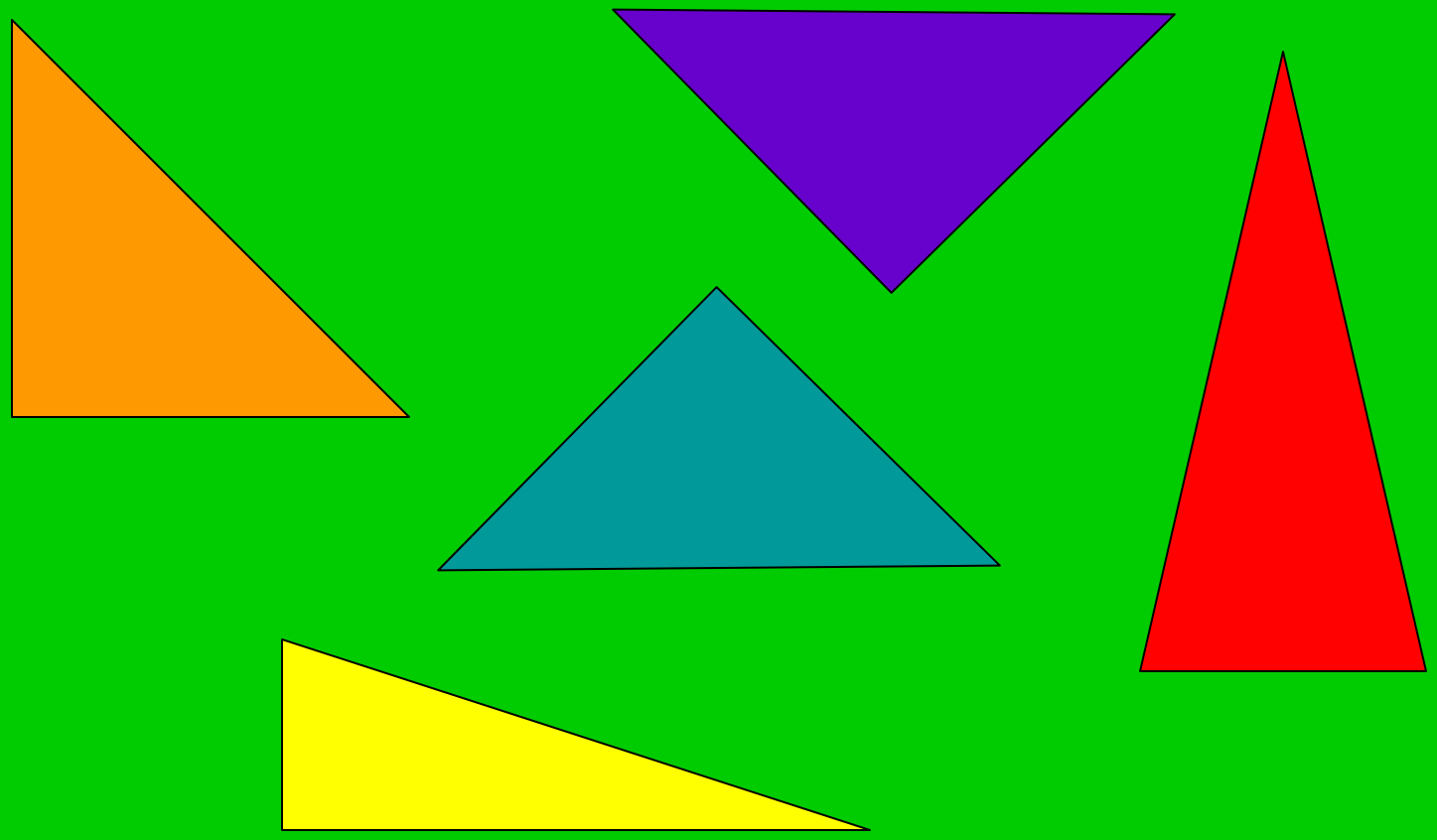

They all have three sides.

© 2007, G.K Lee & S. Lee

Can you find some circles in this symbol?

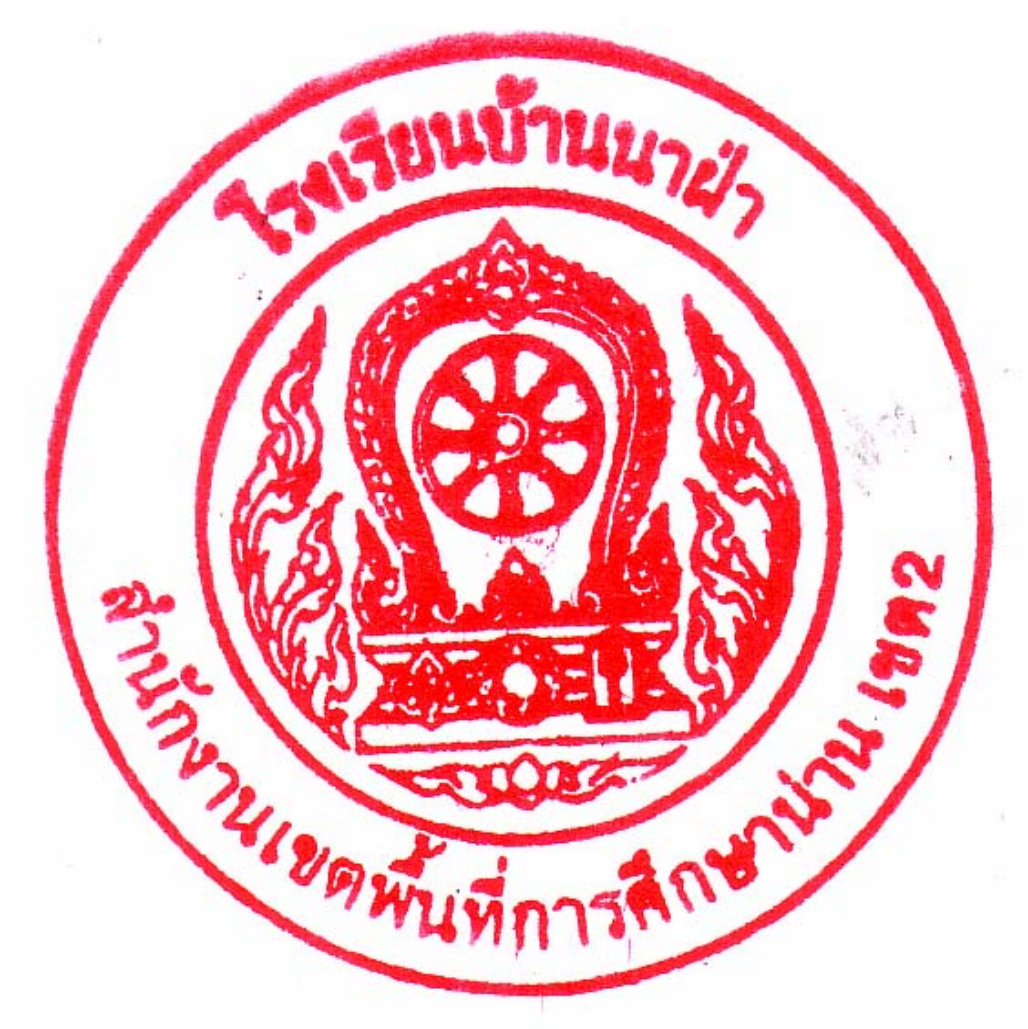

© 2007, G.K Lee & S. Lee

There are six circles in this symbol.

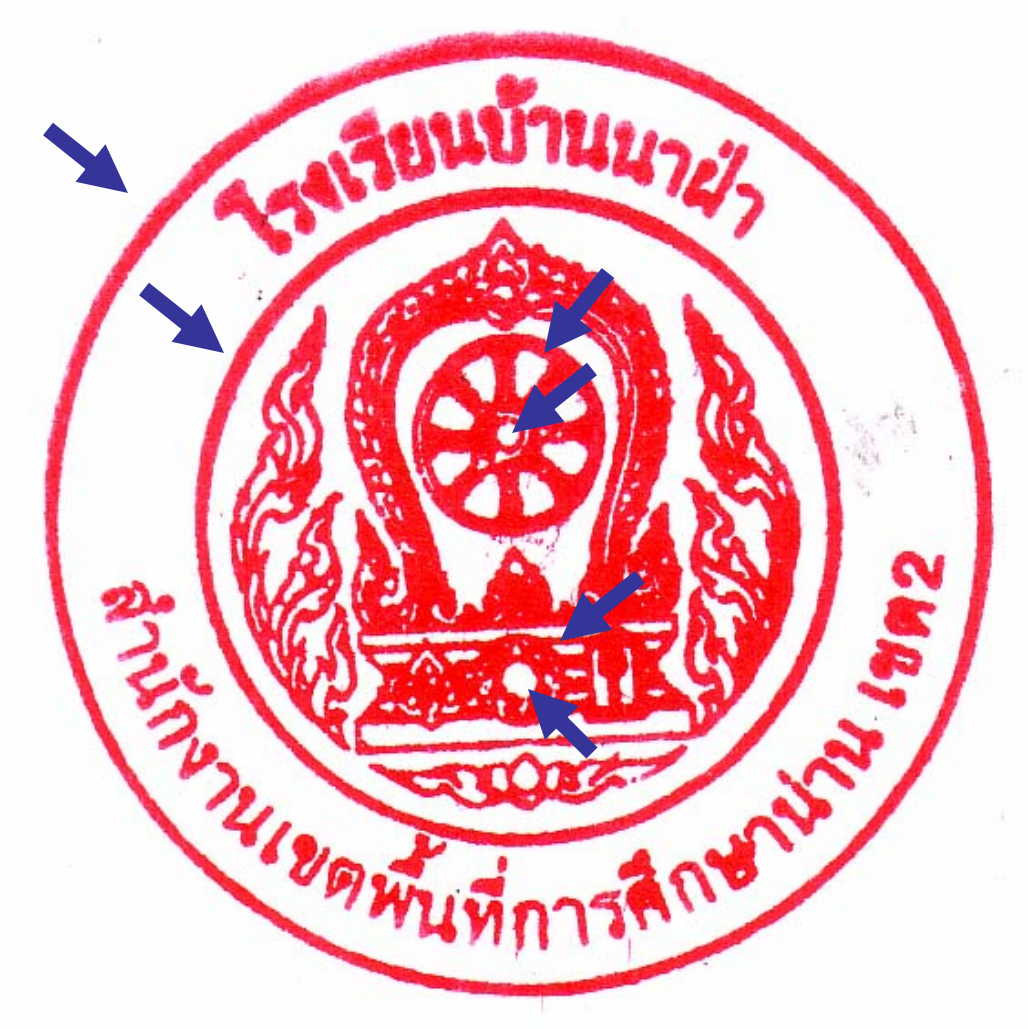

© 2007, G.K Lee & S. Lee

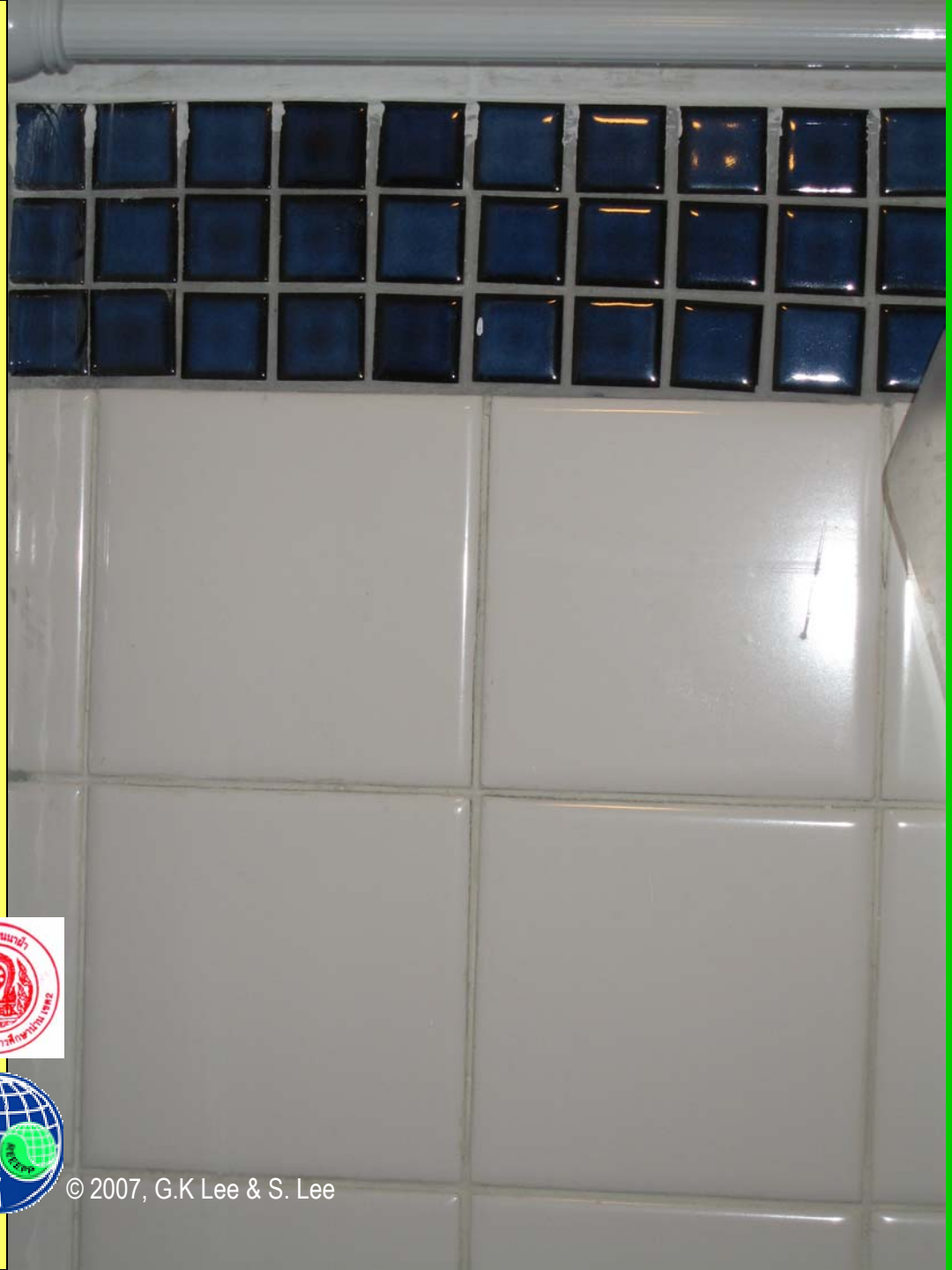

Here are some tiles in a bathroom.

© 2007, G.K Lee & S. Lee

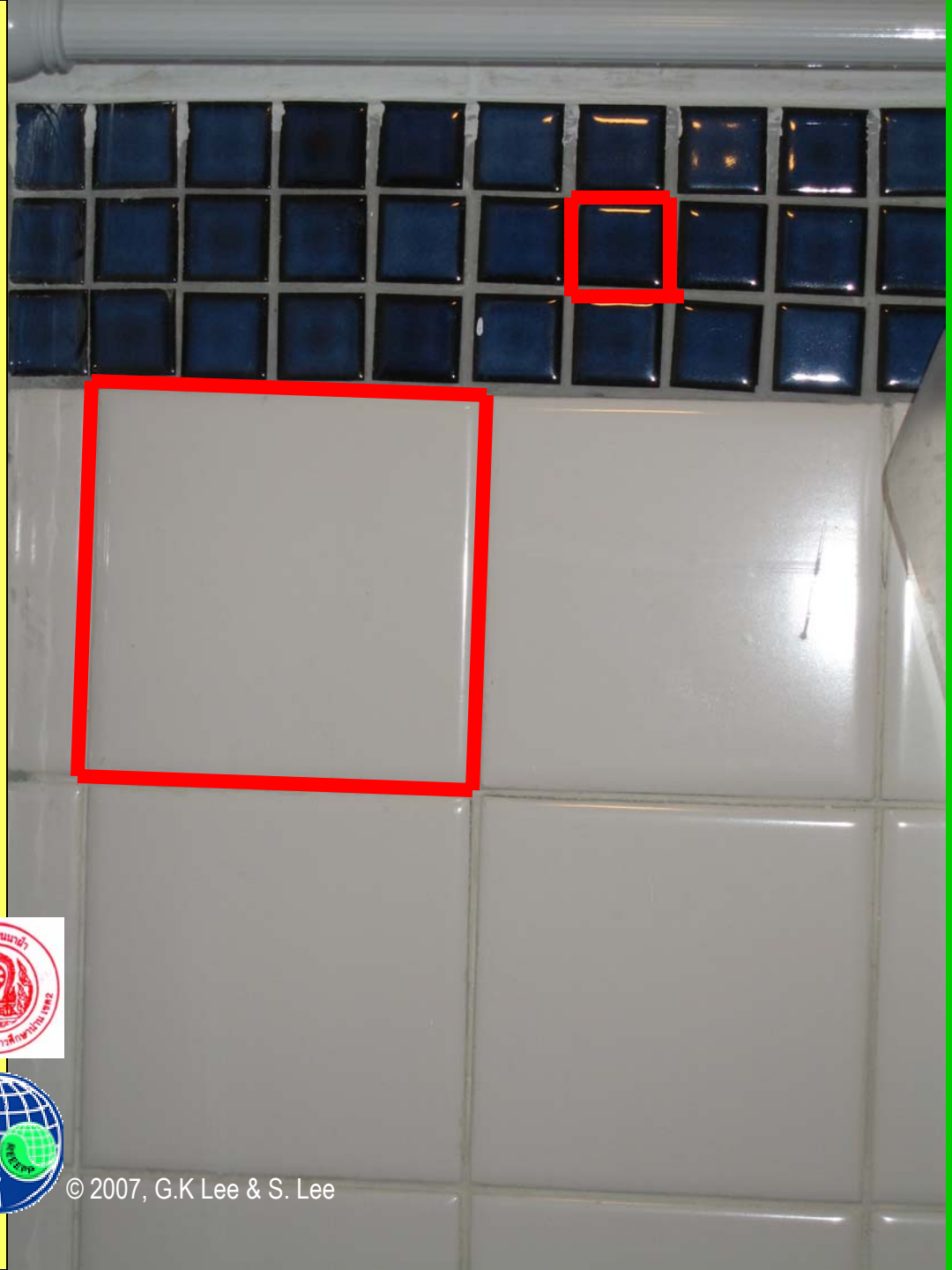

The tiles are squares.

© 2007, G.K Lee & S. Lee

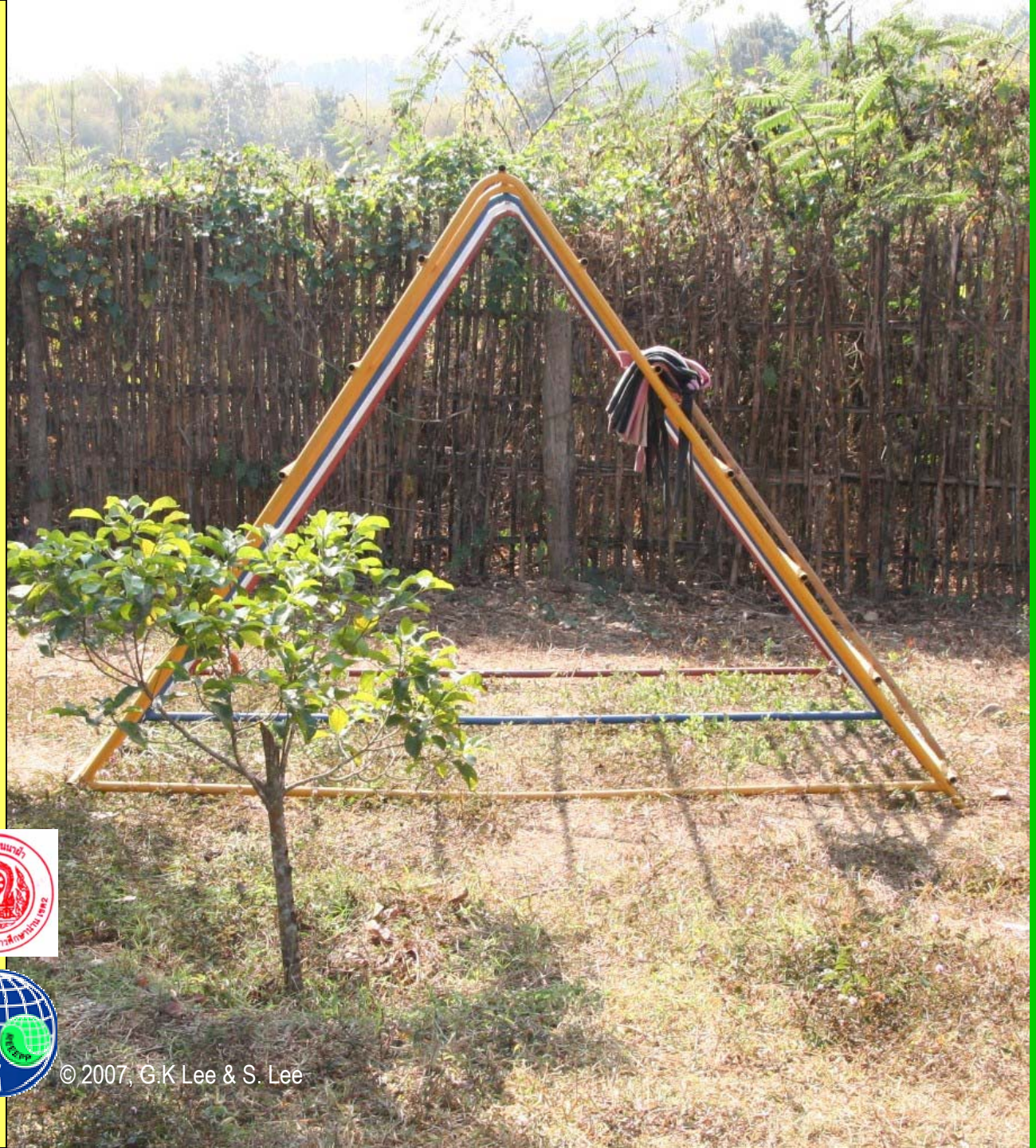

What shape can you see here?

© 2007, G.K Lee & S. Lee

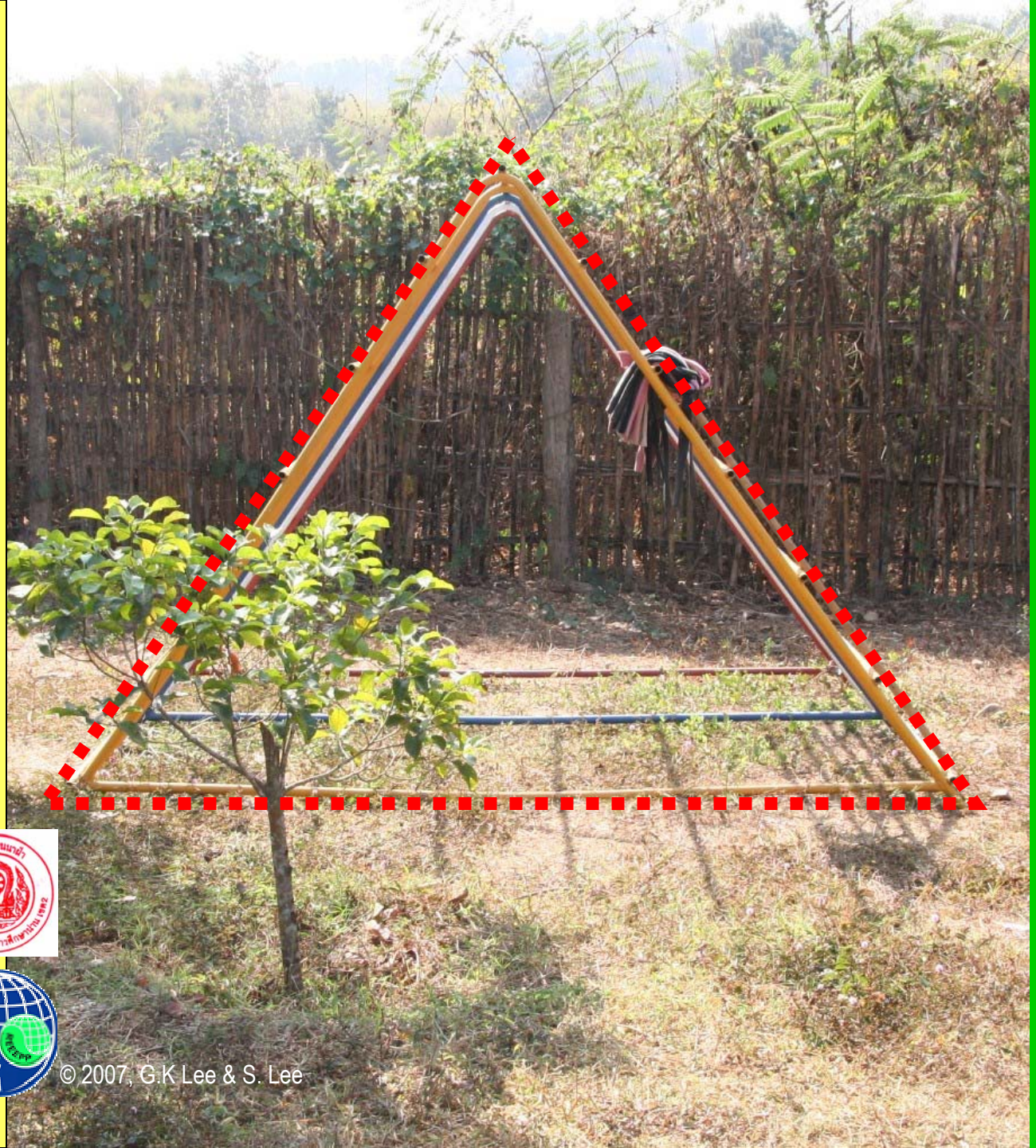

Here is a triangle.

© 2007, G.K Lee & S. Lee

How many circles can you find?

© 2007, G.K Lee & S. Lee

There are two circles in this symbol.

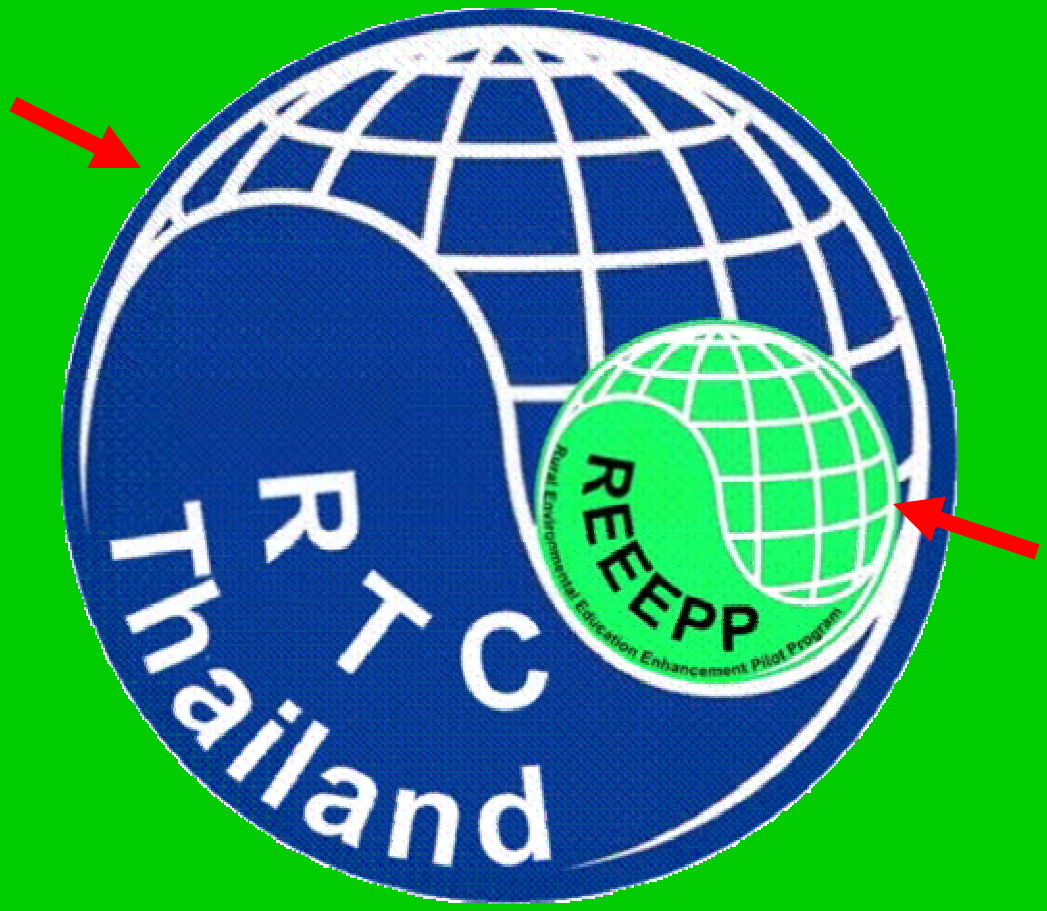

© 2007, G.K Lee & S. Lee

The Thai flag is a rectangle.

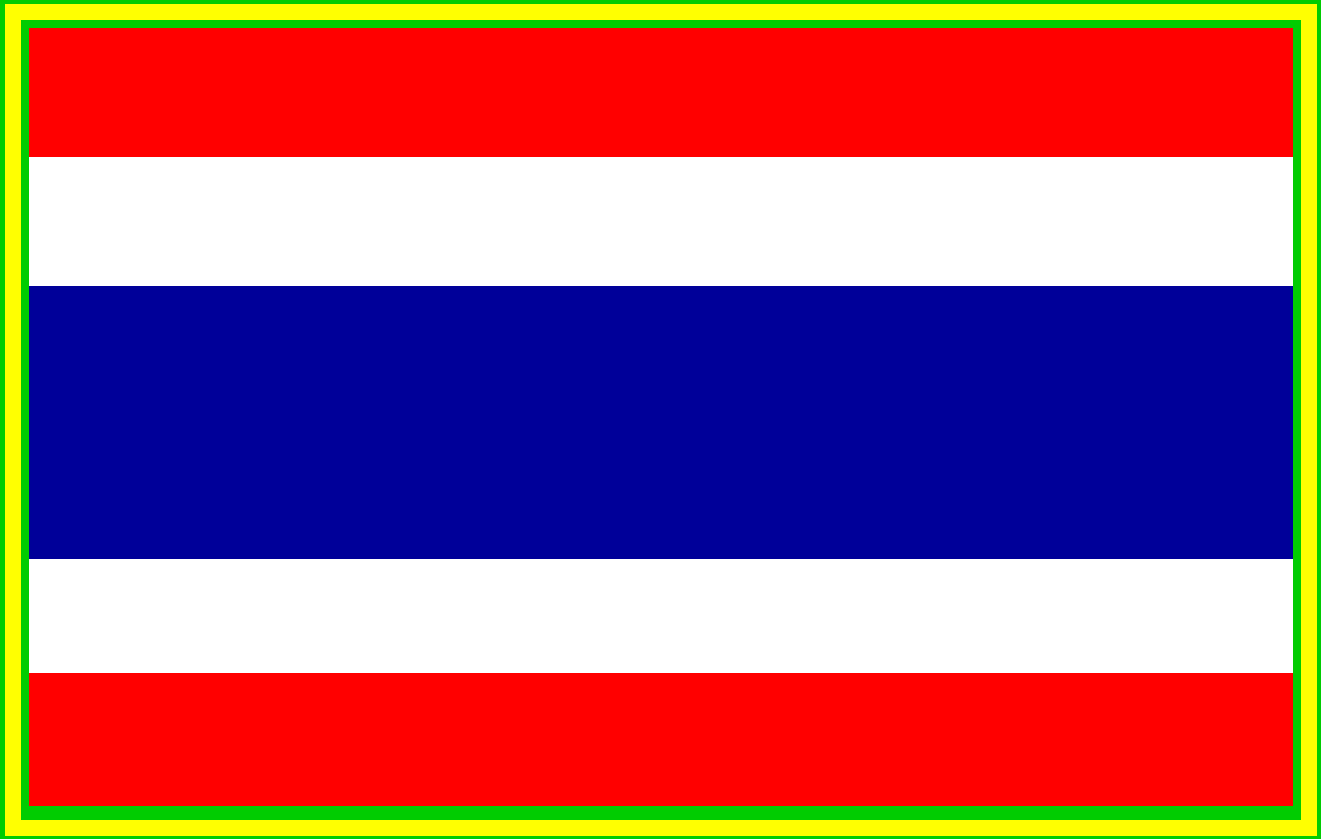

© 2007, G.K Lee & S. Lee

The Thai flag has five rectangles in it.

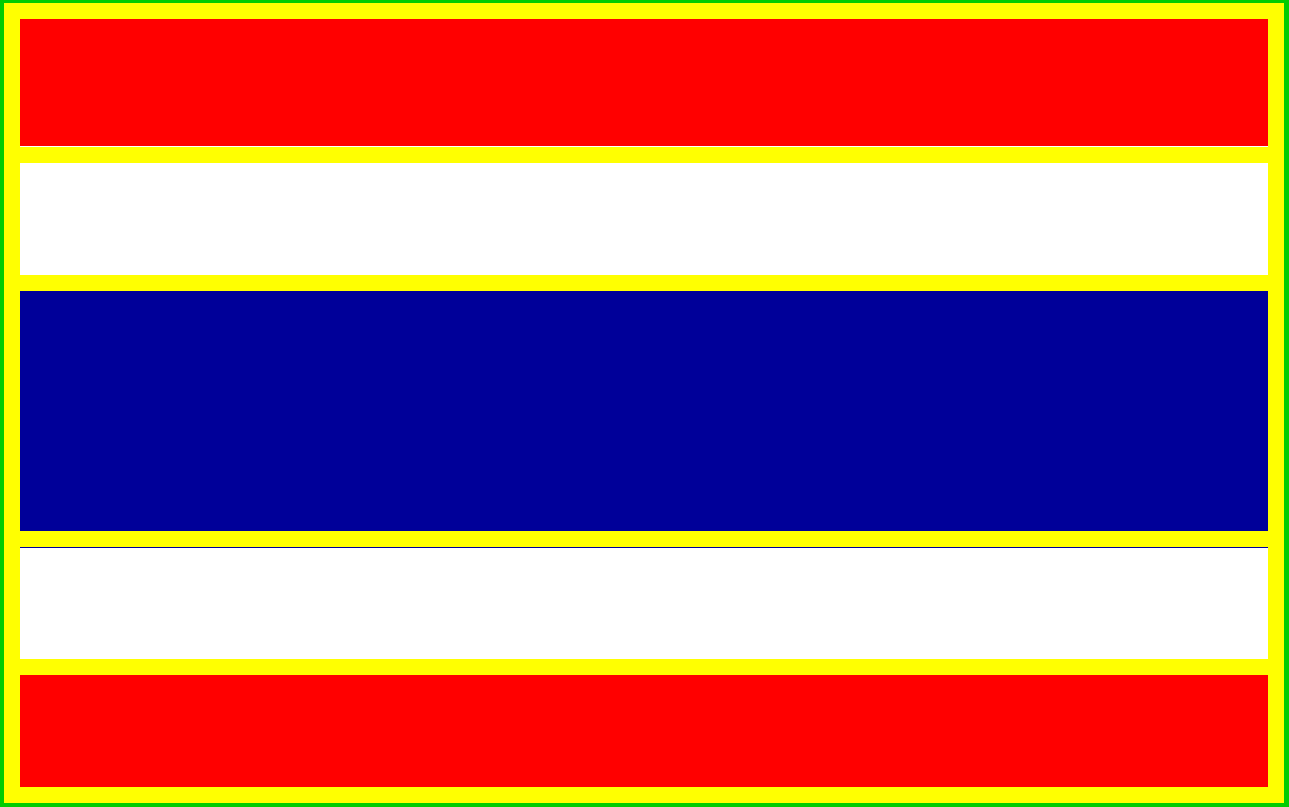

© 2007, G.K Lee & S. Lee

What shapes can you recognize?

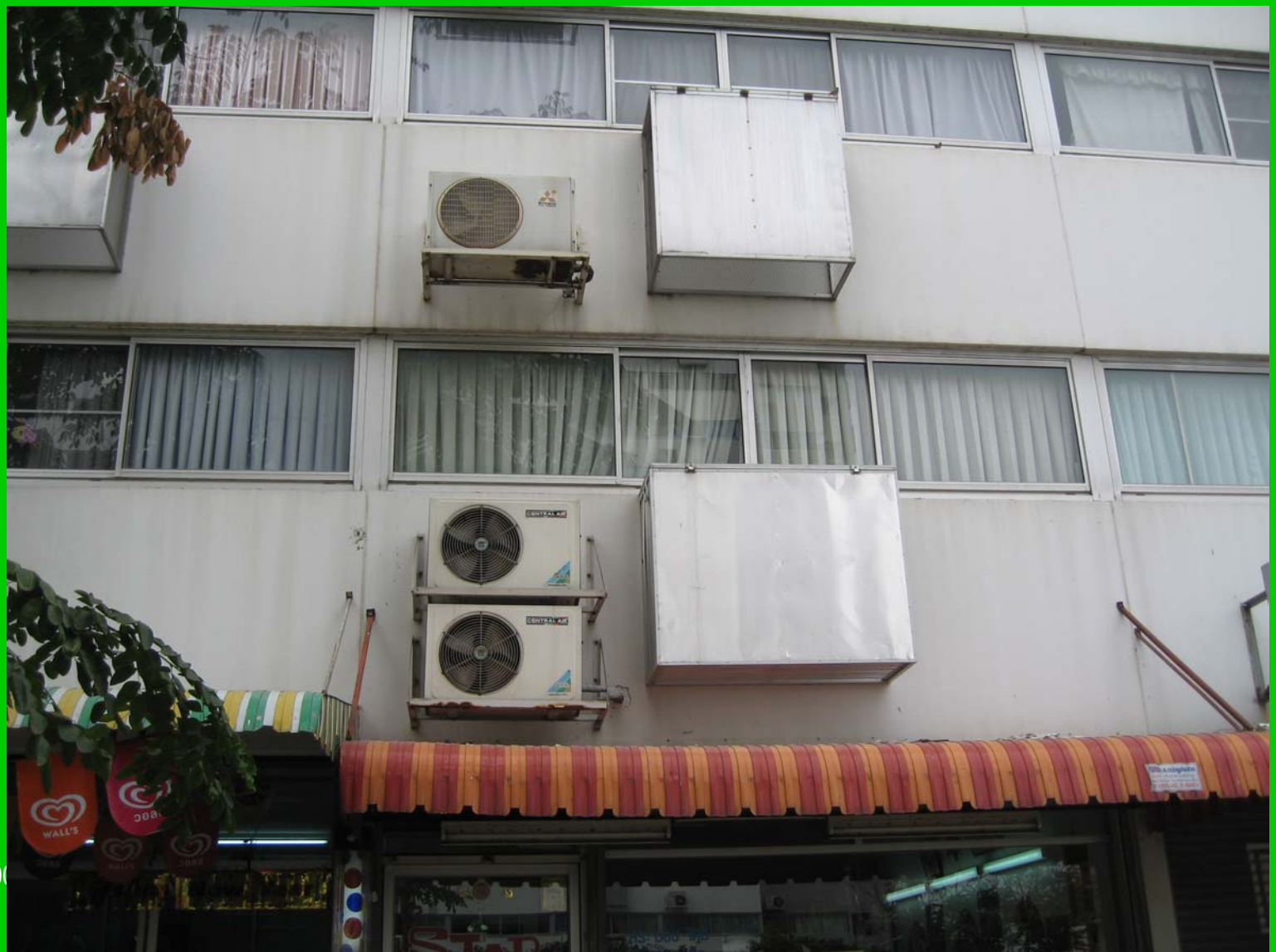

© 200

Here are some circles and rectangles.

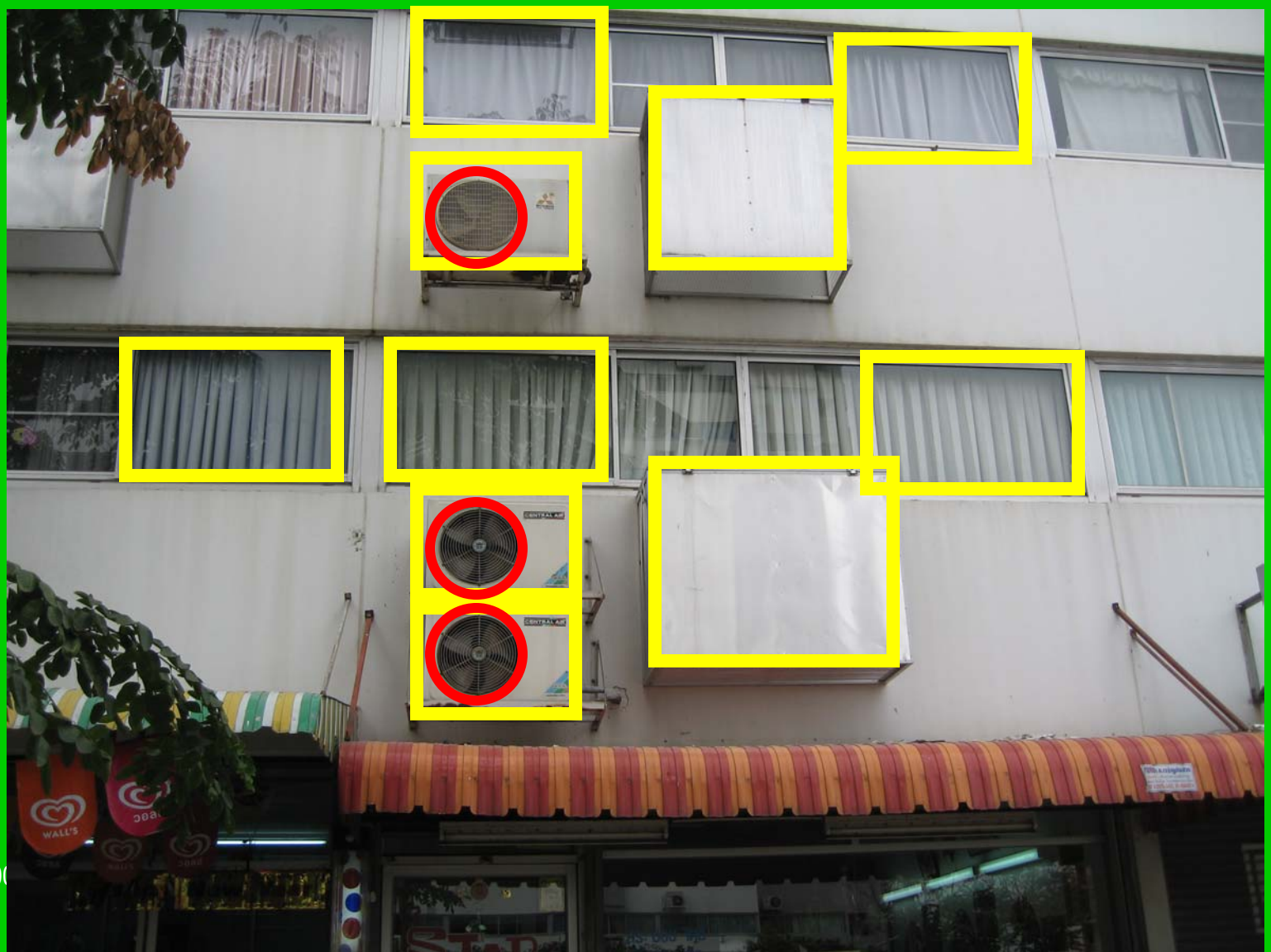

© 200

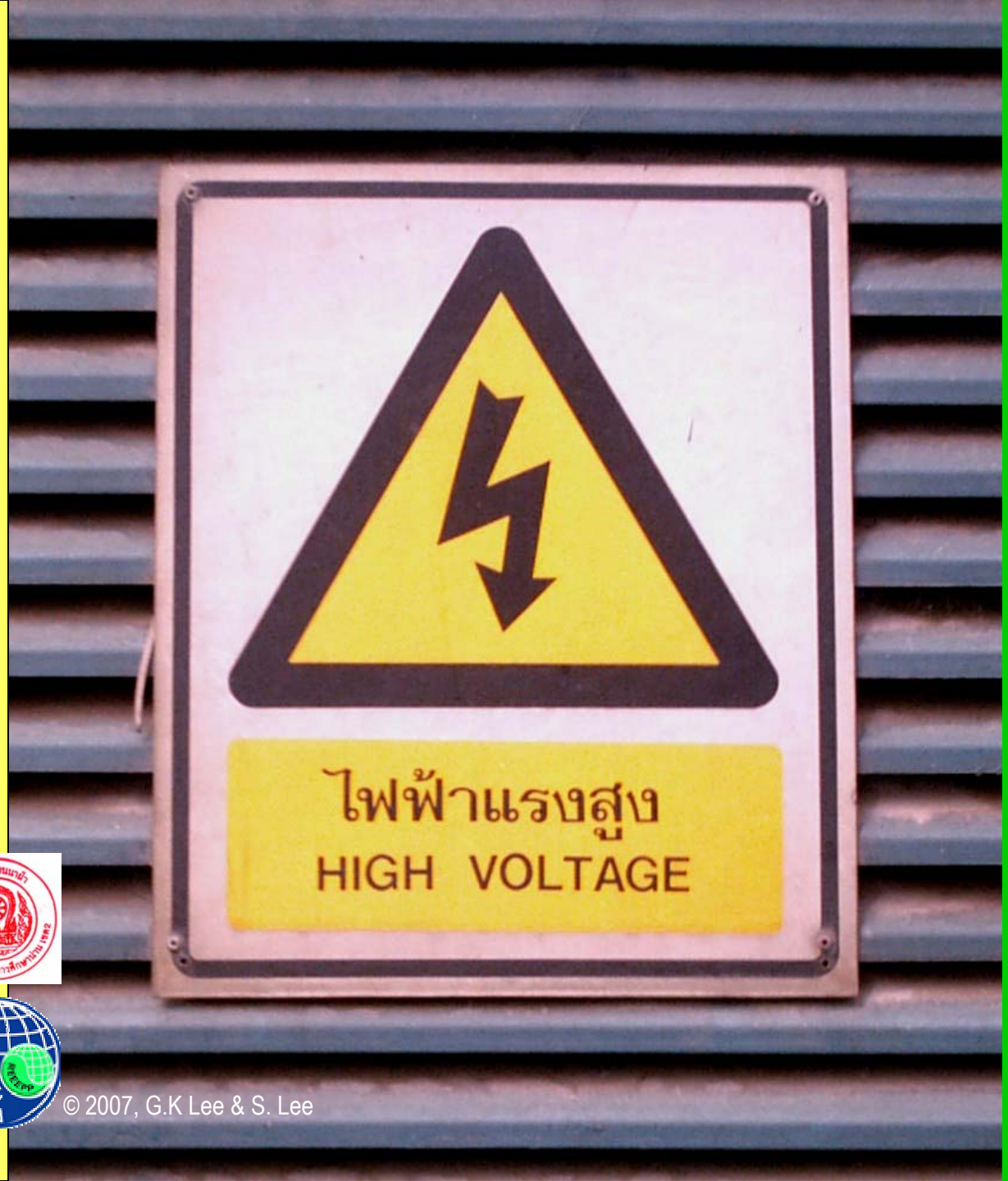

What shapes do you see in this sign?

© 2007, G.K Lee & S. Lee

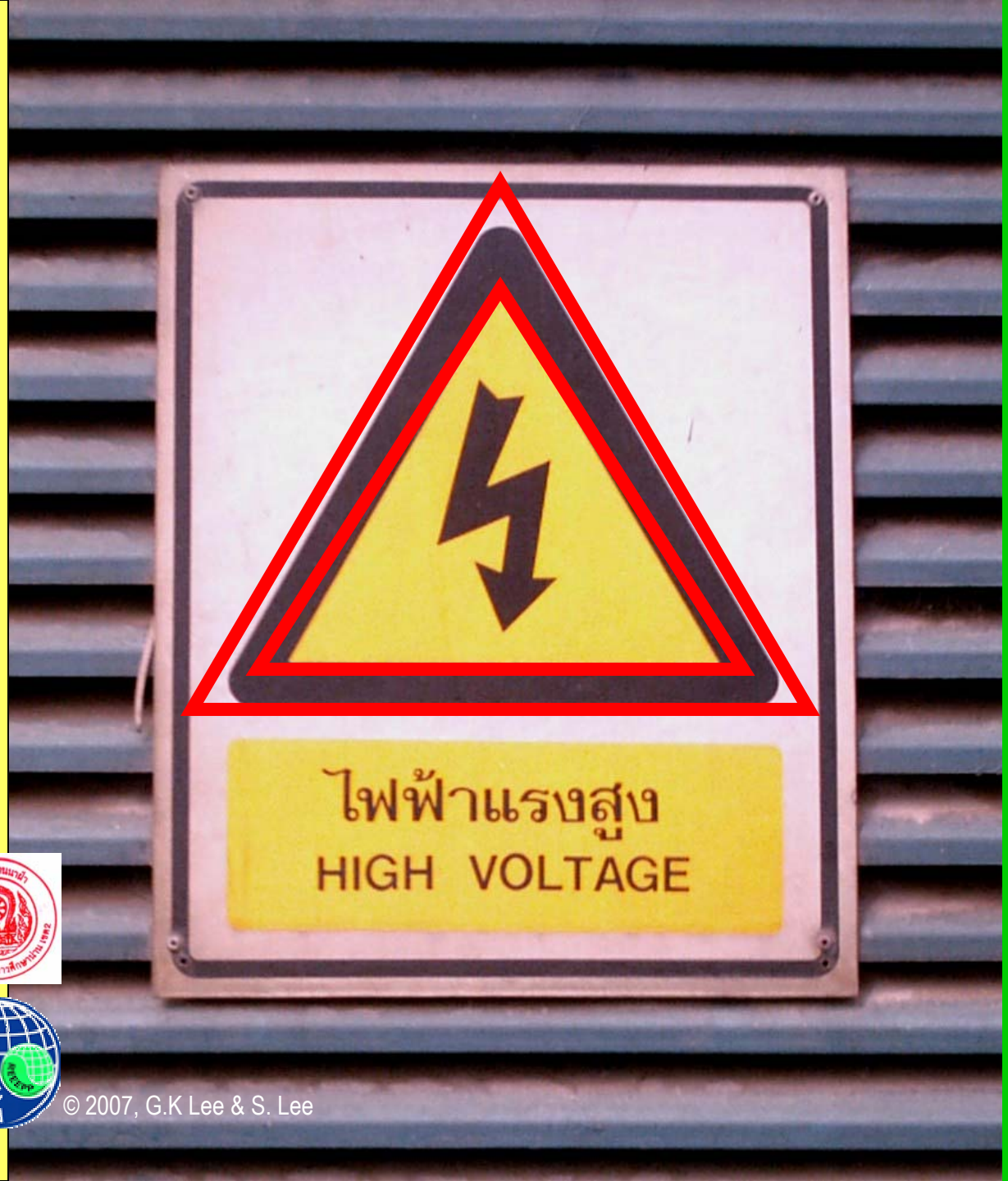

There are two triangles.

© 2007, G.K Lee & S. Lee

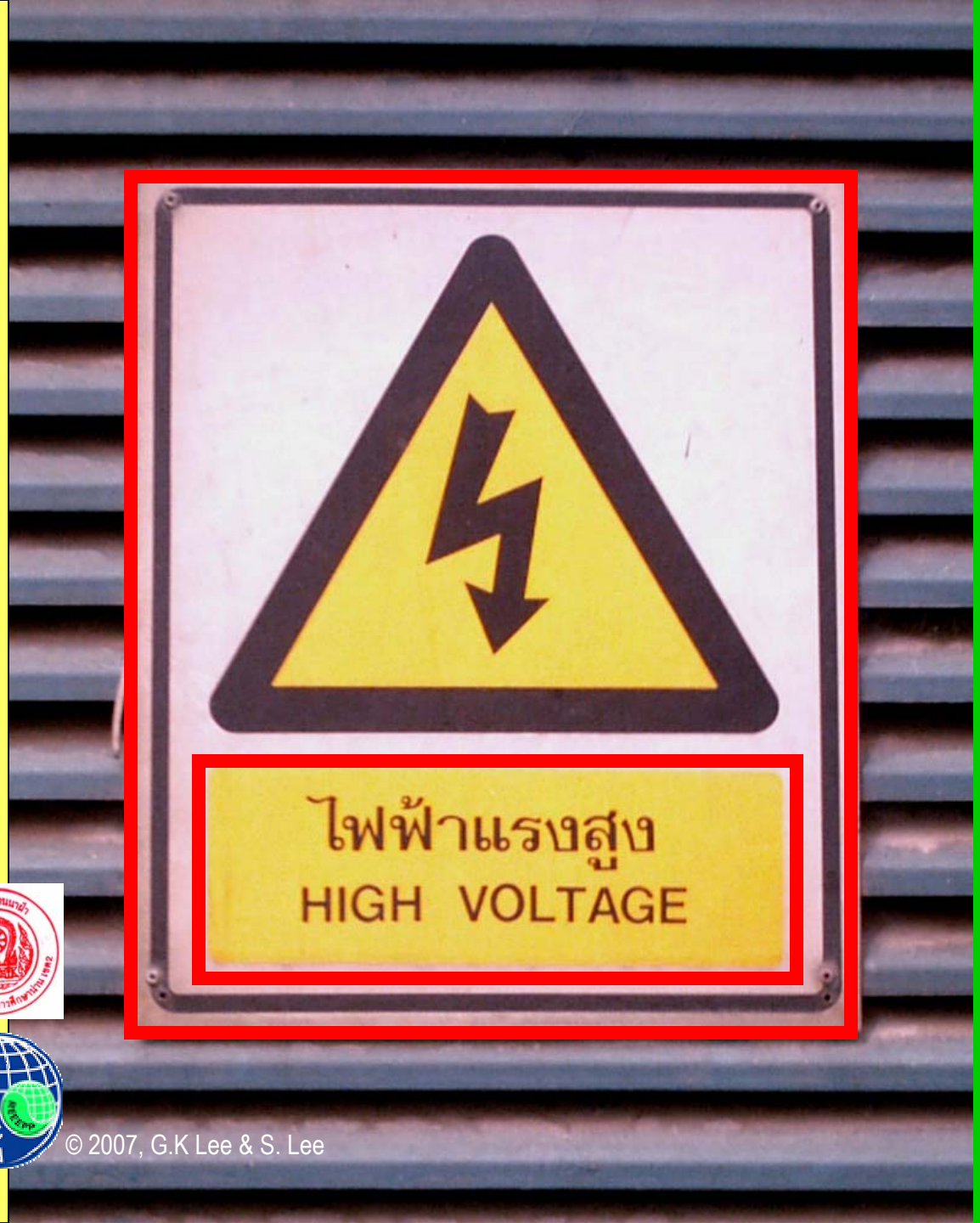

And there are two rectangles.

© 2007, G.K Lee & S. Lee

What shape is this?

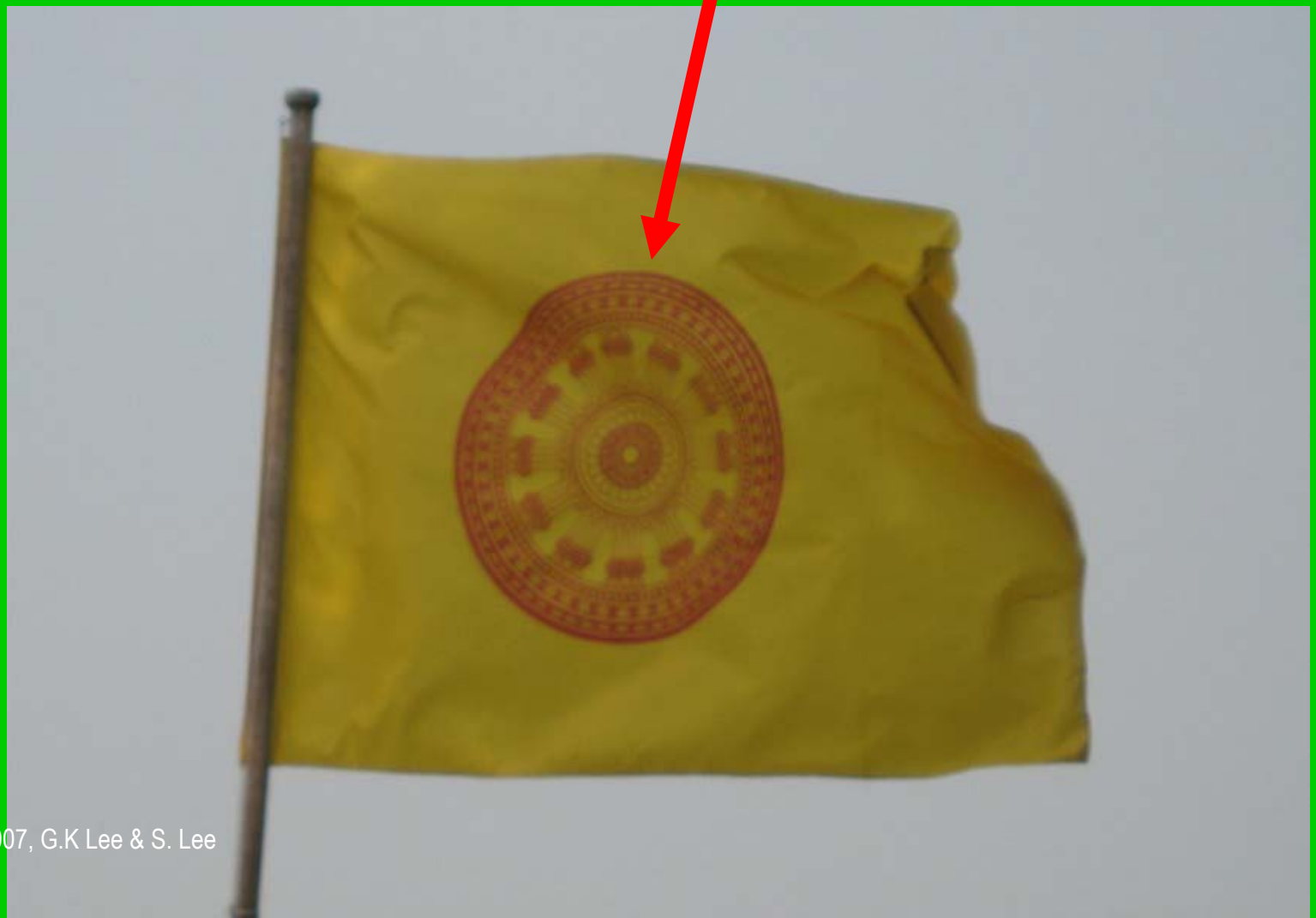

© 2007, G.K Lee & S. Lee

It is a circle.

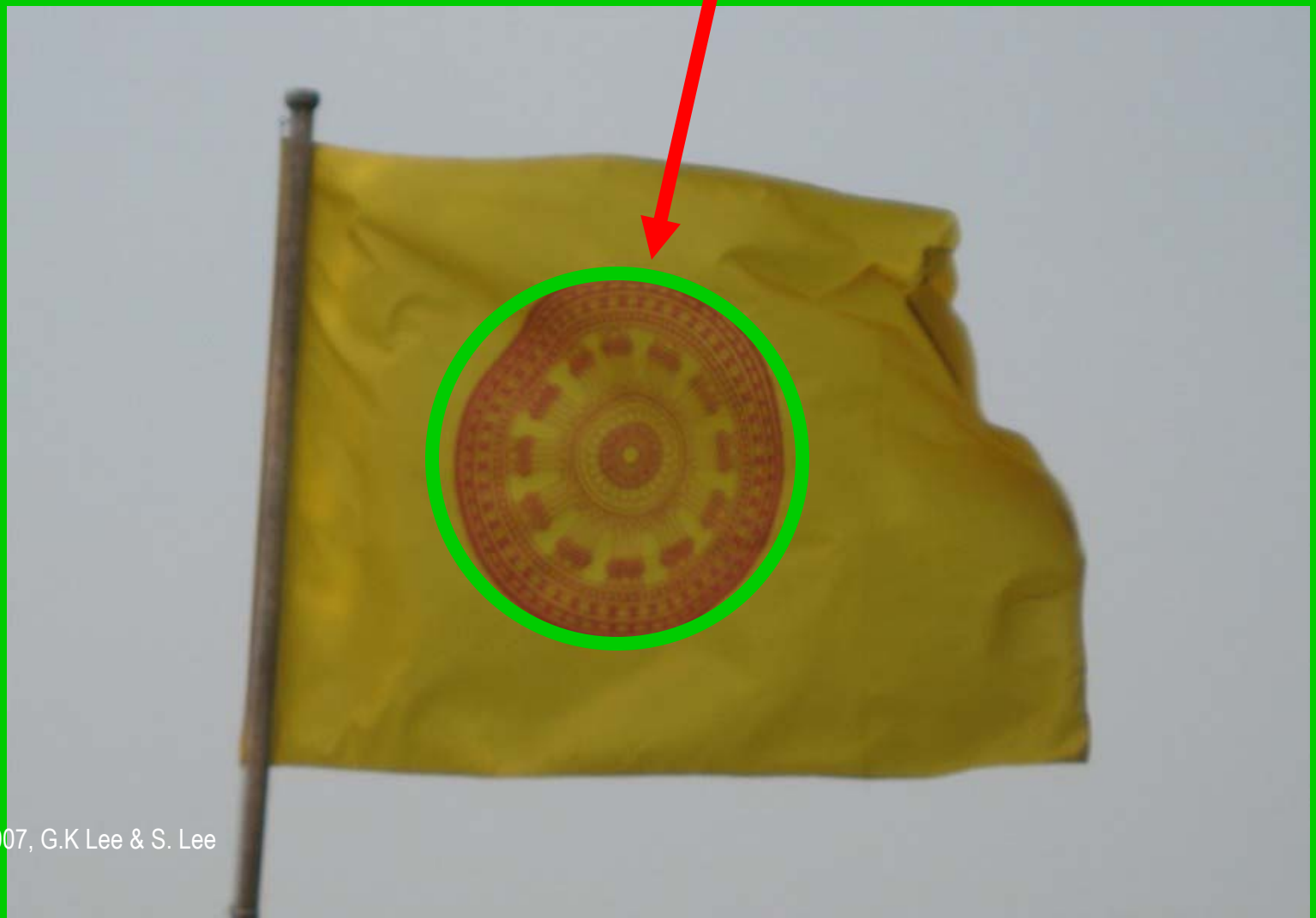

© 2007, G.K Lee & S. Lee

Do you see any circles in this picture?

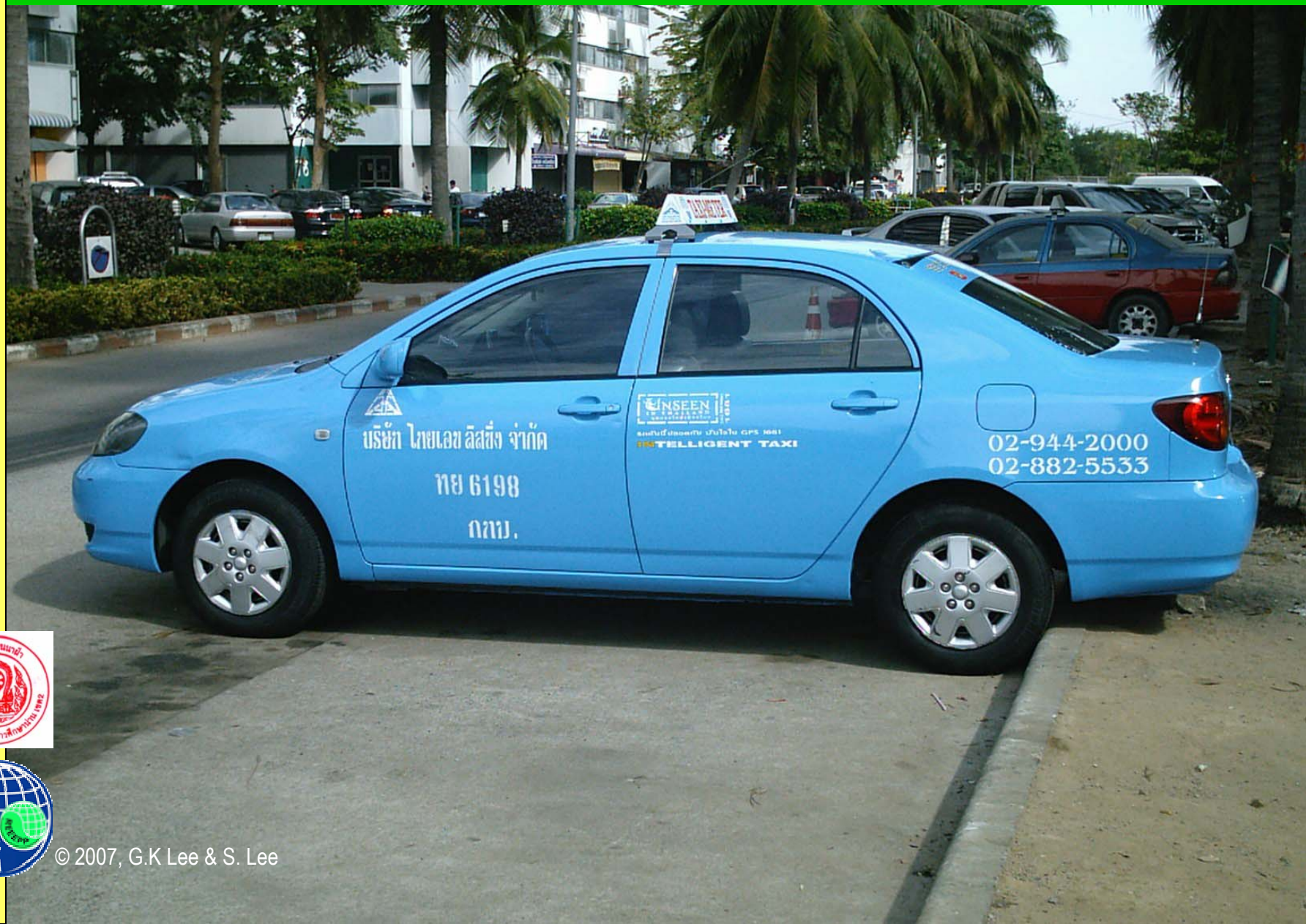

© 2007, G.K Lee & S. Lee

There are two circles. Can you find them?

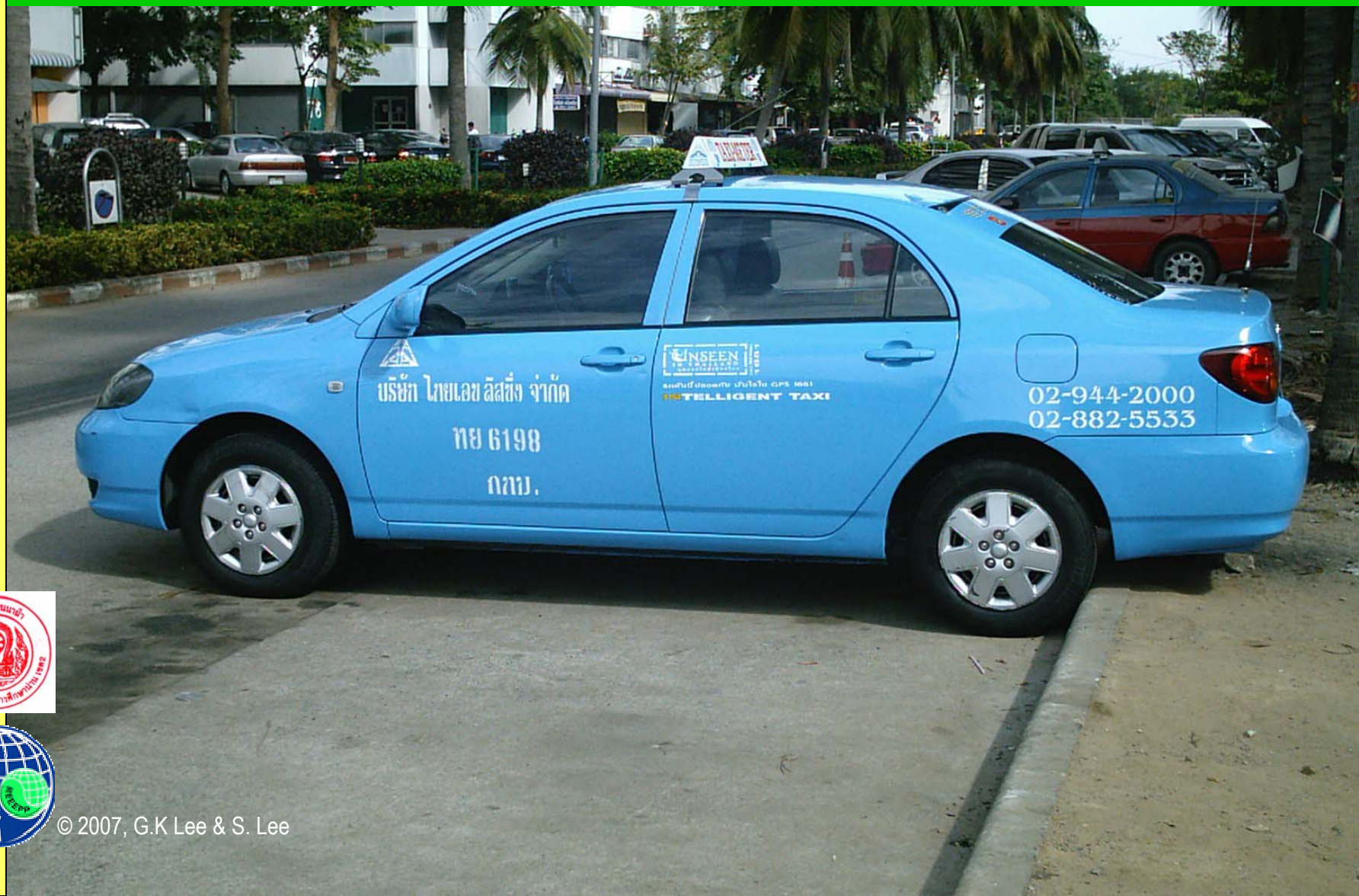

© 2007, G.K Lee & S. Lee

Here are the two circles.

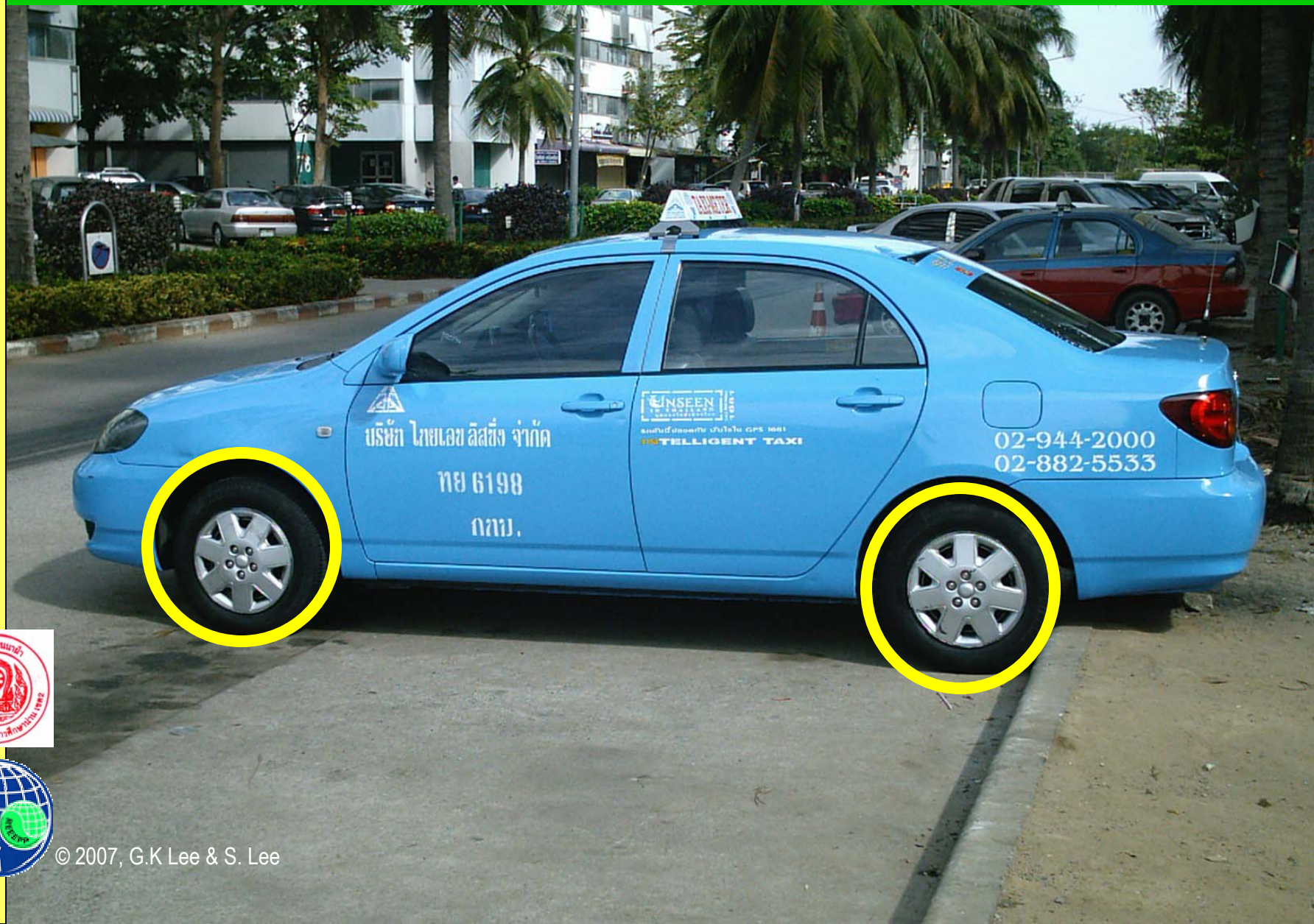

© 2007, G.K Lee & S. Lee

Do you see any rectangles in this picture?

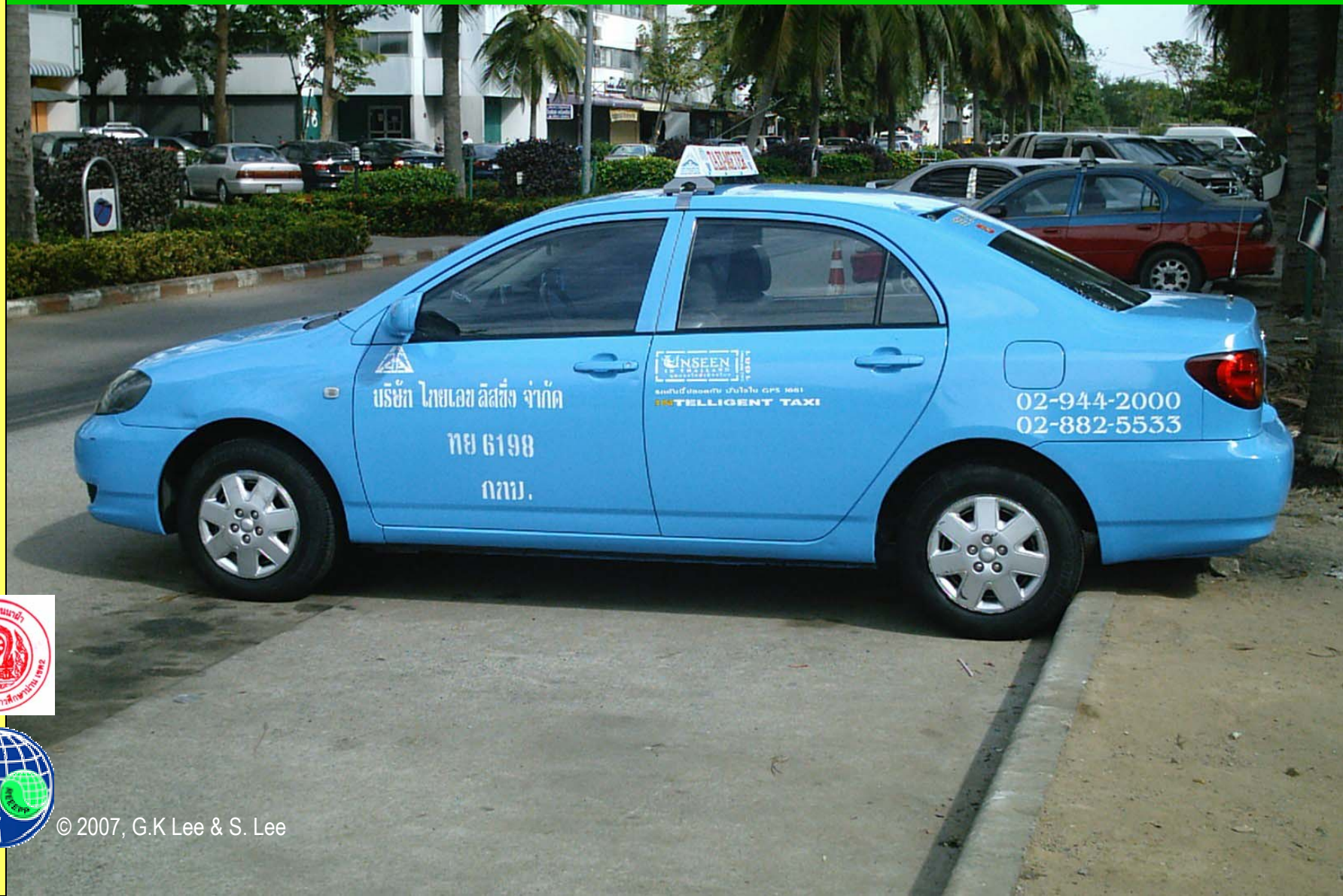

© 2007, G.K Lee & S. Lee

Here are some rectangles.

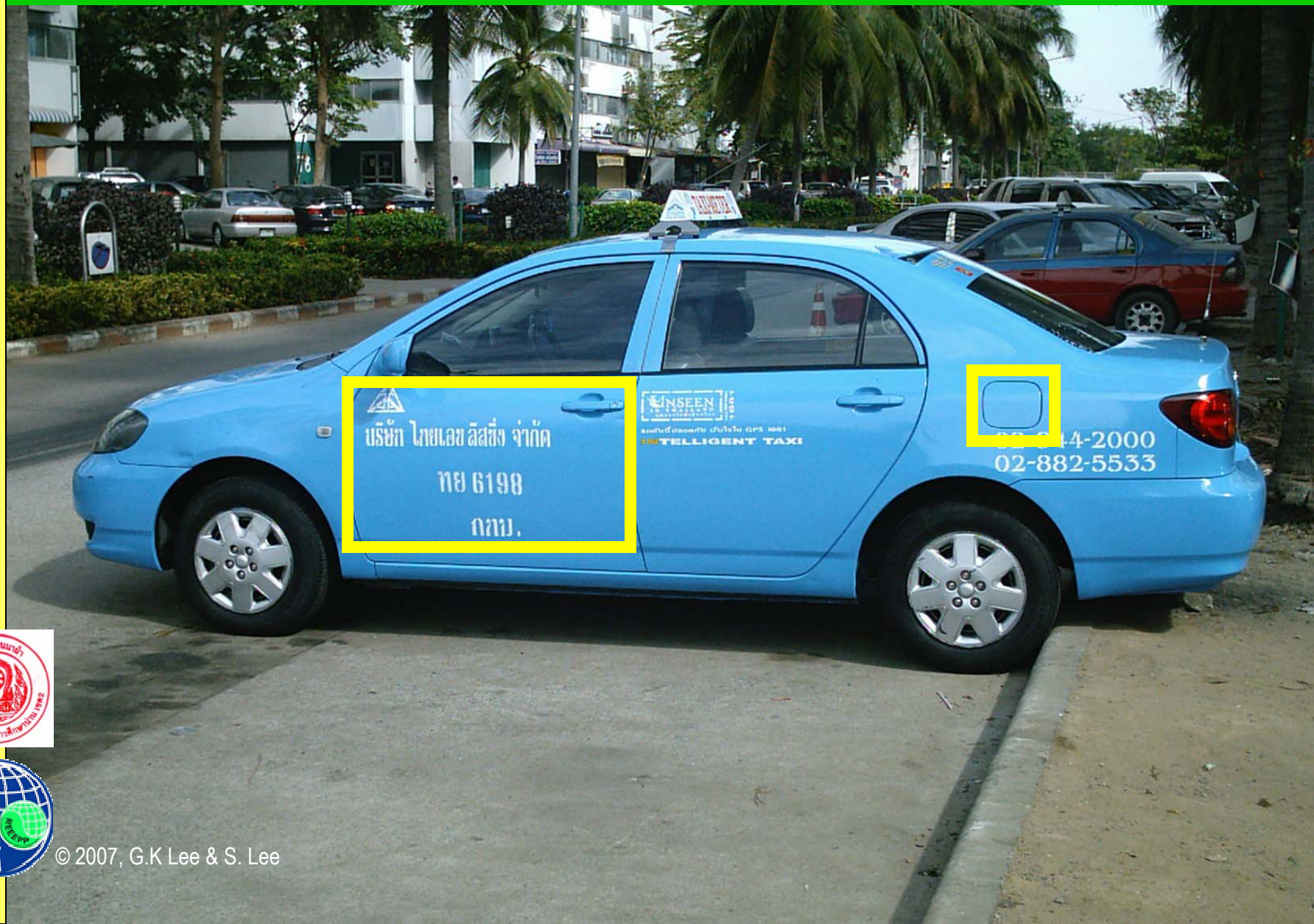

© 2007, G.K Lee & S. Lee

Do you see something that looks round like a circle?

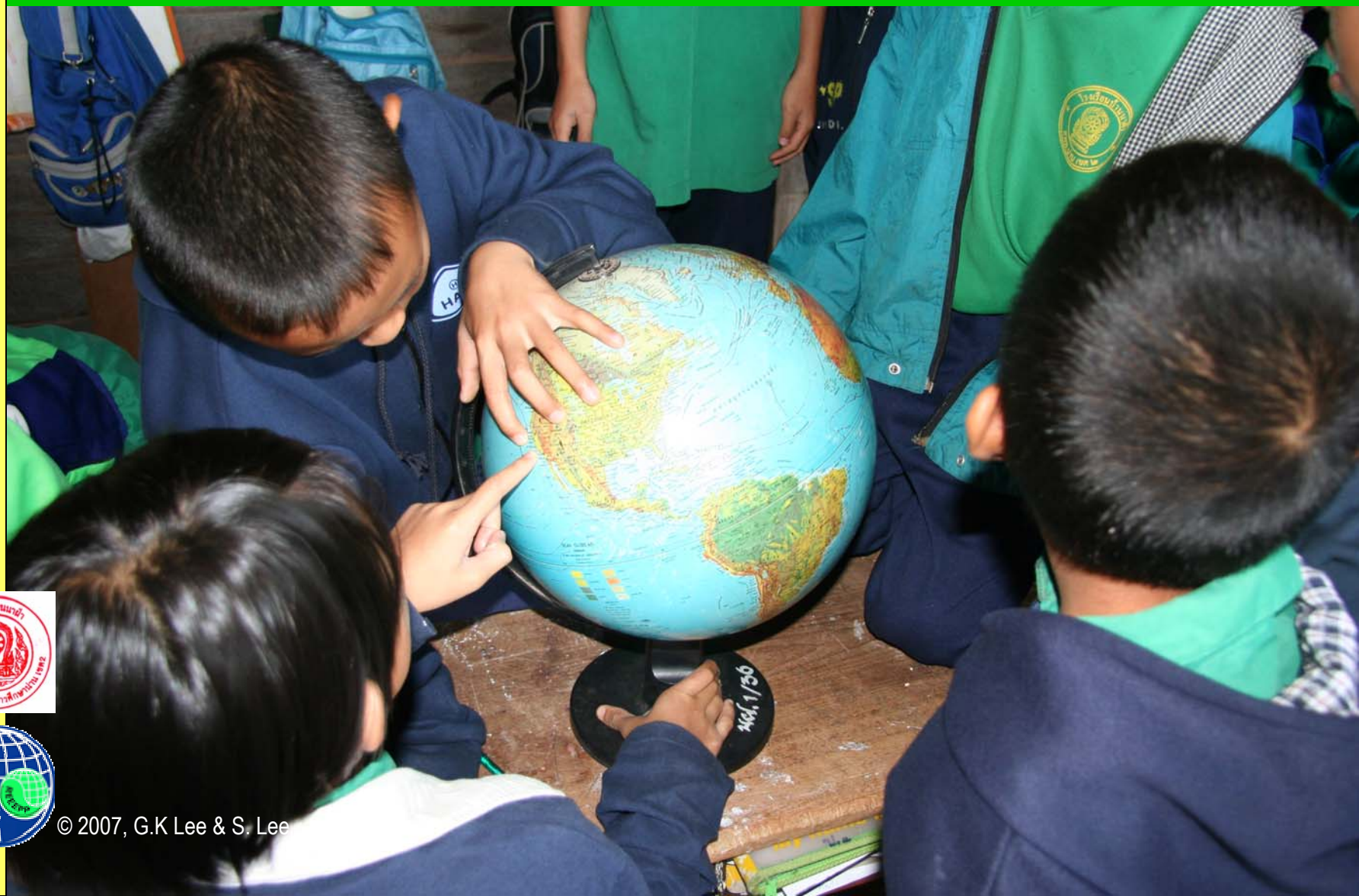

© 2007, G.K Lee & S. Lee

Yes, it is the globe.

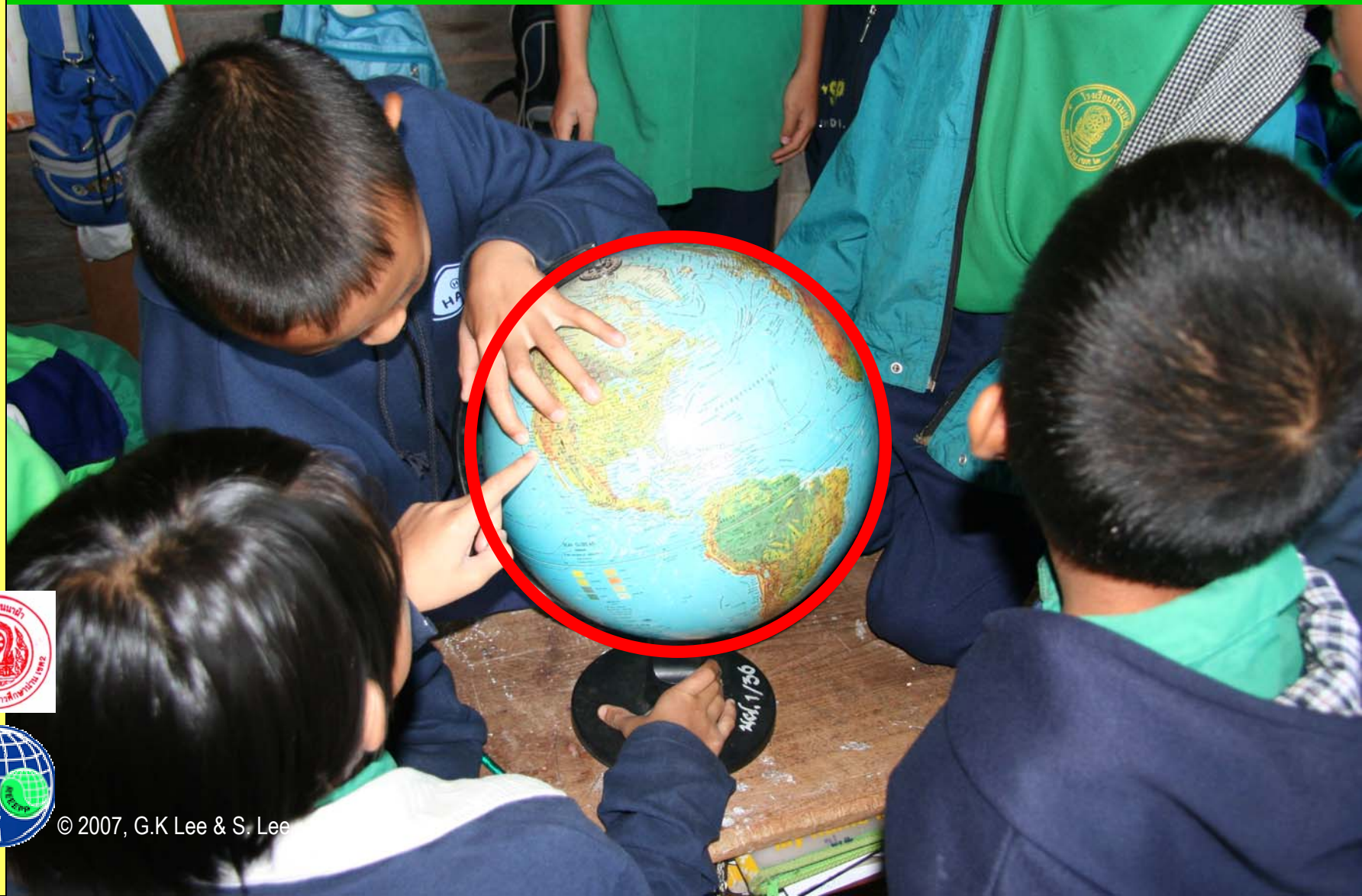

© 2007, G.K Lee & S. Lee

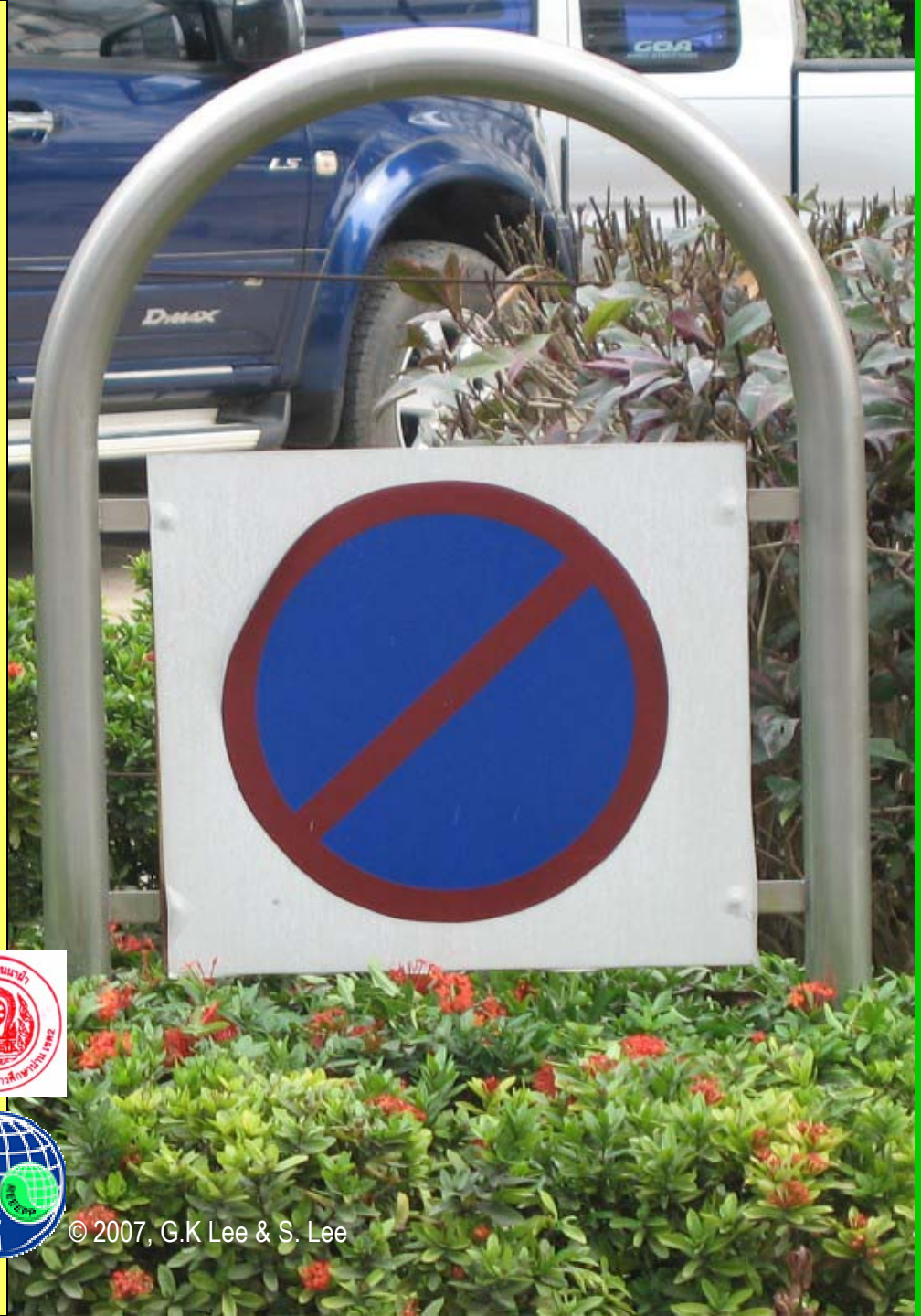

What shapes do you see in this photo?

© 2007, G.K Lee & S. Lee

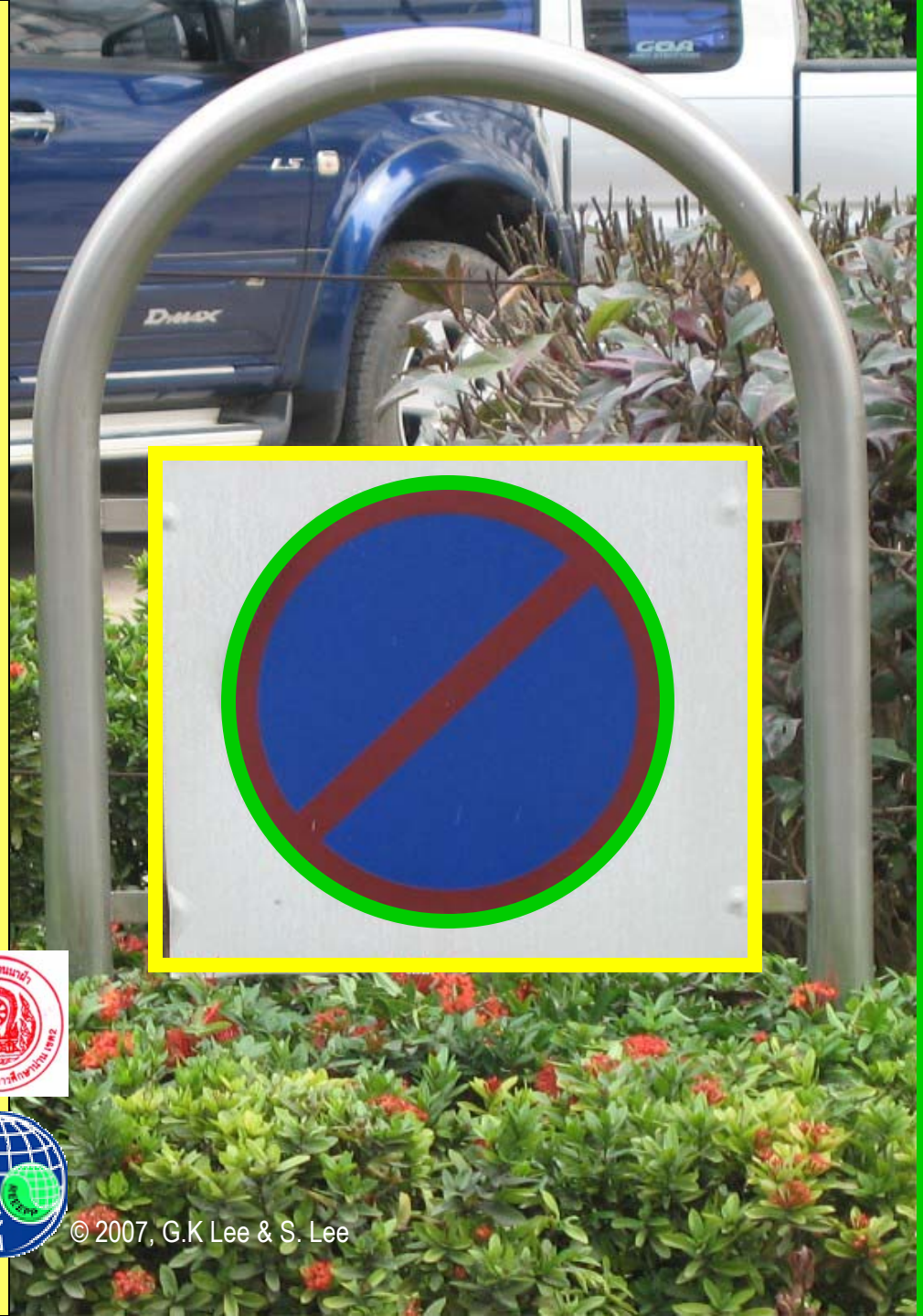

There is a square and a circle.

© 2007, G.K Lee & S. Lee

What shapes can you see?

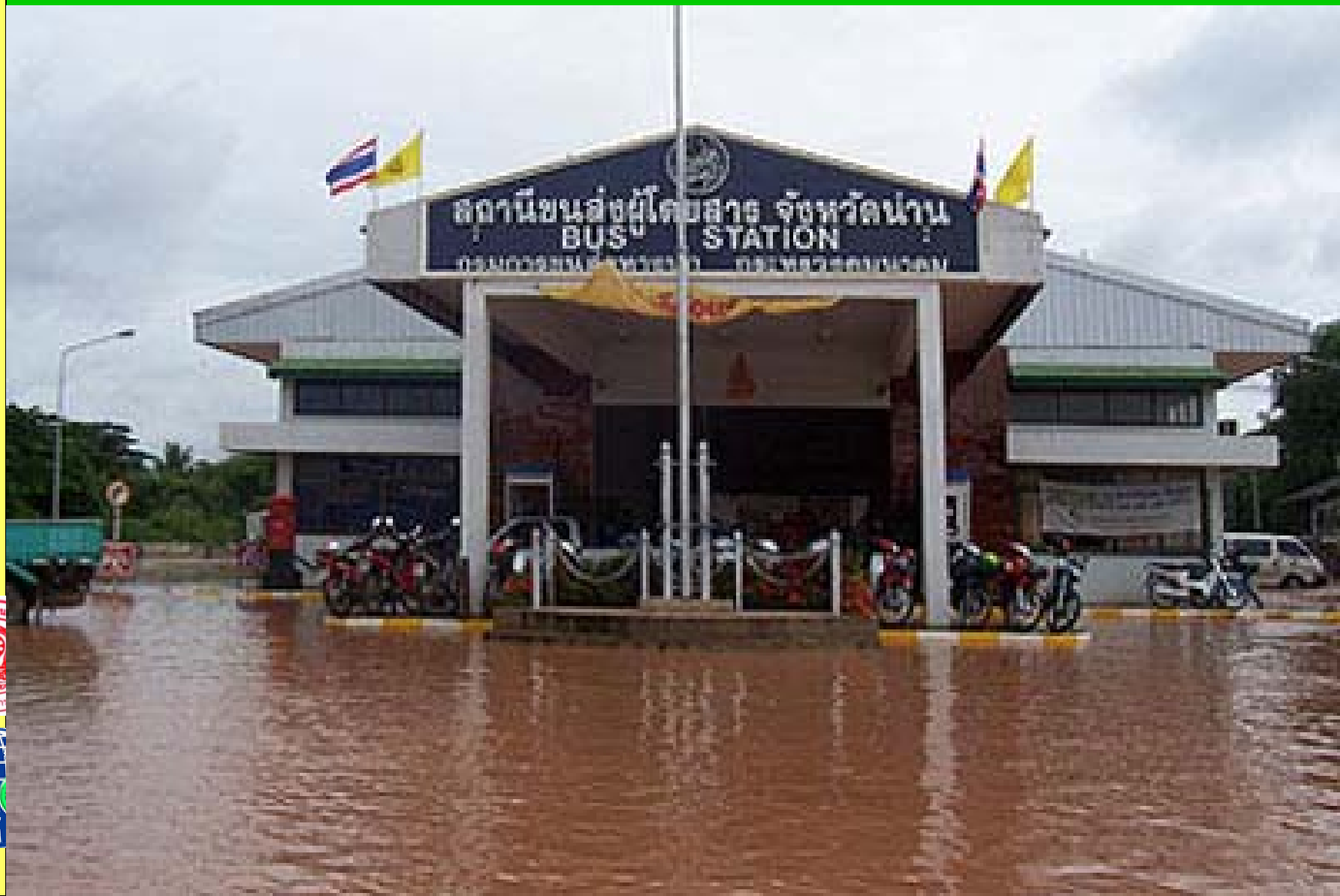

Do you see any triangles?

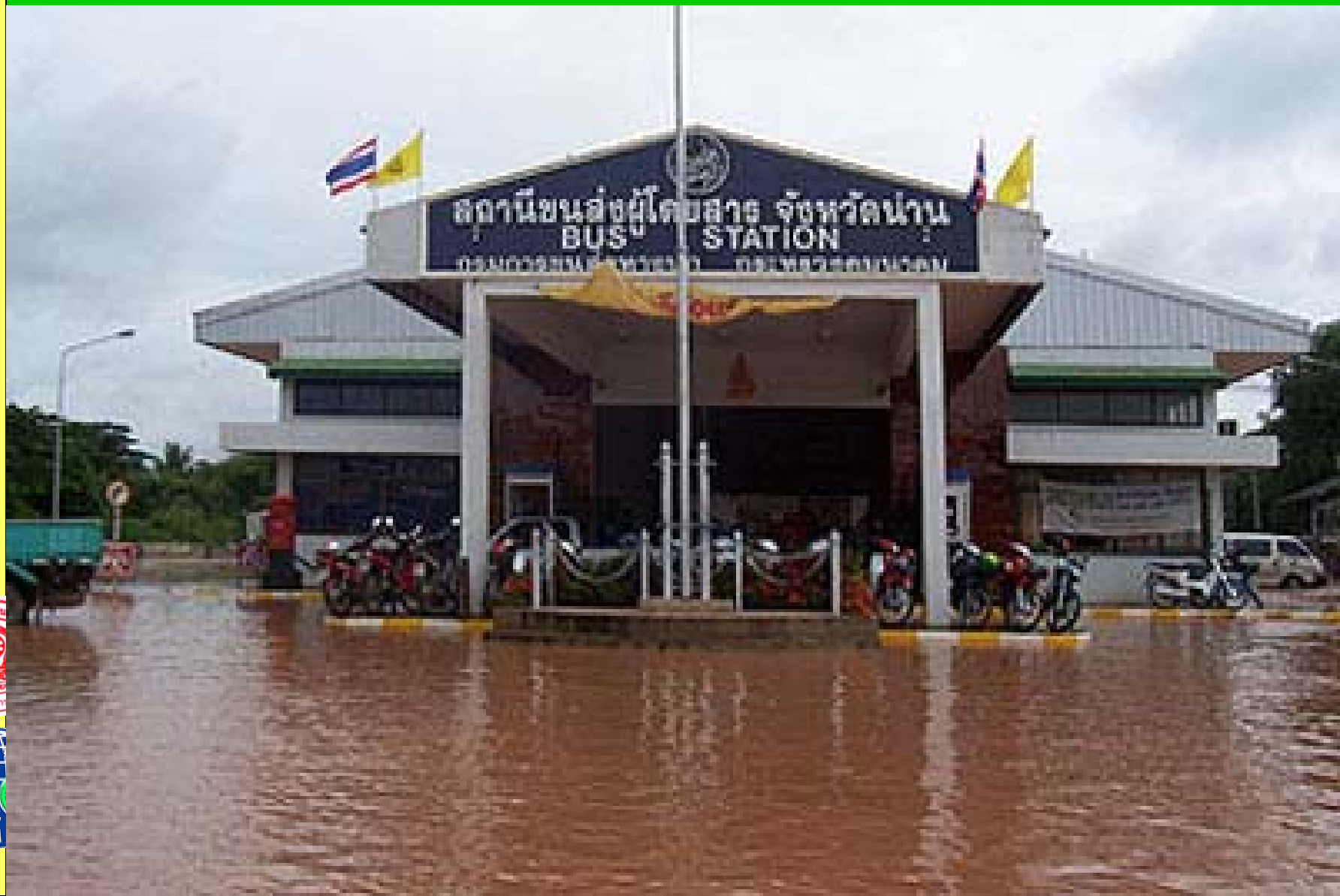

Here is a triangle and some rectangles.

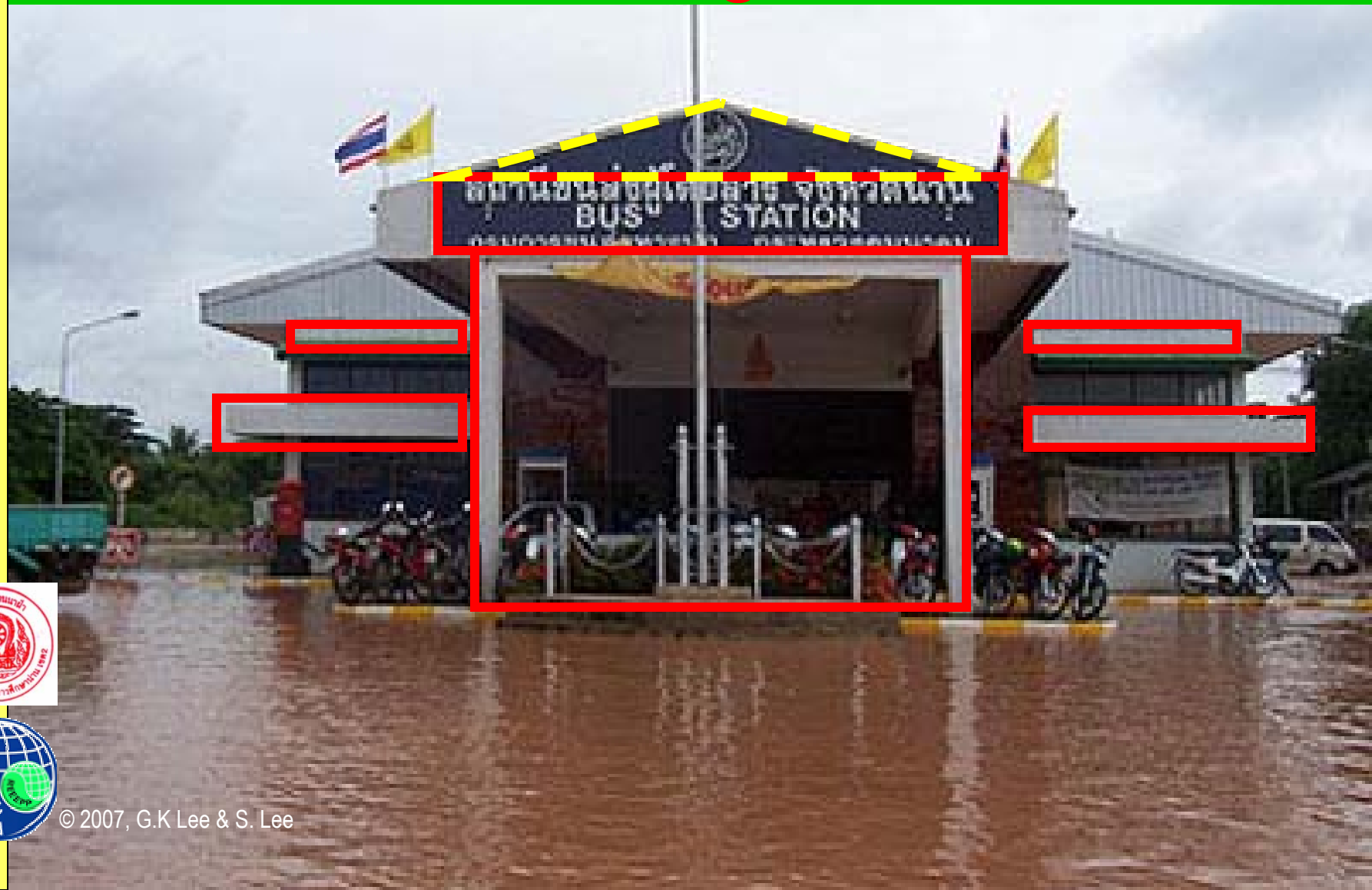

© 2007, G.K Lee & S. Lee

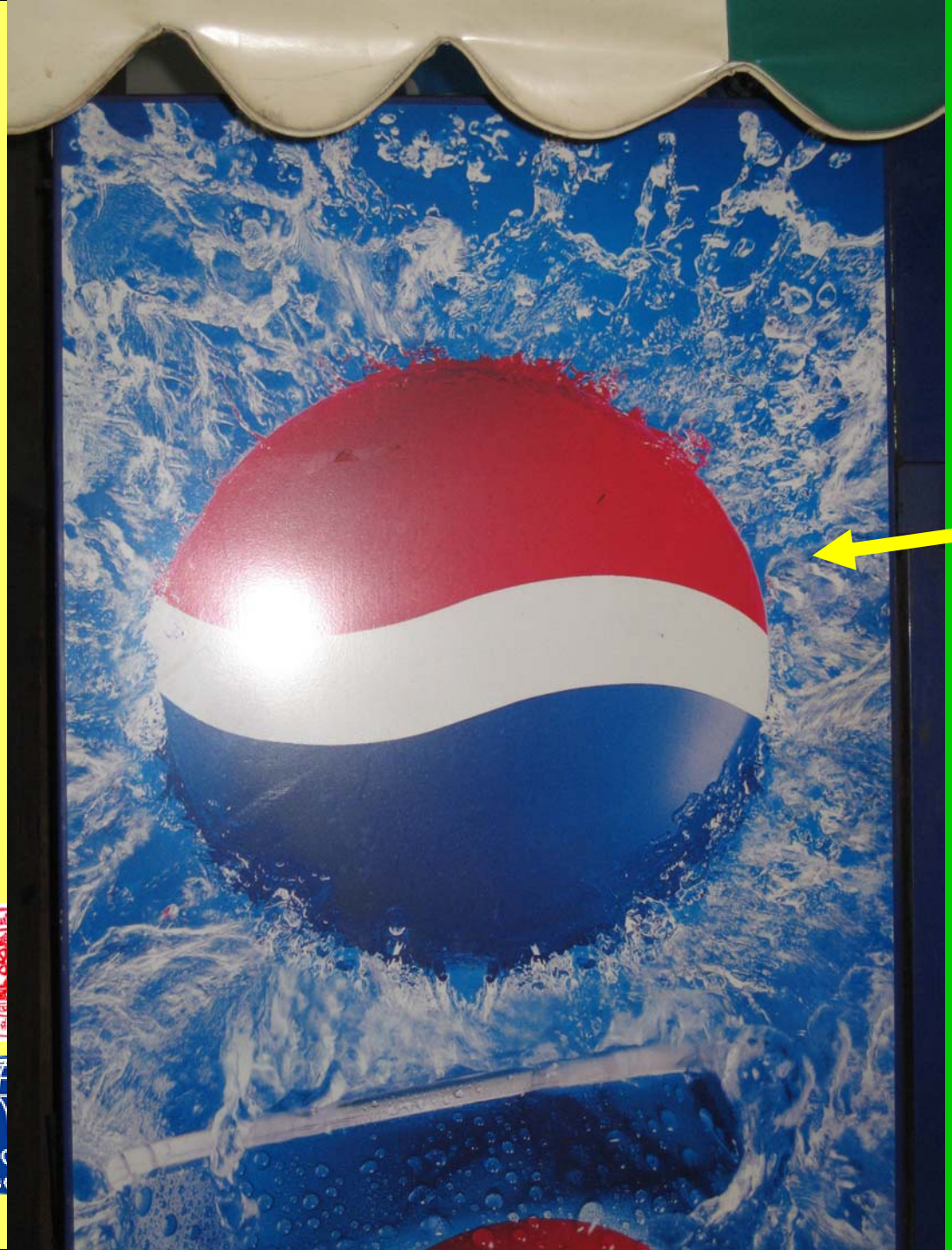

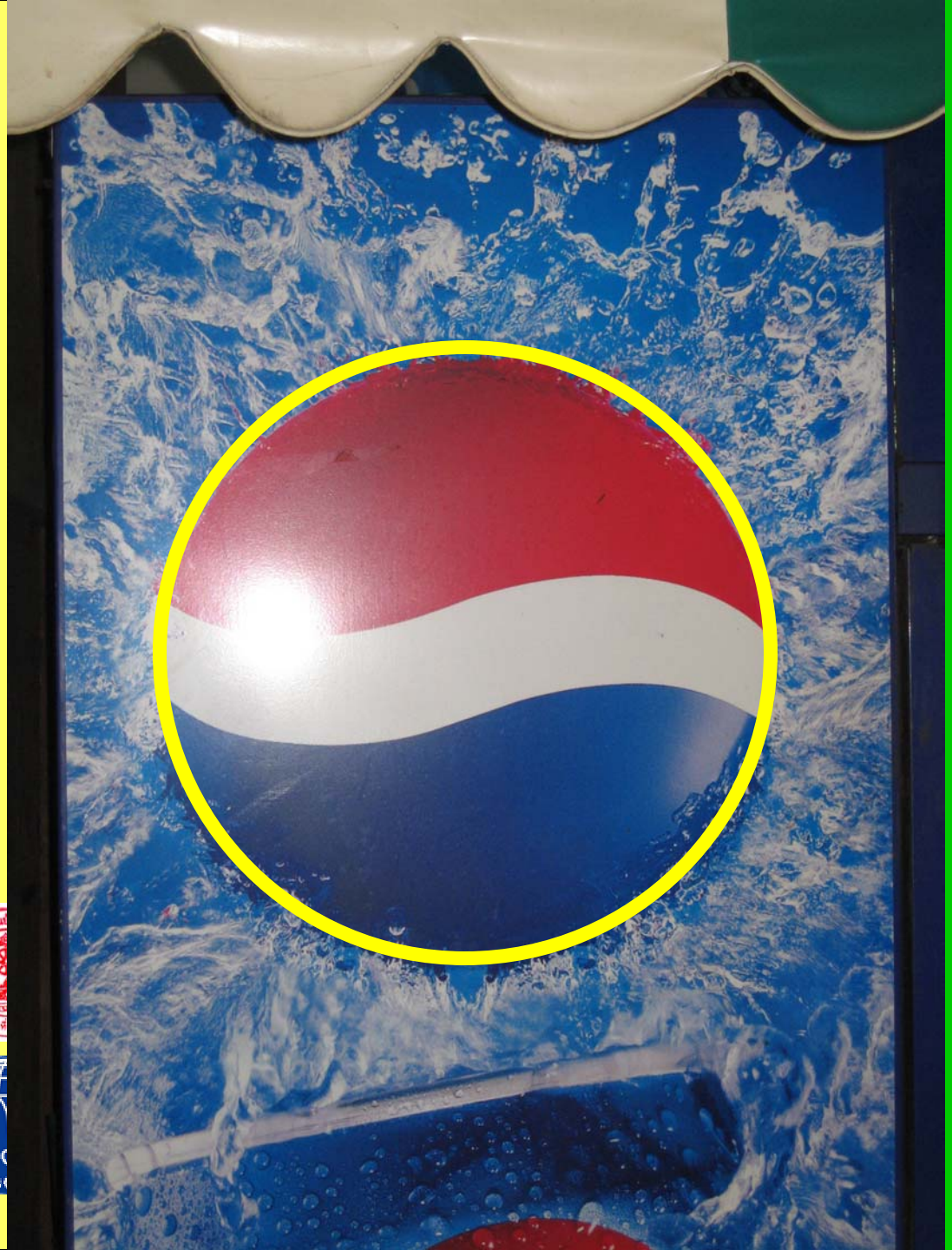

What shape to you see here?

It is a circle.

How did they make this symbol?

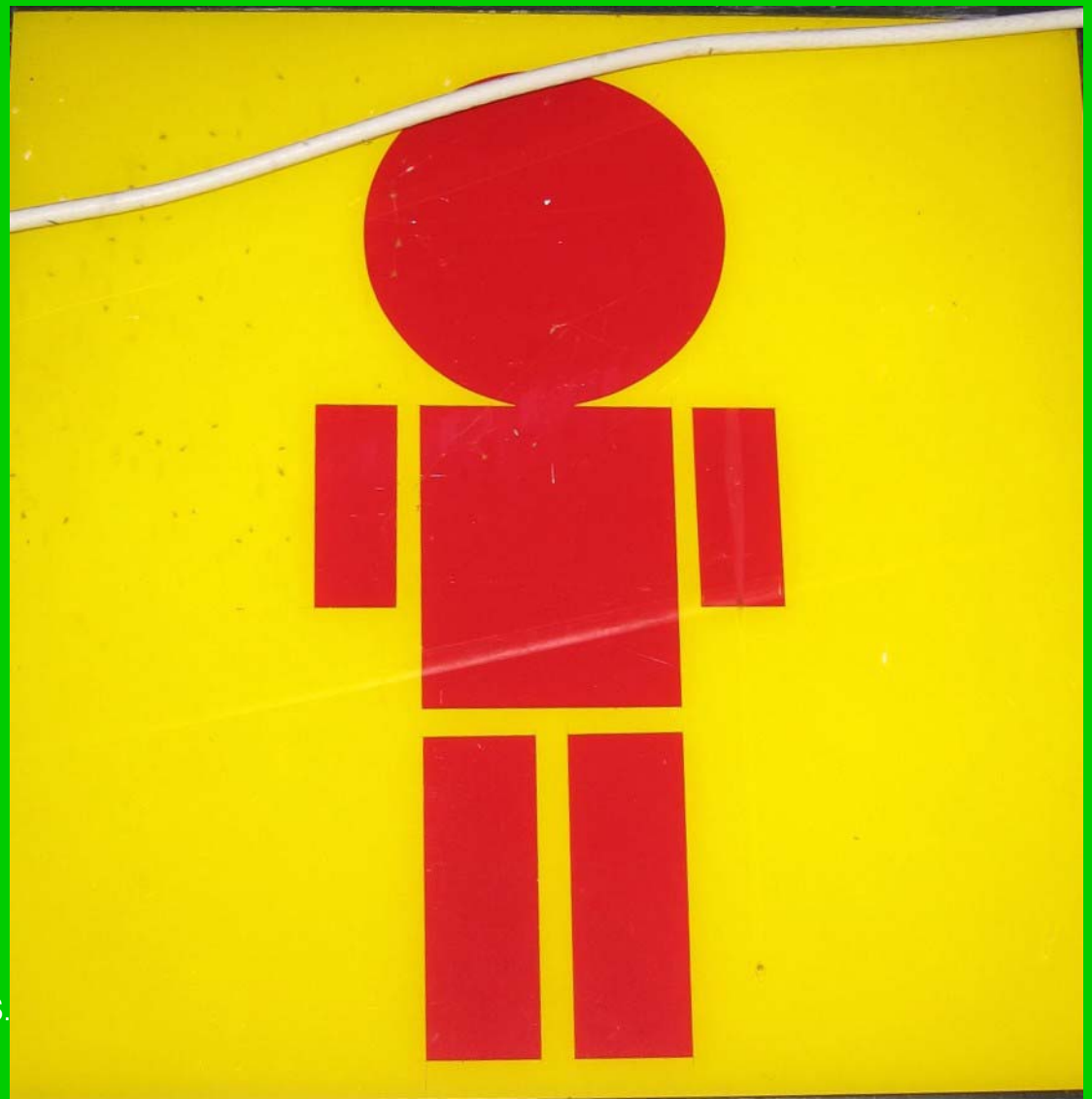

© 2007, G.K Lee & S.

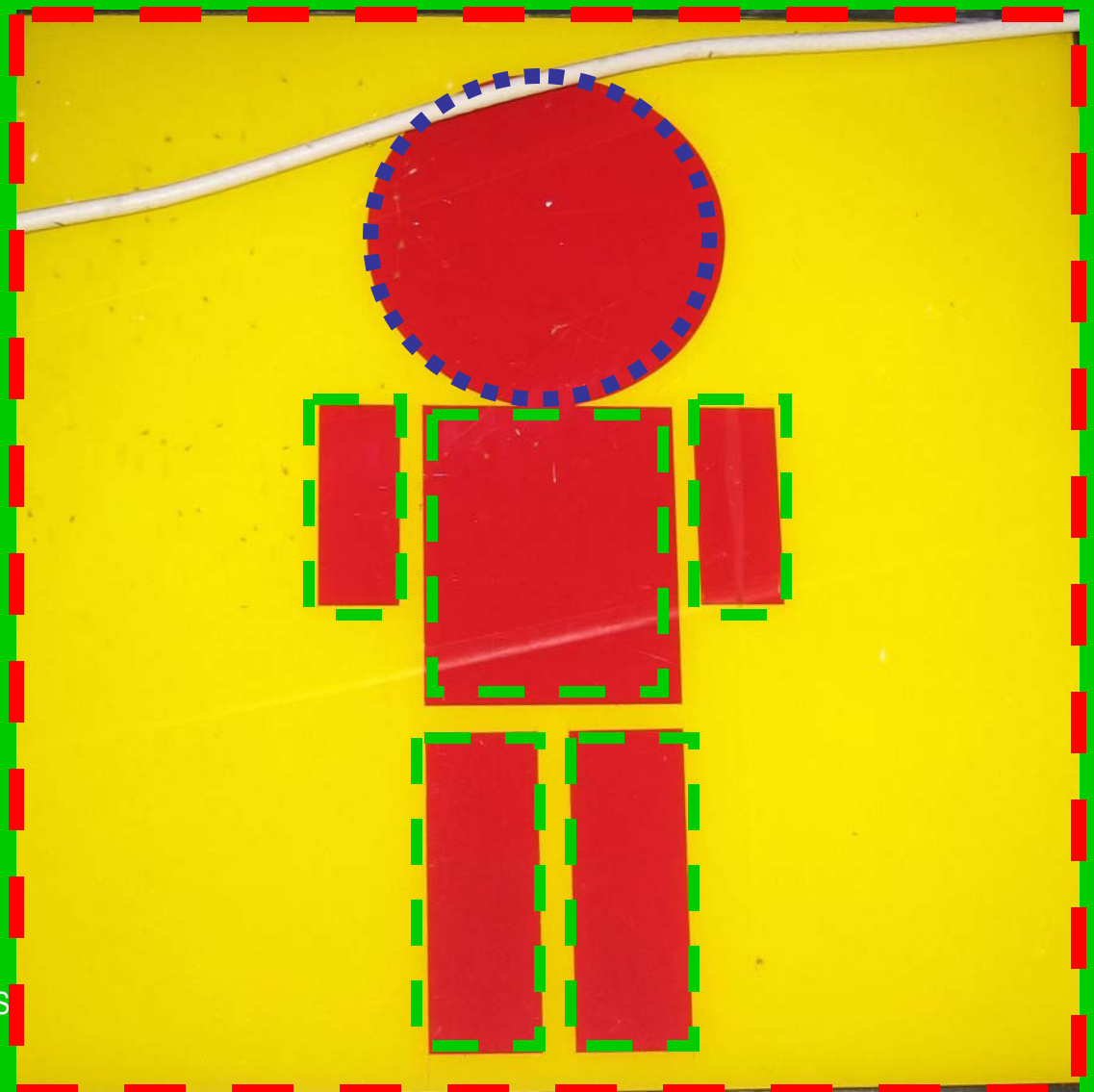

They used a square, some rectangles, and a circle.

© 2007, G.K Lee & S

How can you make this symbol?

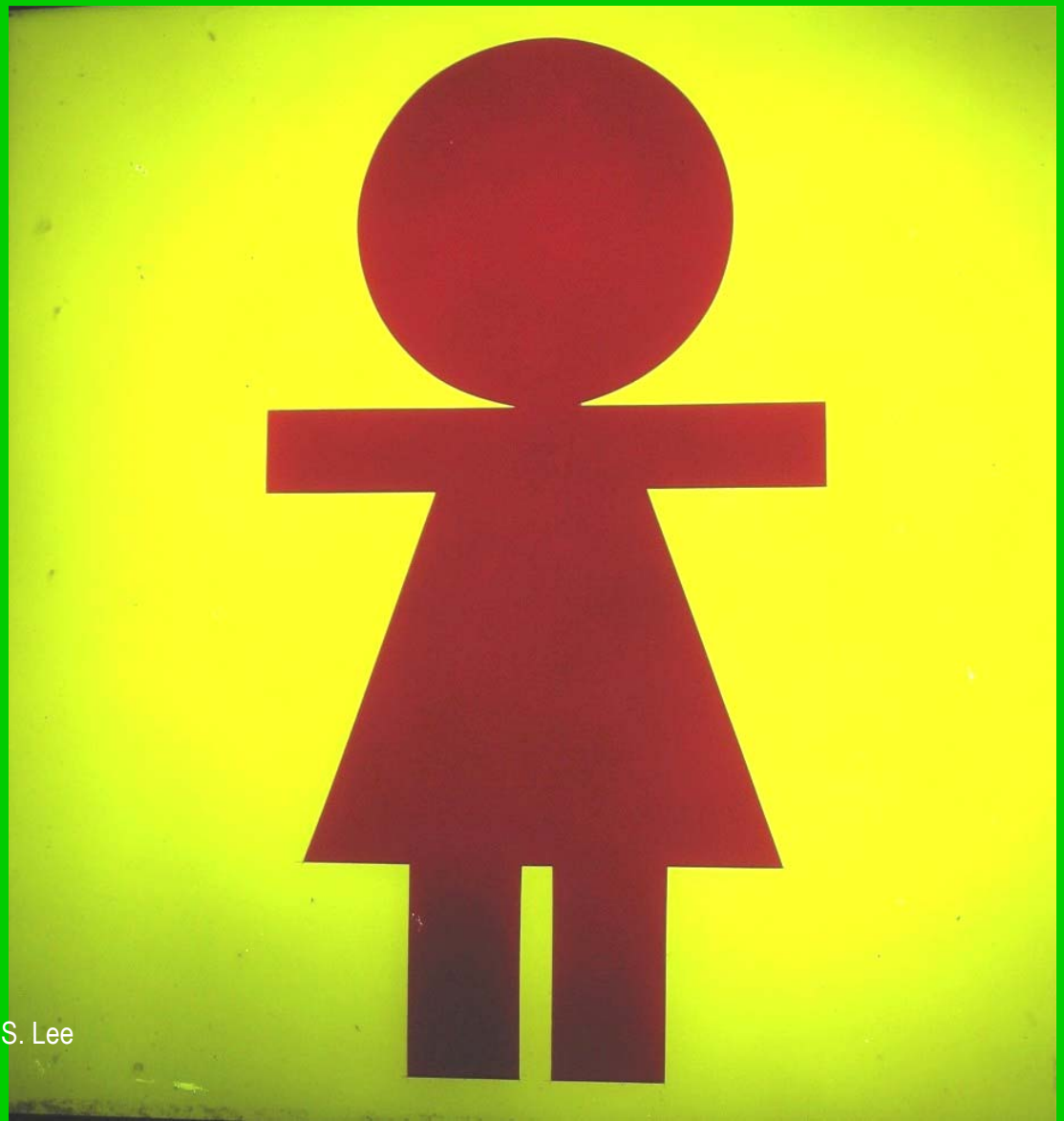

© 2007, G.K Lee & S. Lee

Start with a square, circle, two triangles and some rectangles.

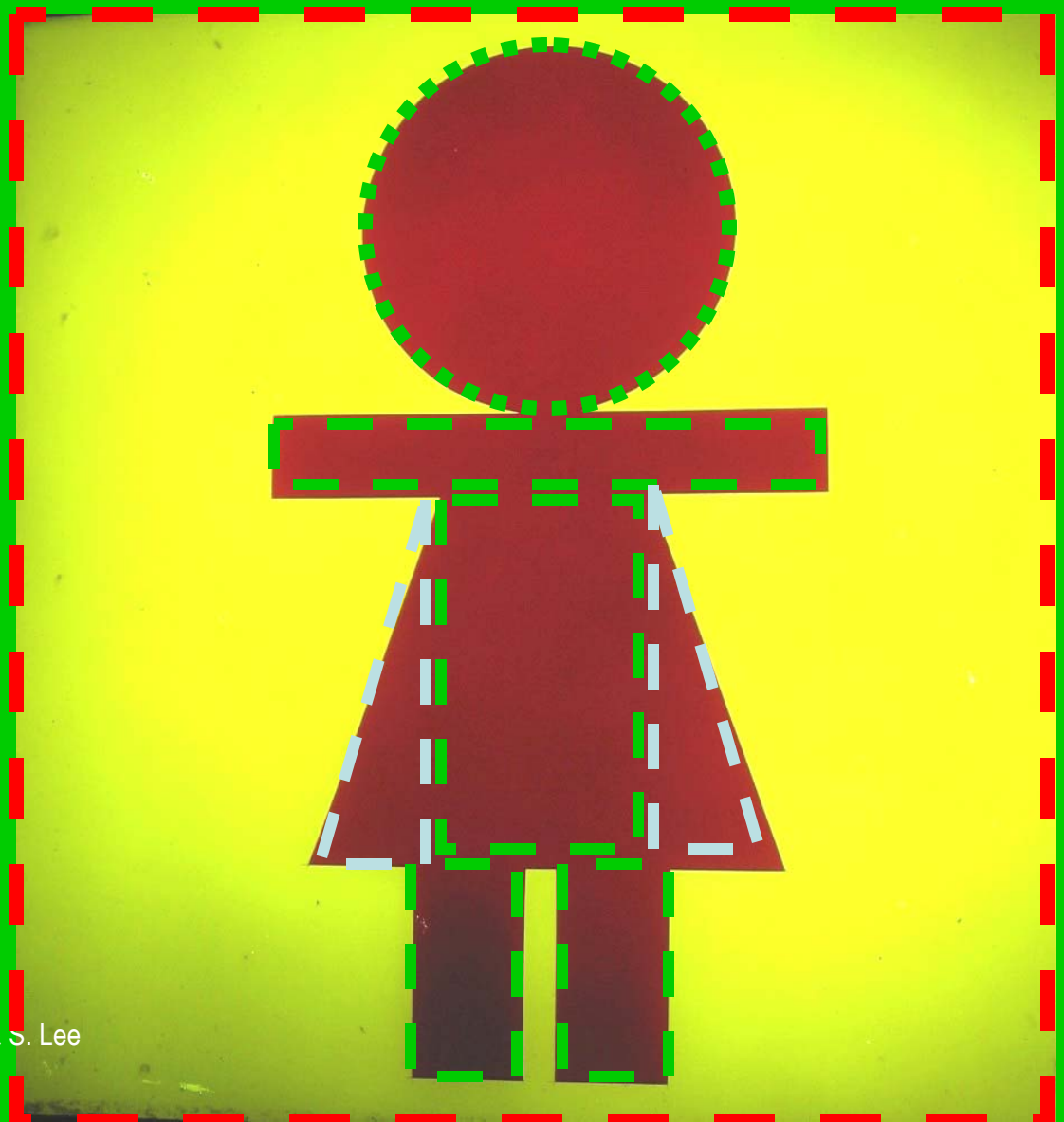

© 2007, G.K Lee & S. Lee

Start with a square, circle, and some rectangles.

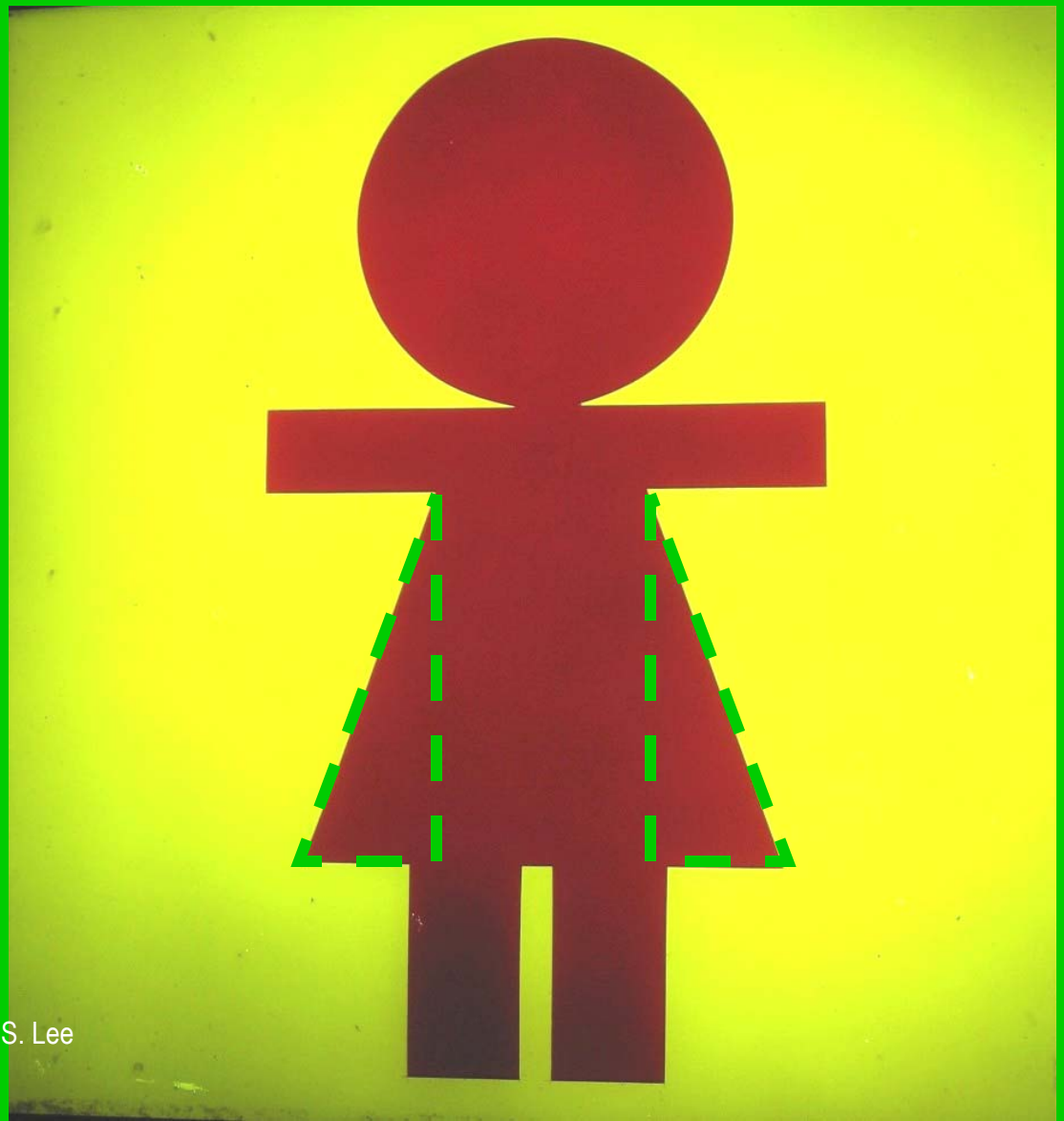

© 2007, G.K Lee & S. Lee

How many rectangles can you find?

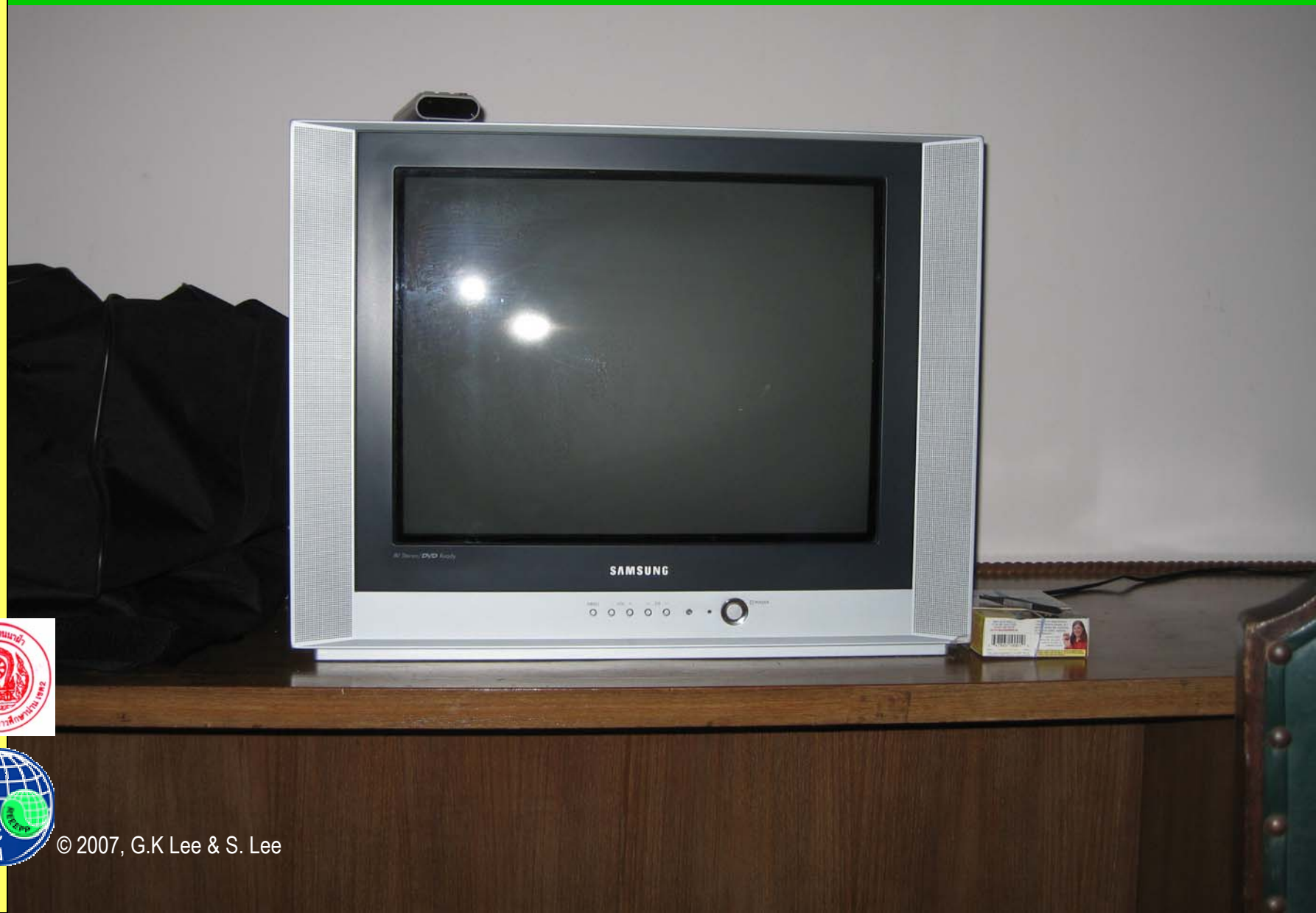

© 2007, G.K Lee & S. Lee

How many rectangles can you find?

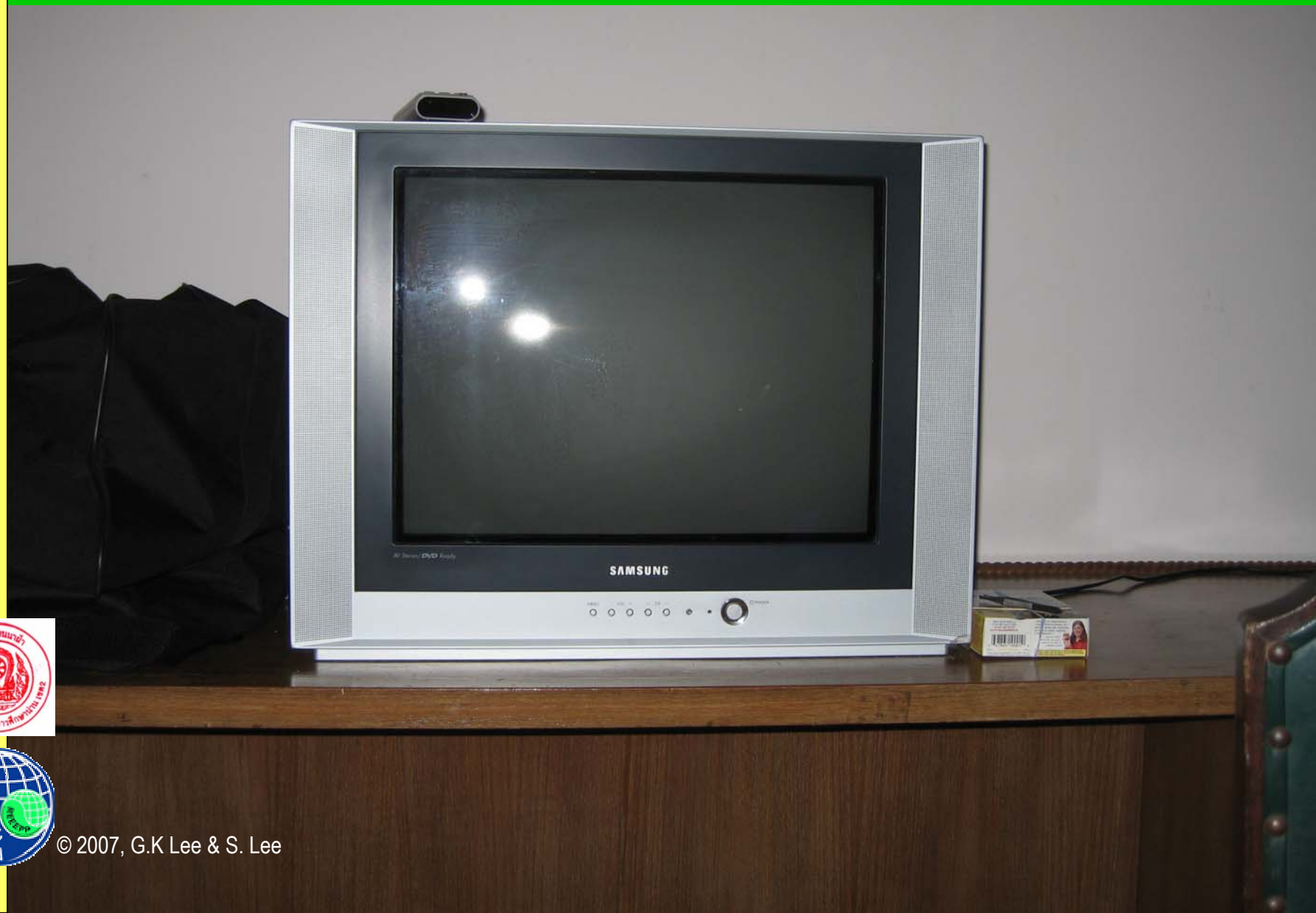

© 2007, G.K Lee & S. Lee

We found seven rectangles.

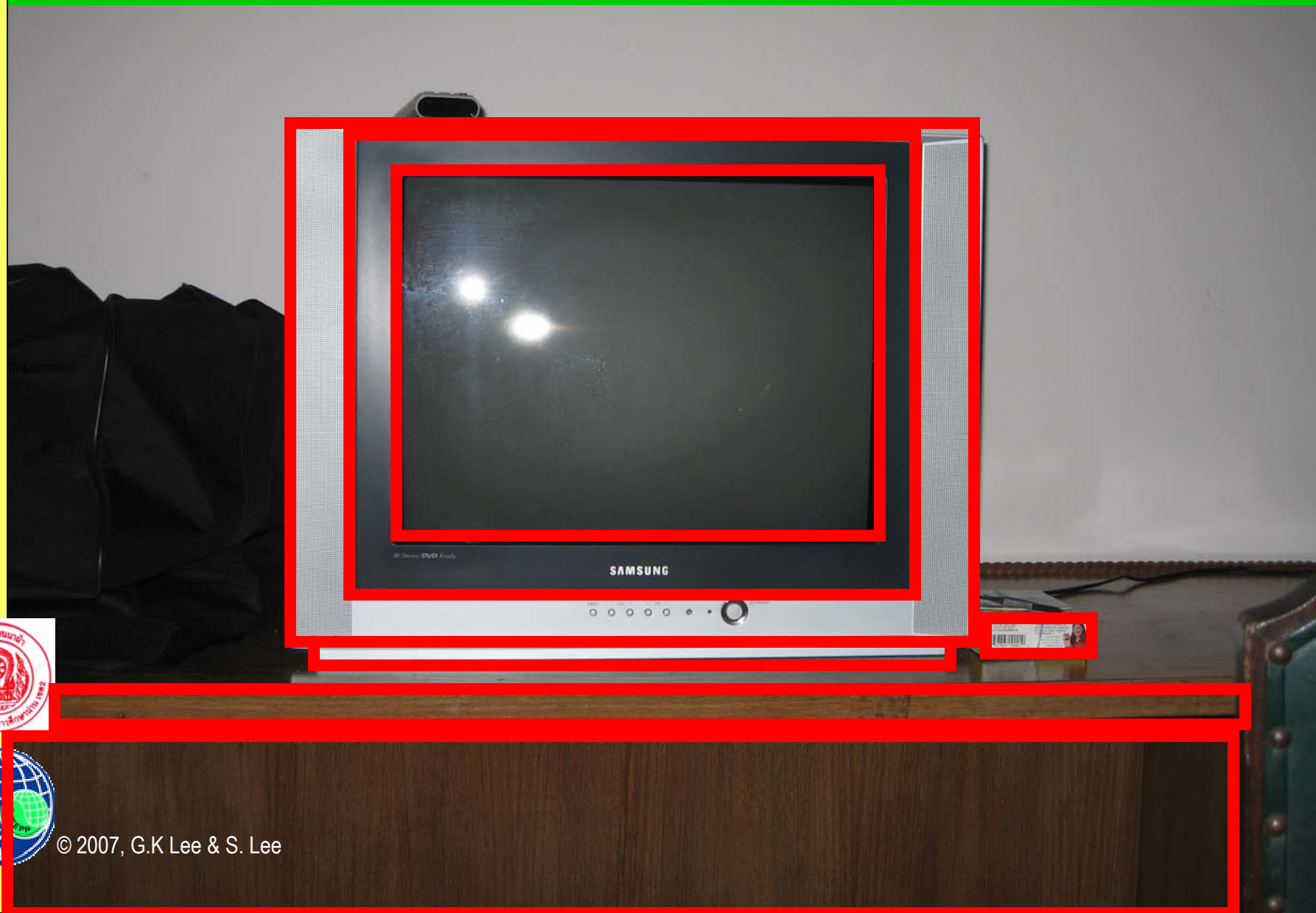

© 2007, G.K Lee & S. Lee

Do you see any rectangles?

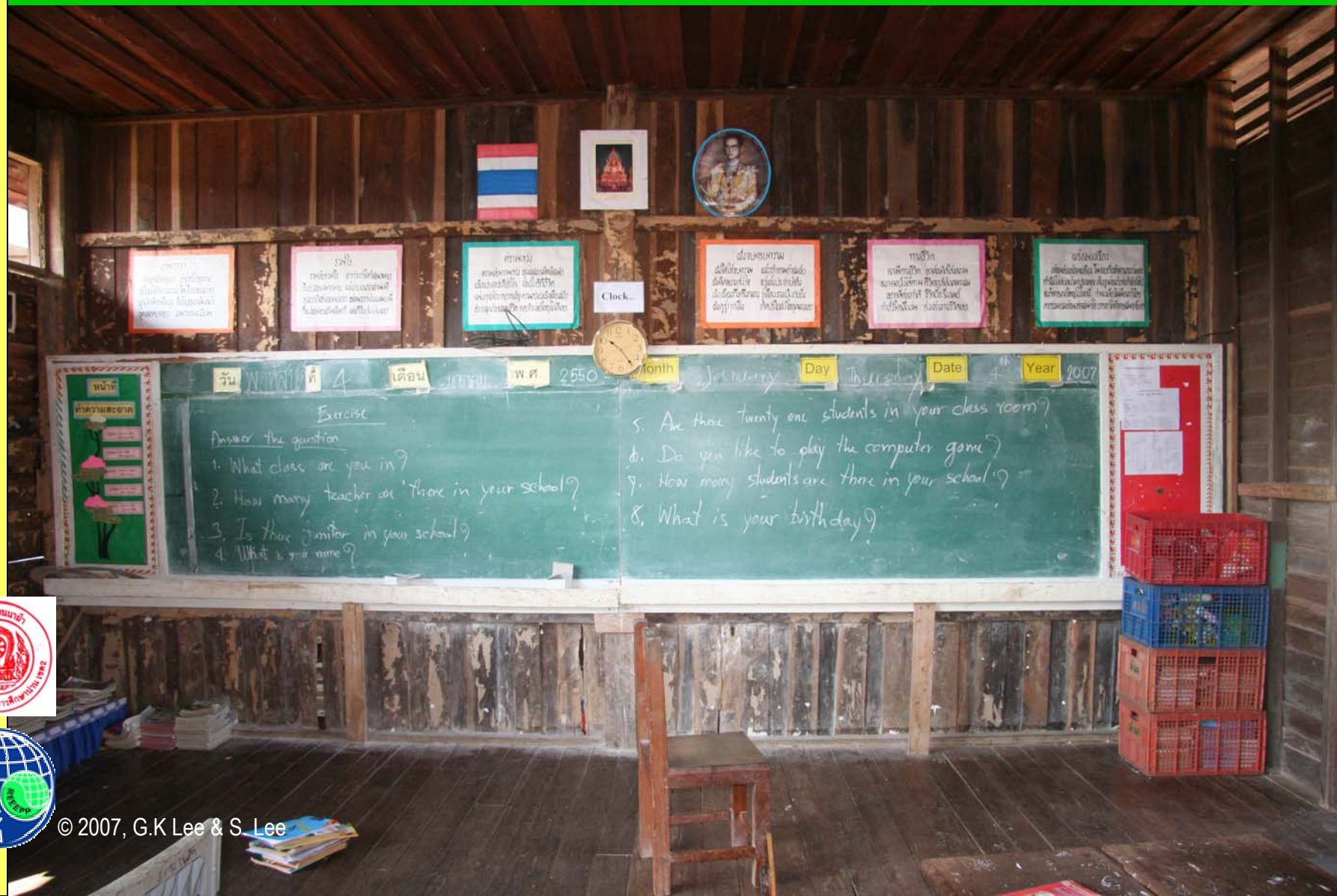

© 2007, G.K Lee & S. Lee

Here are some rectangles.

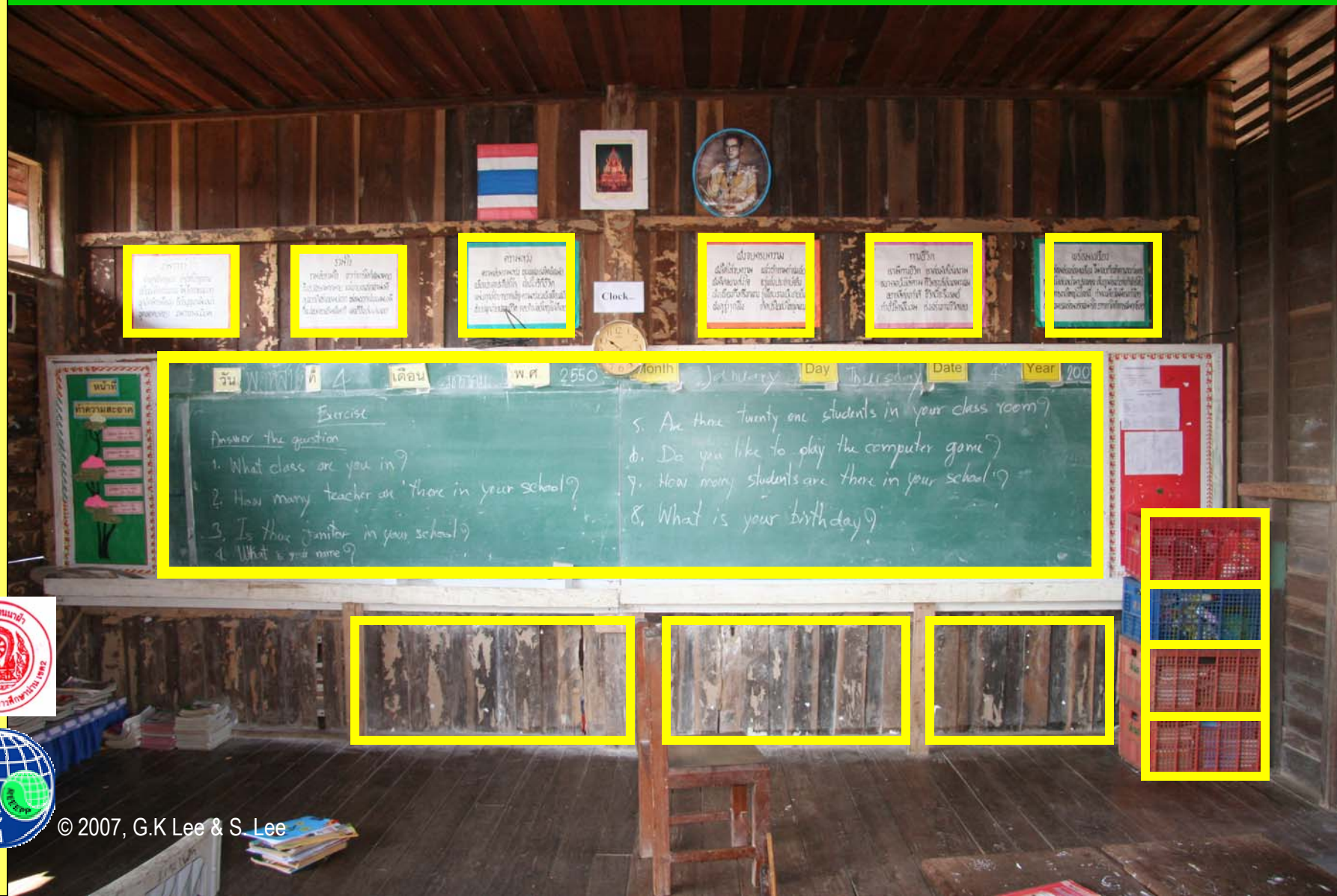

© 2007, G.K Lee & S. Lee

Here are more rectangles.

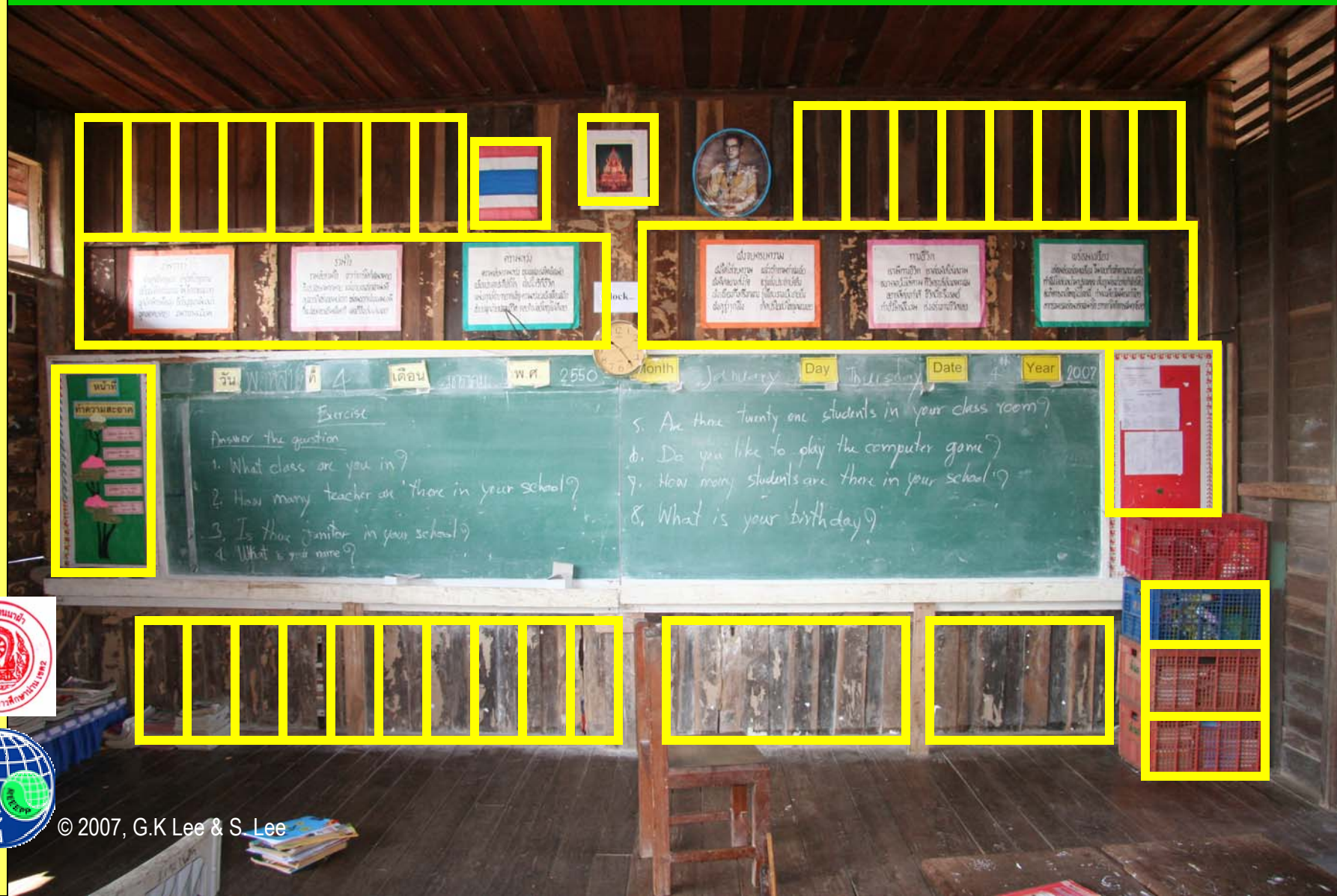

© 2007, G.K Lee & S. Lee

What shapes can you find?

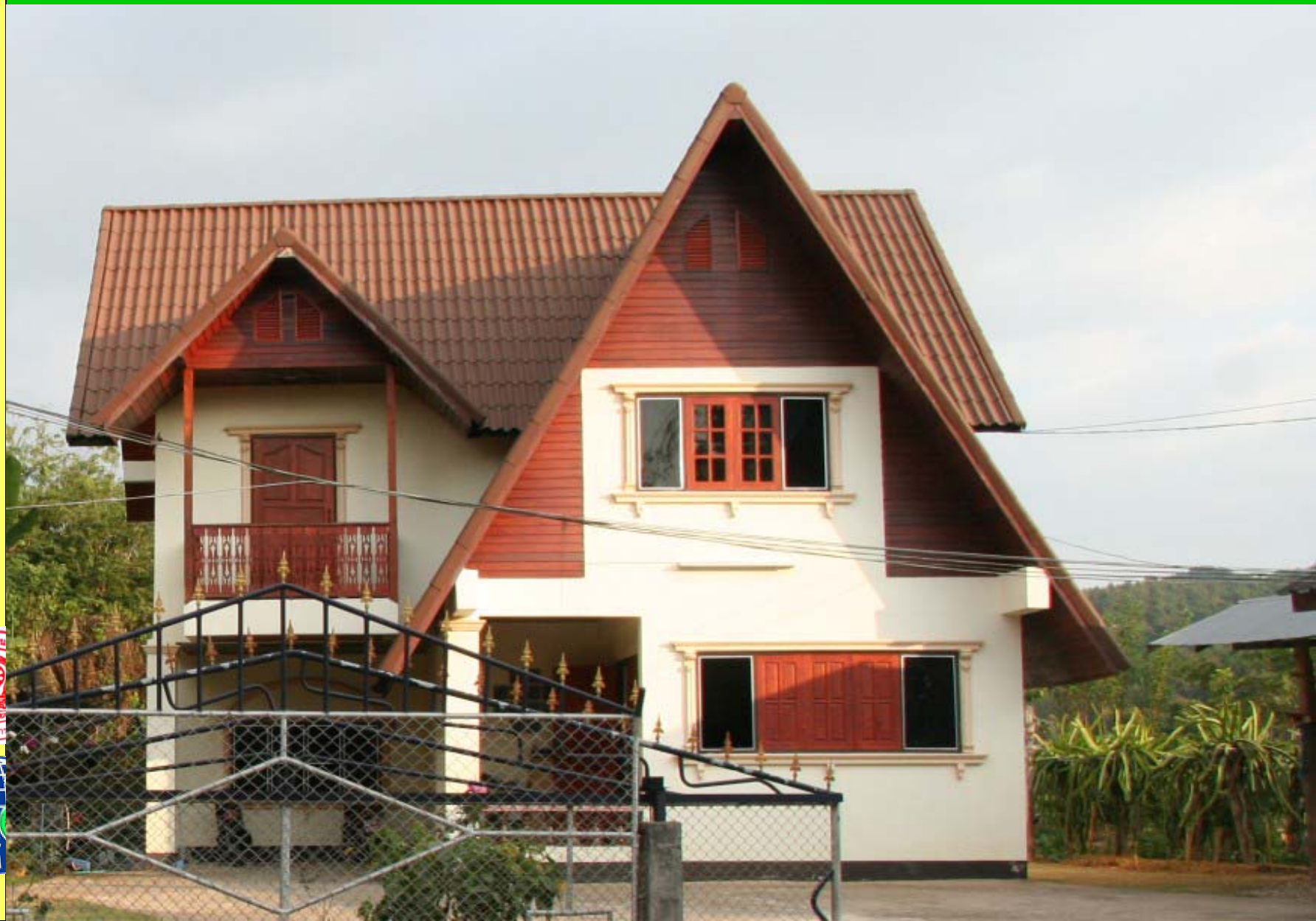

Do you see any rectangles?

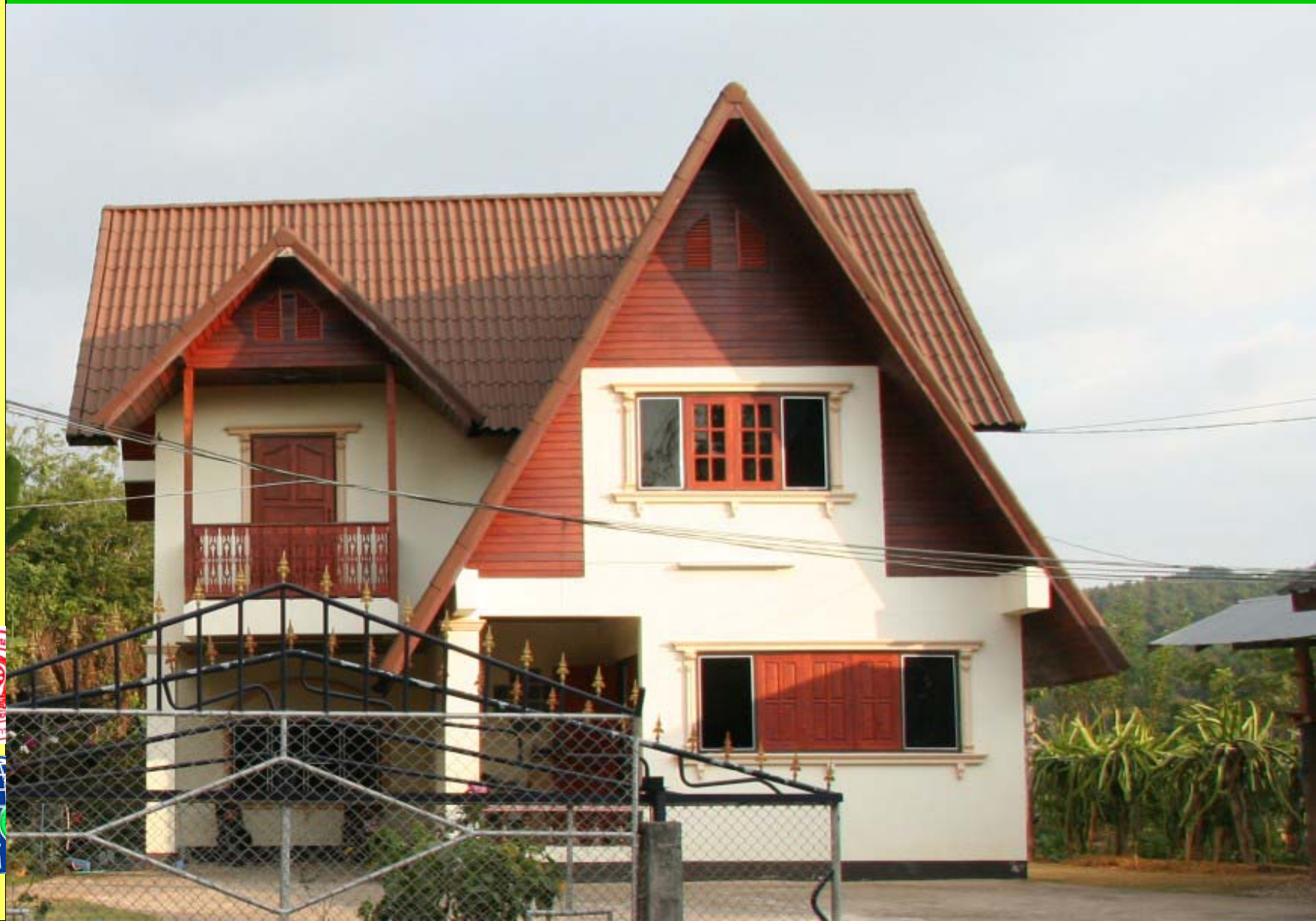

Here are some rectangles

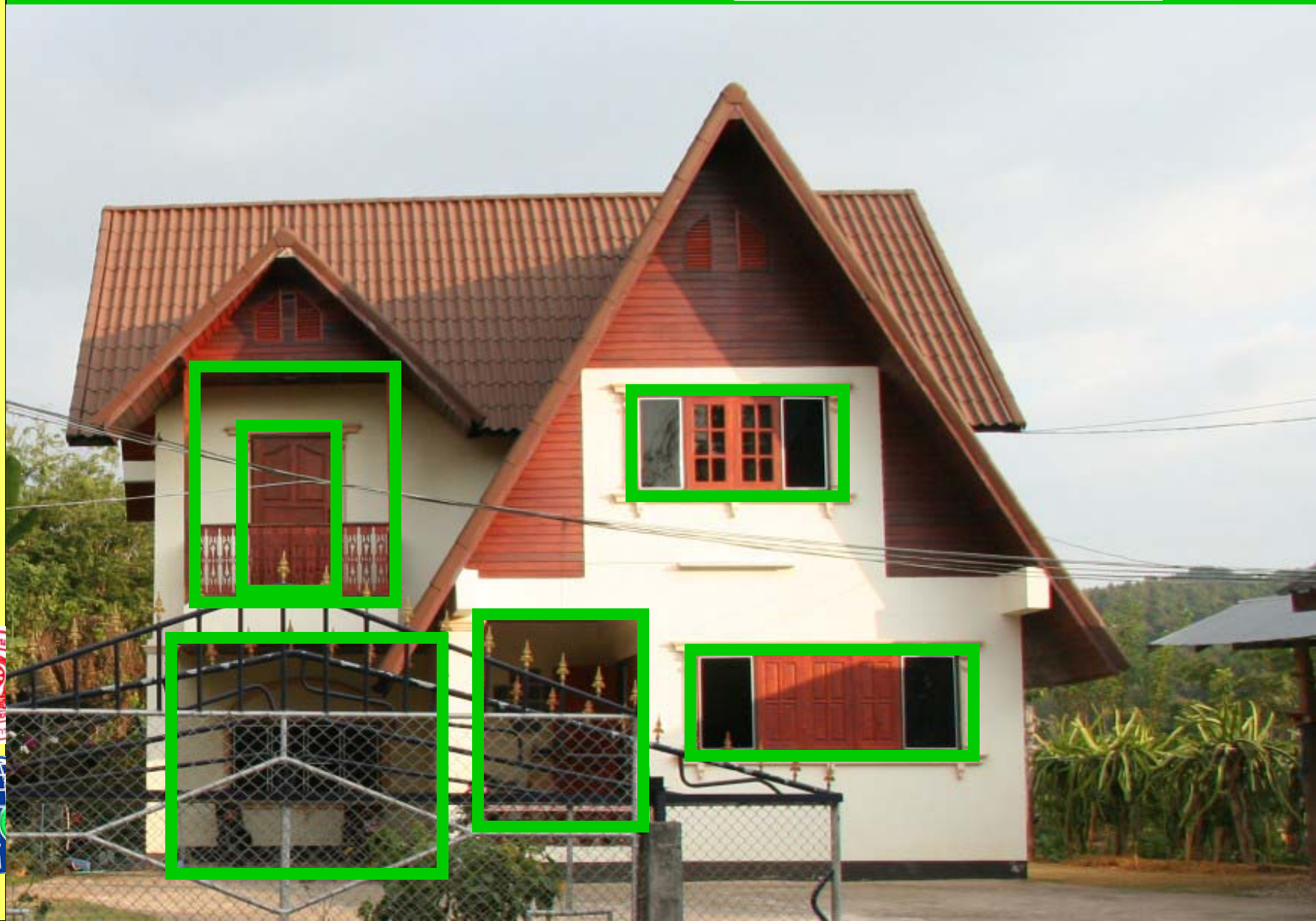

Do you see any triangles?

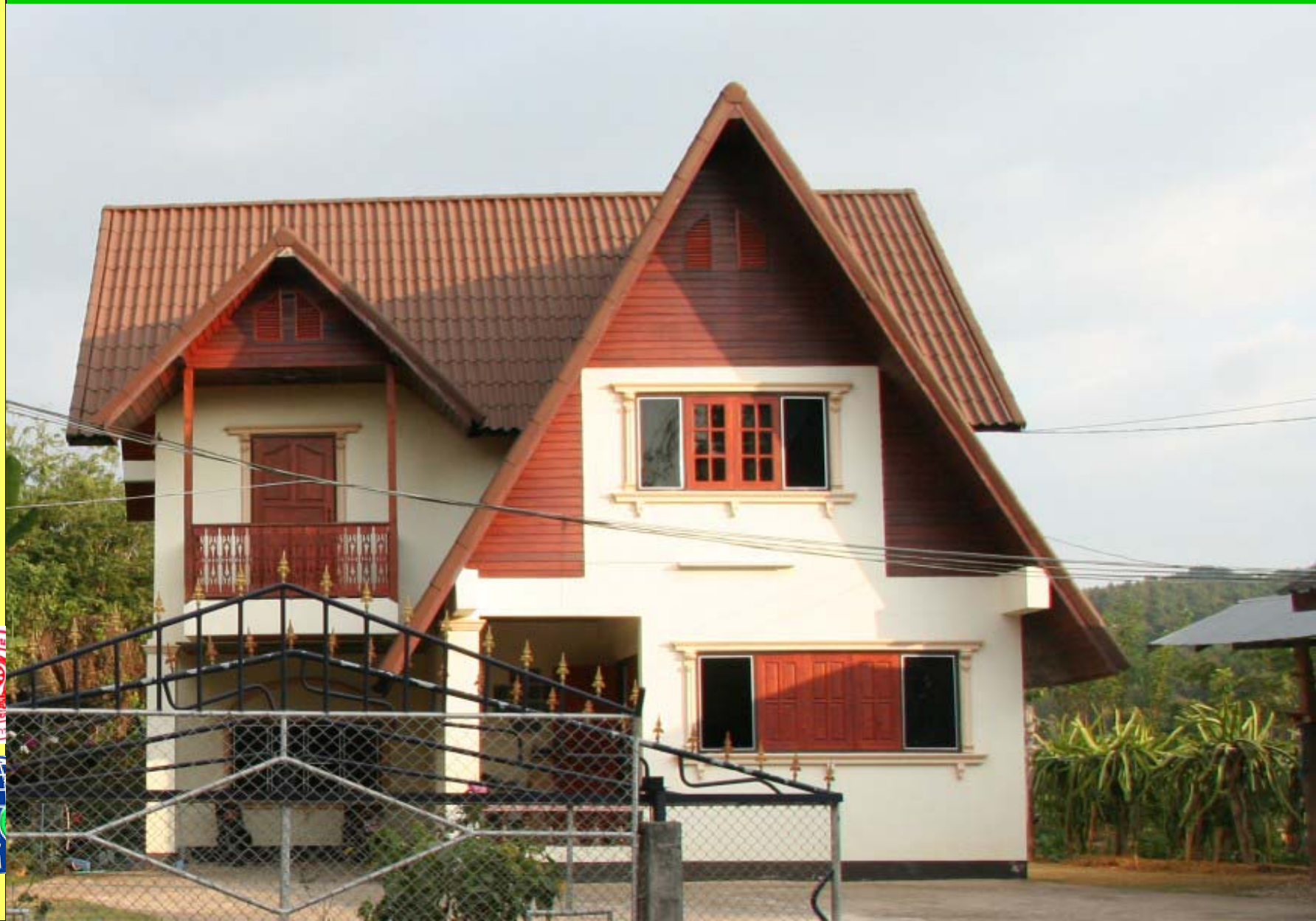

Here are some triangles.

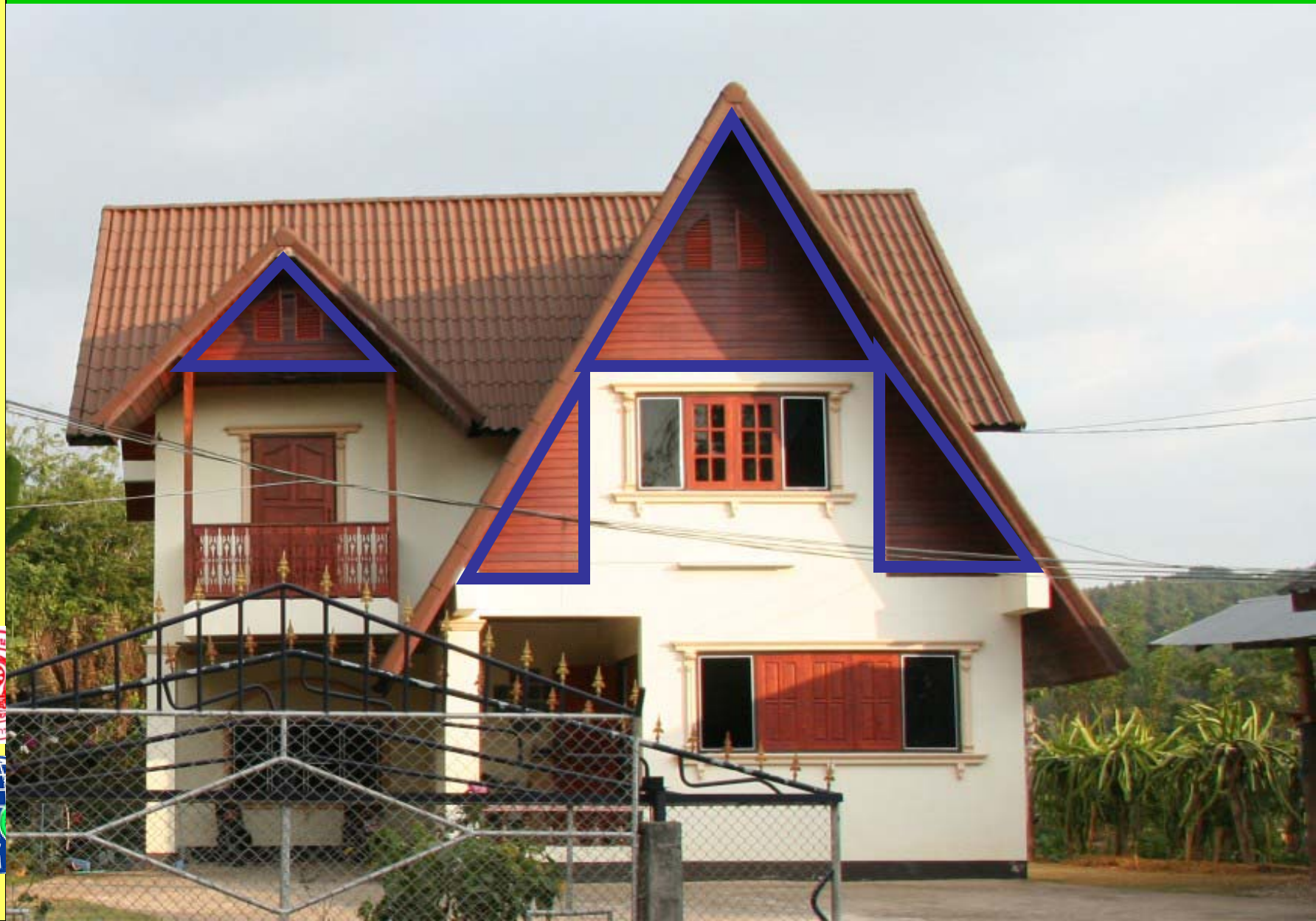

What shapes can you find?

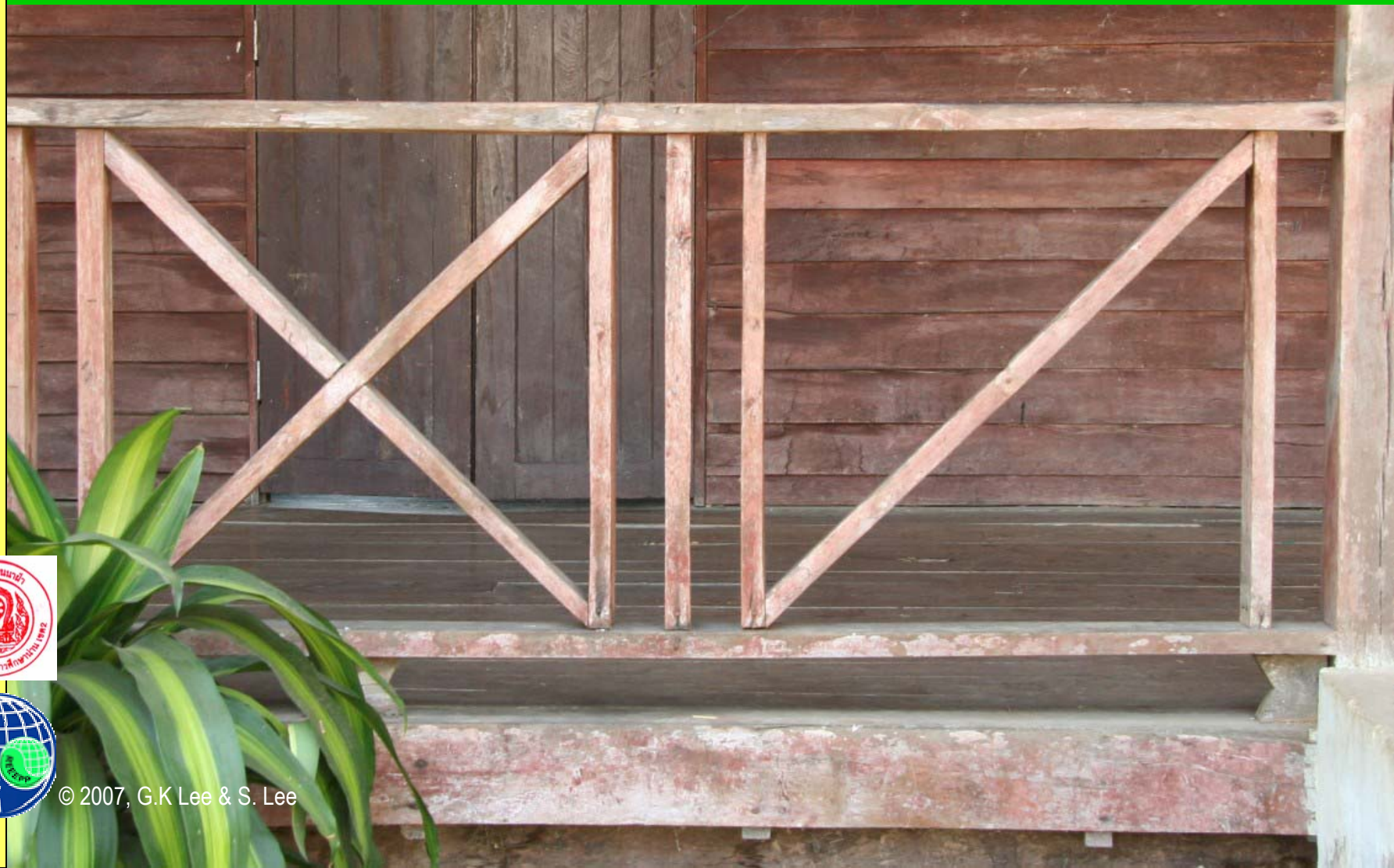

© 2007, G.K Lee & S. Lee

There are squares, triangles, and rectangles in this picture.

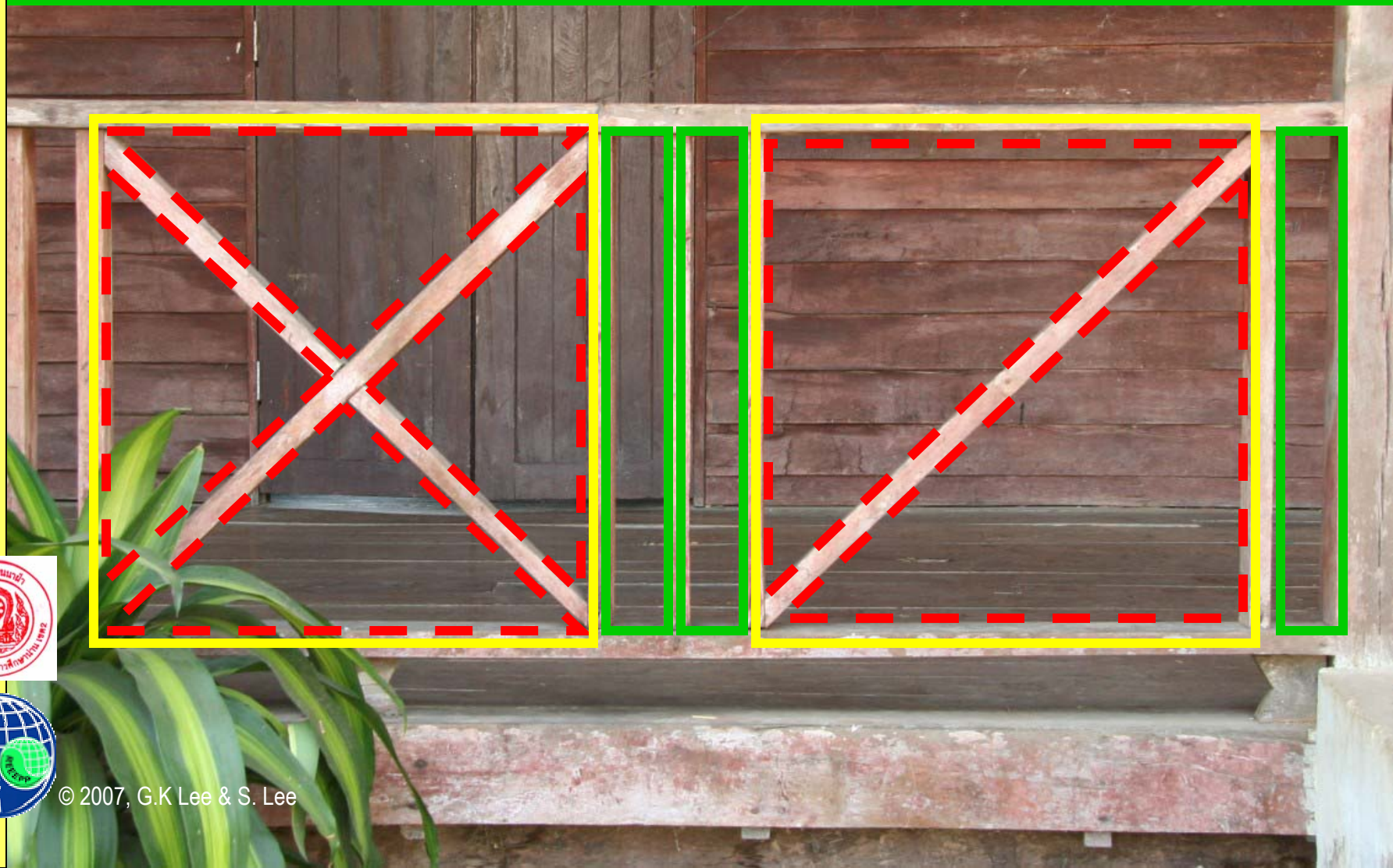

© 2007, G.K Lee & S. Lee

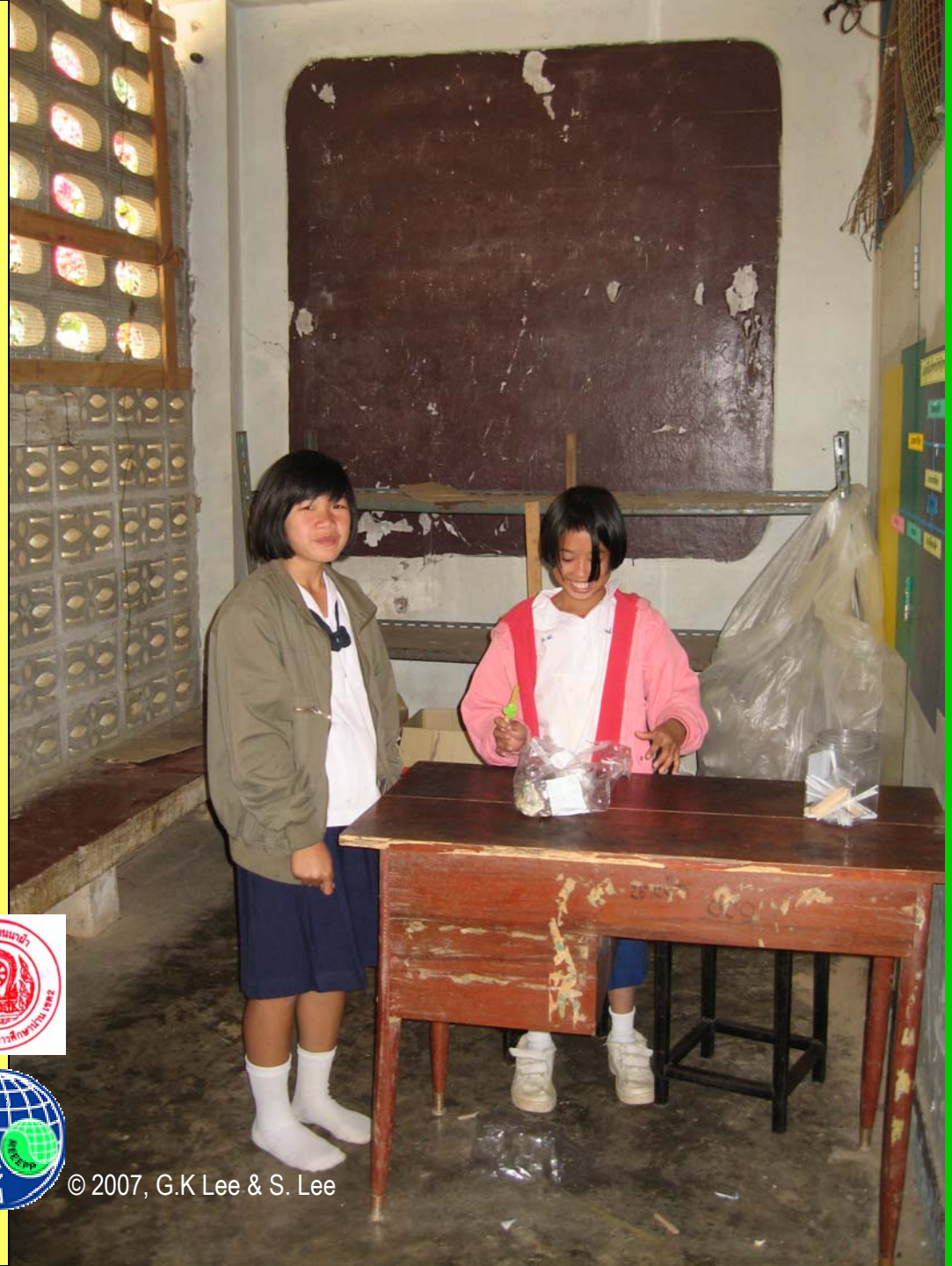

© 2007, G.K Lee & S. Lee

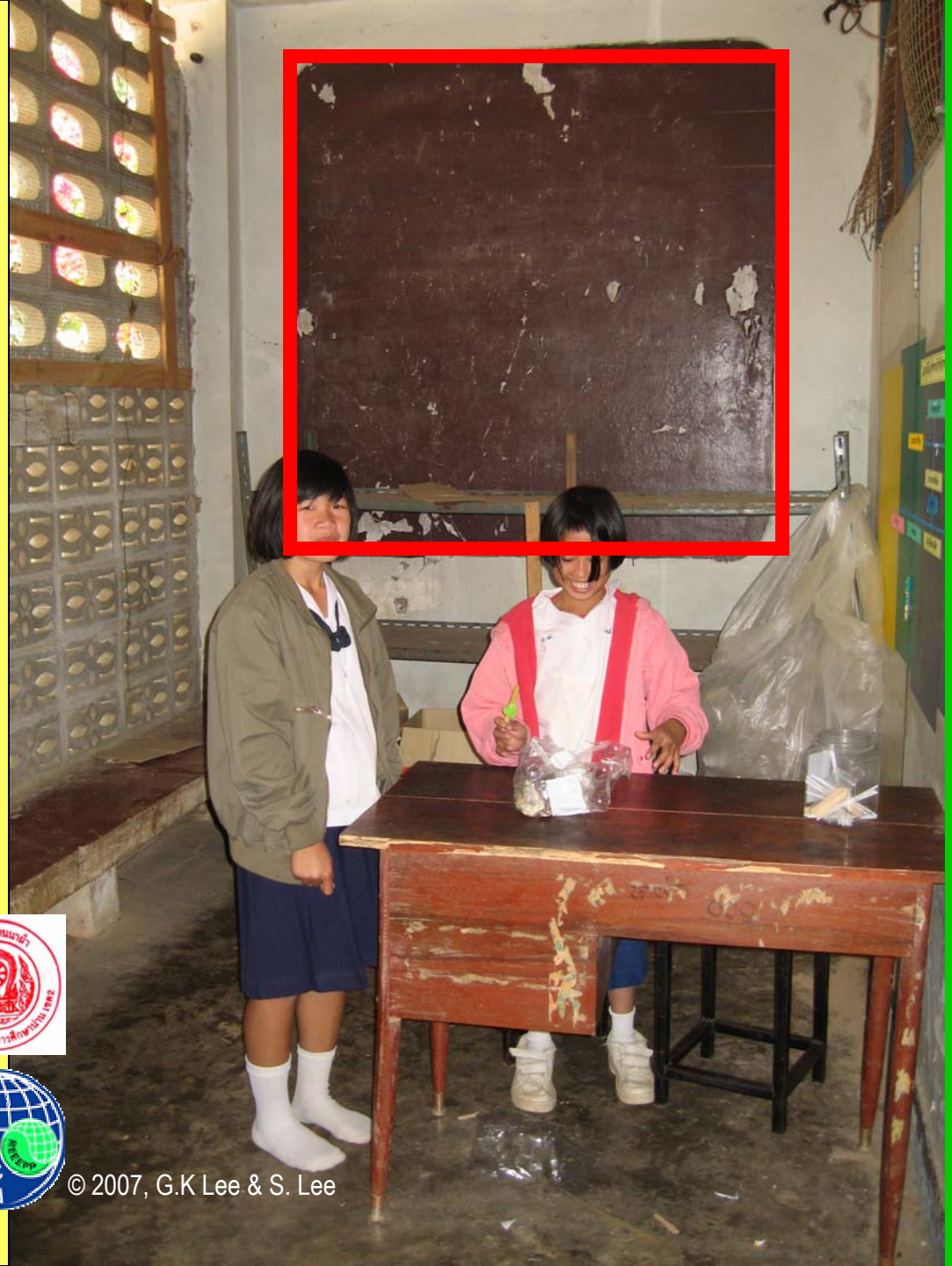

What shapes can you see in this picture?

Can you see the square?

© 2007, G.K Lee & S. Lee

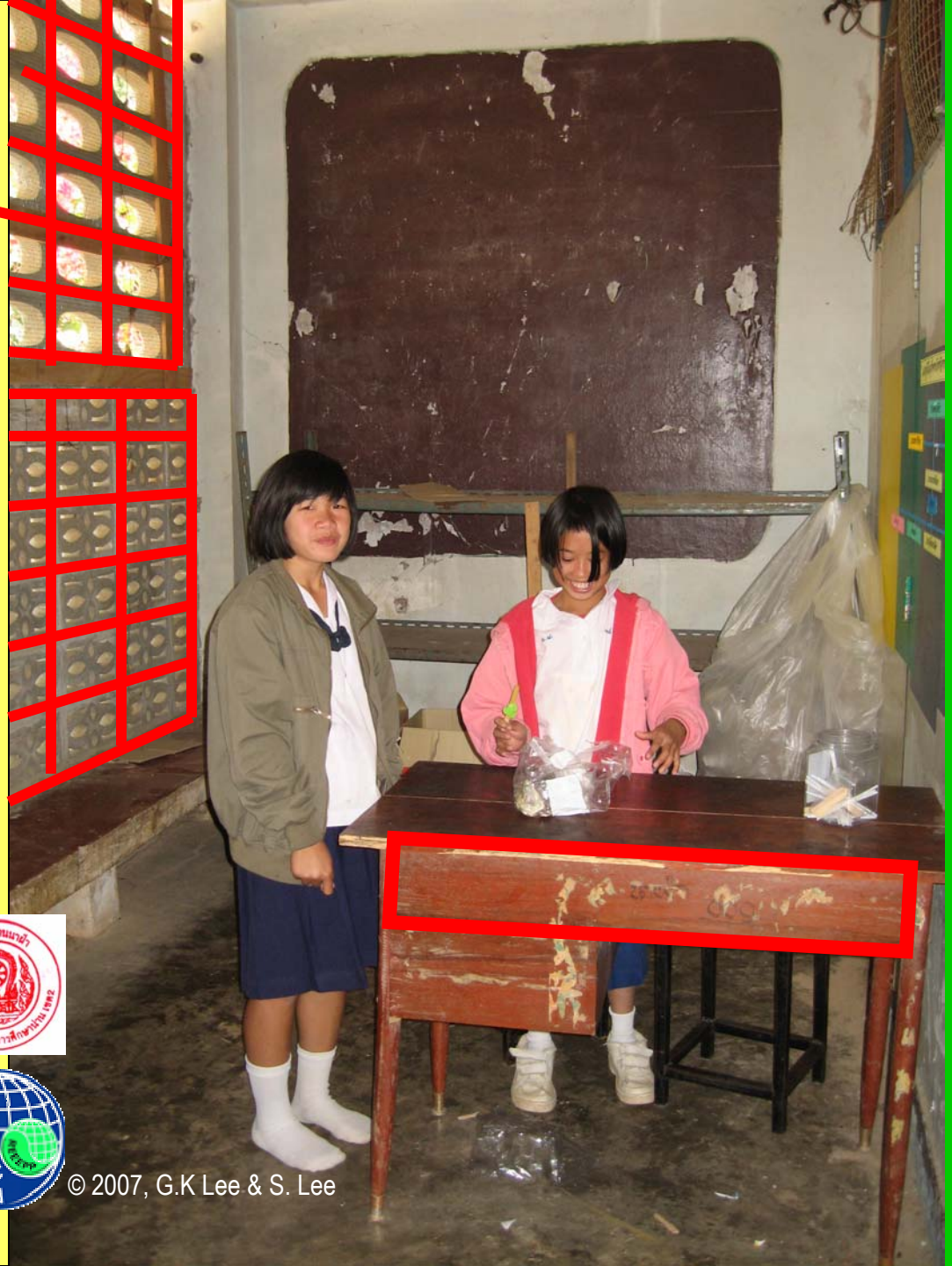

Can you see the rectangles?

© 2007, G.K Lee & S. Lee

What shapes can you see here?

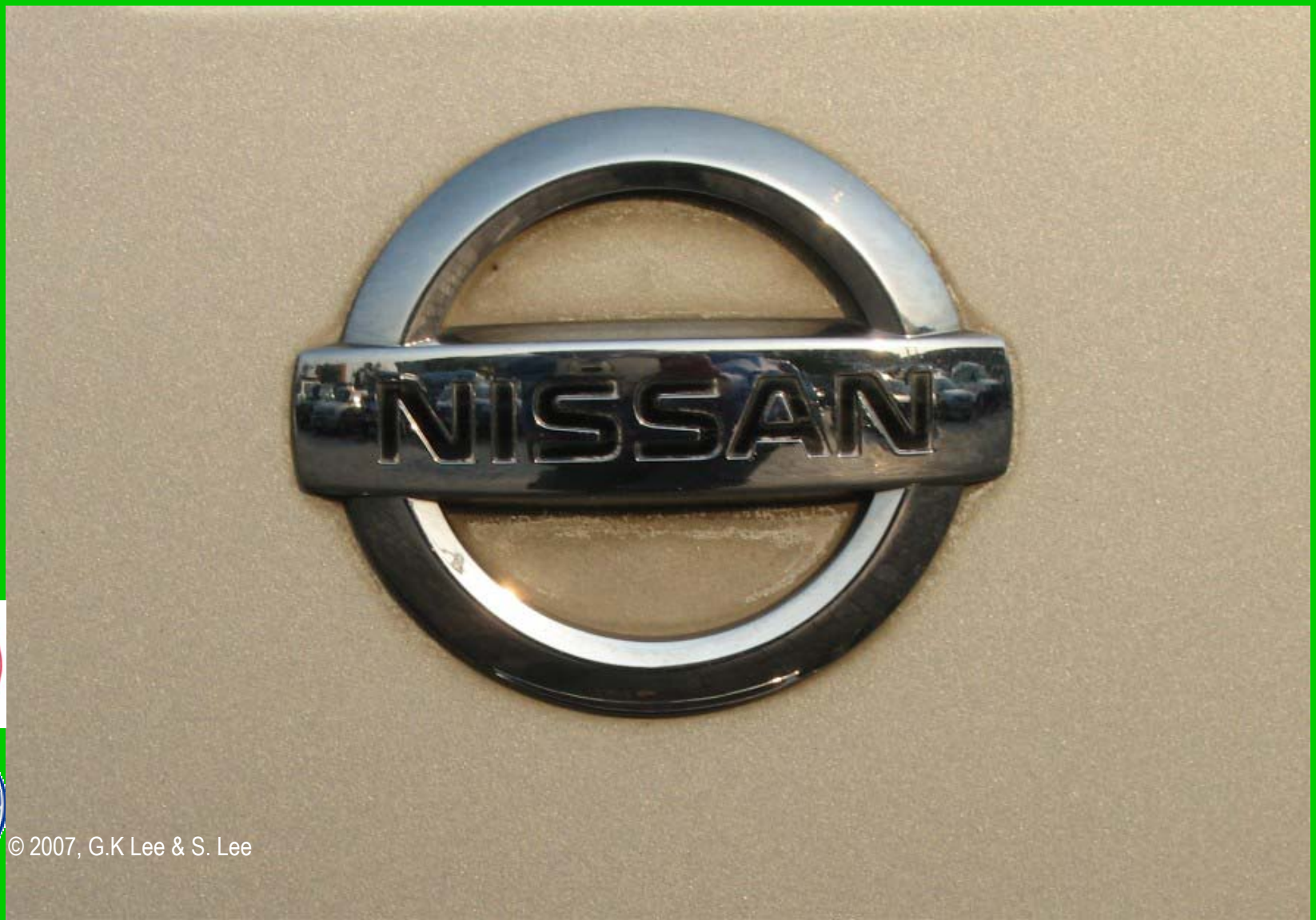

© 2007, G.K Lee & S. Lee

There are circles and a rectangle.

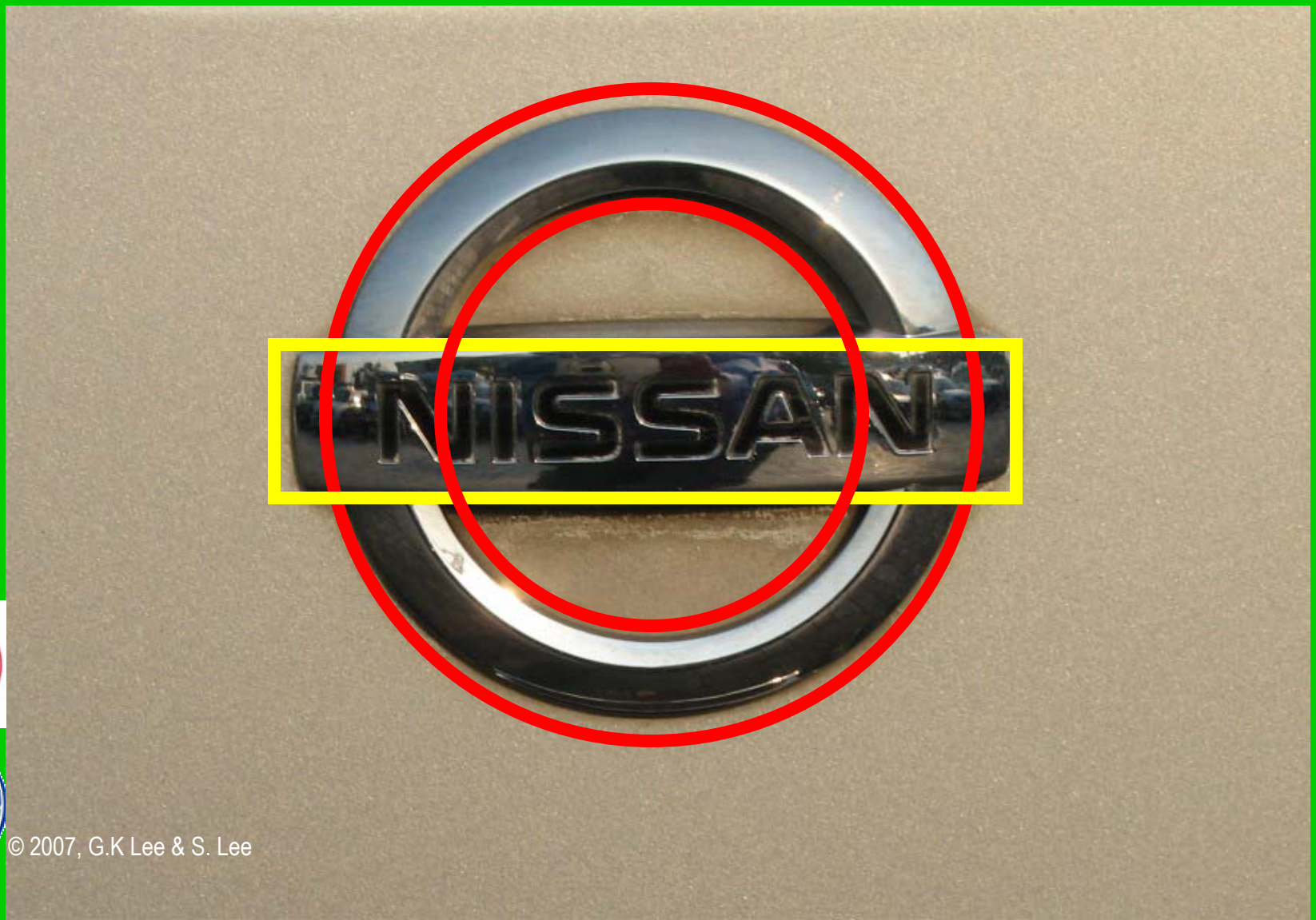

© 2007, G.K Lee & S. Lee

What shapes do you see?

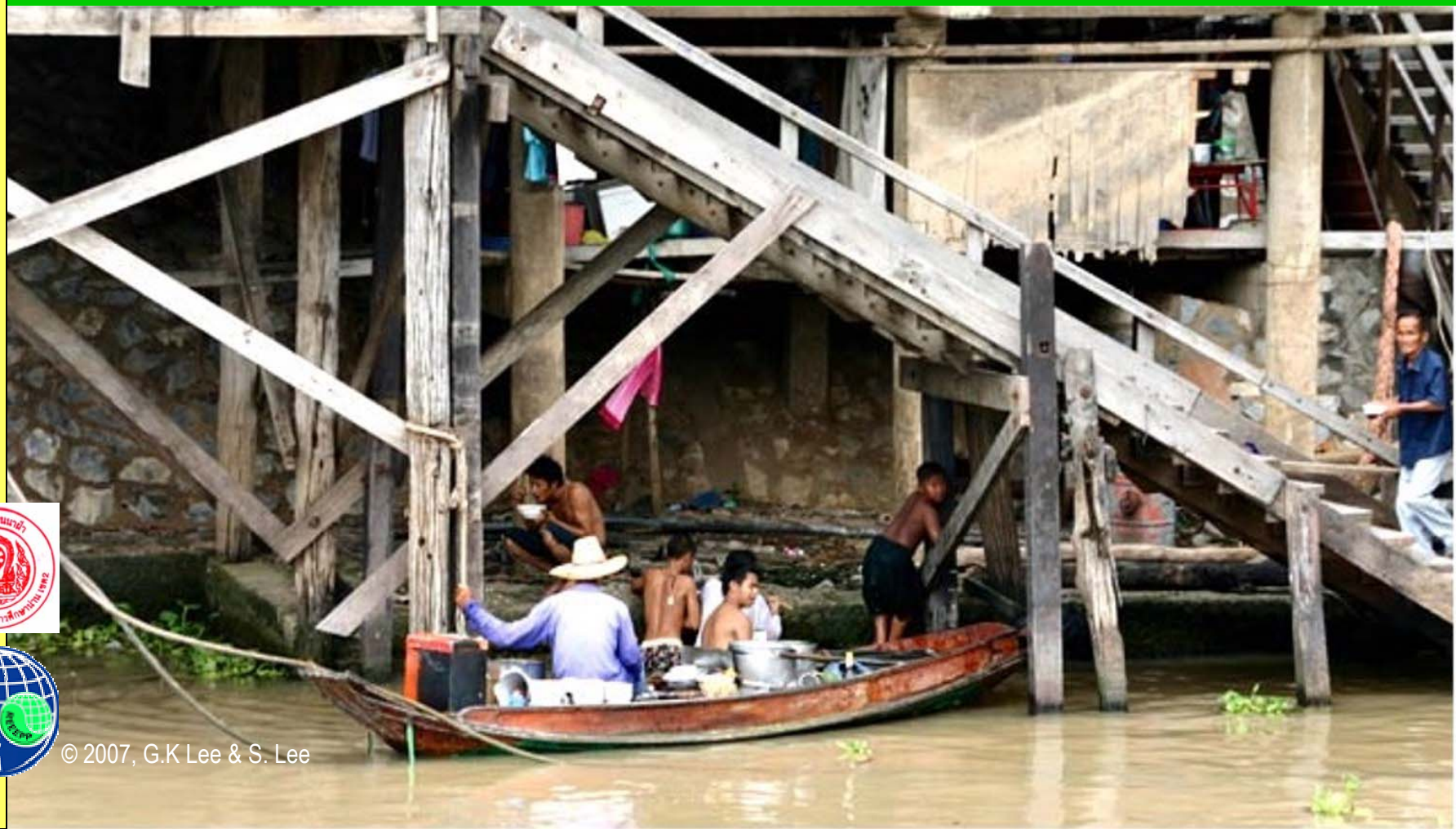

© 2007, G.K Lee & S. Lee

Here are some rectangles.

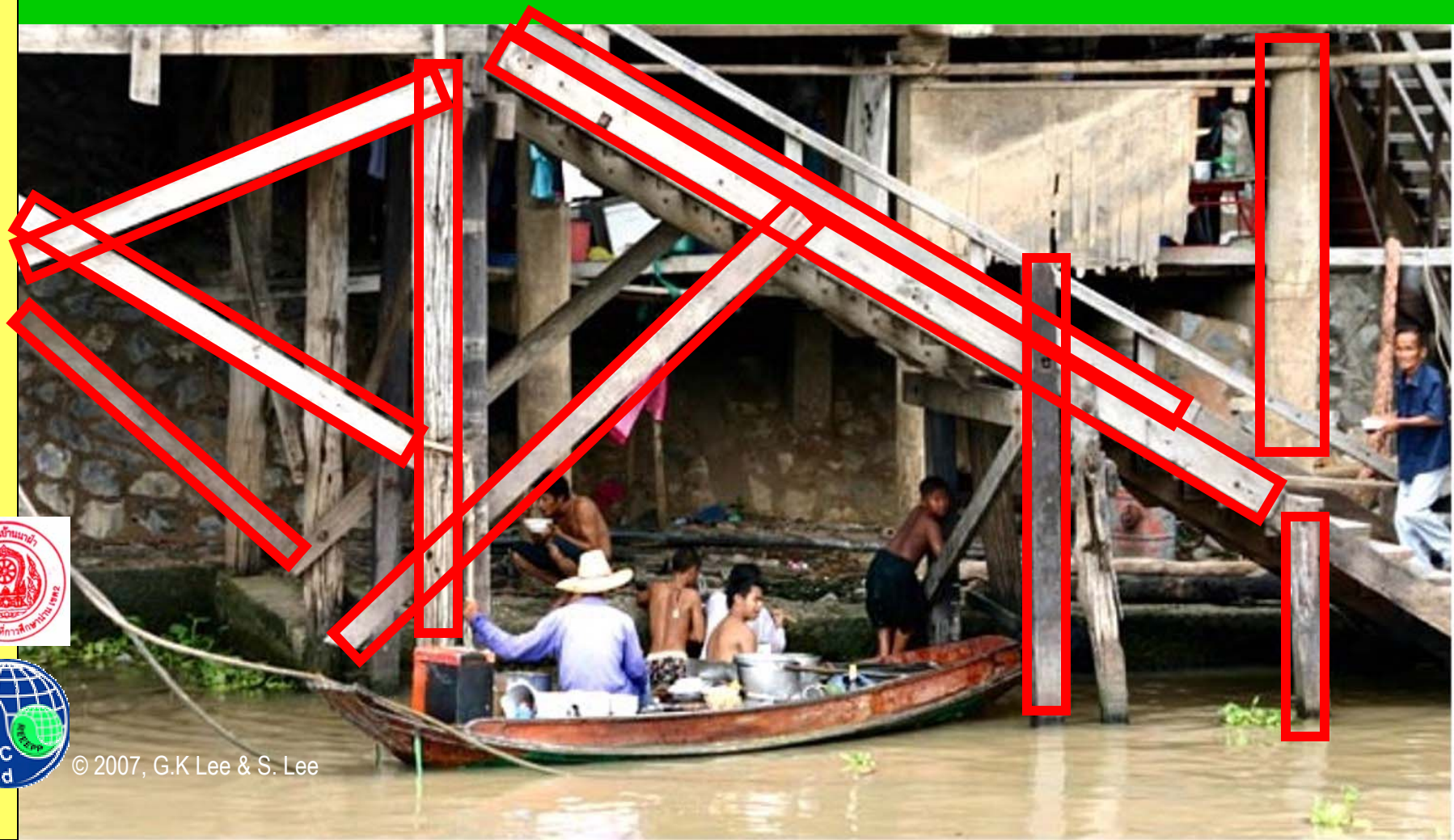

© 2007, G.K Lee & S. Lee

Here are some triangles.

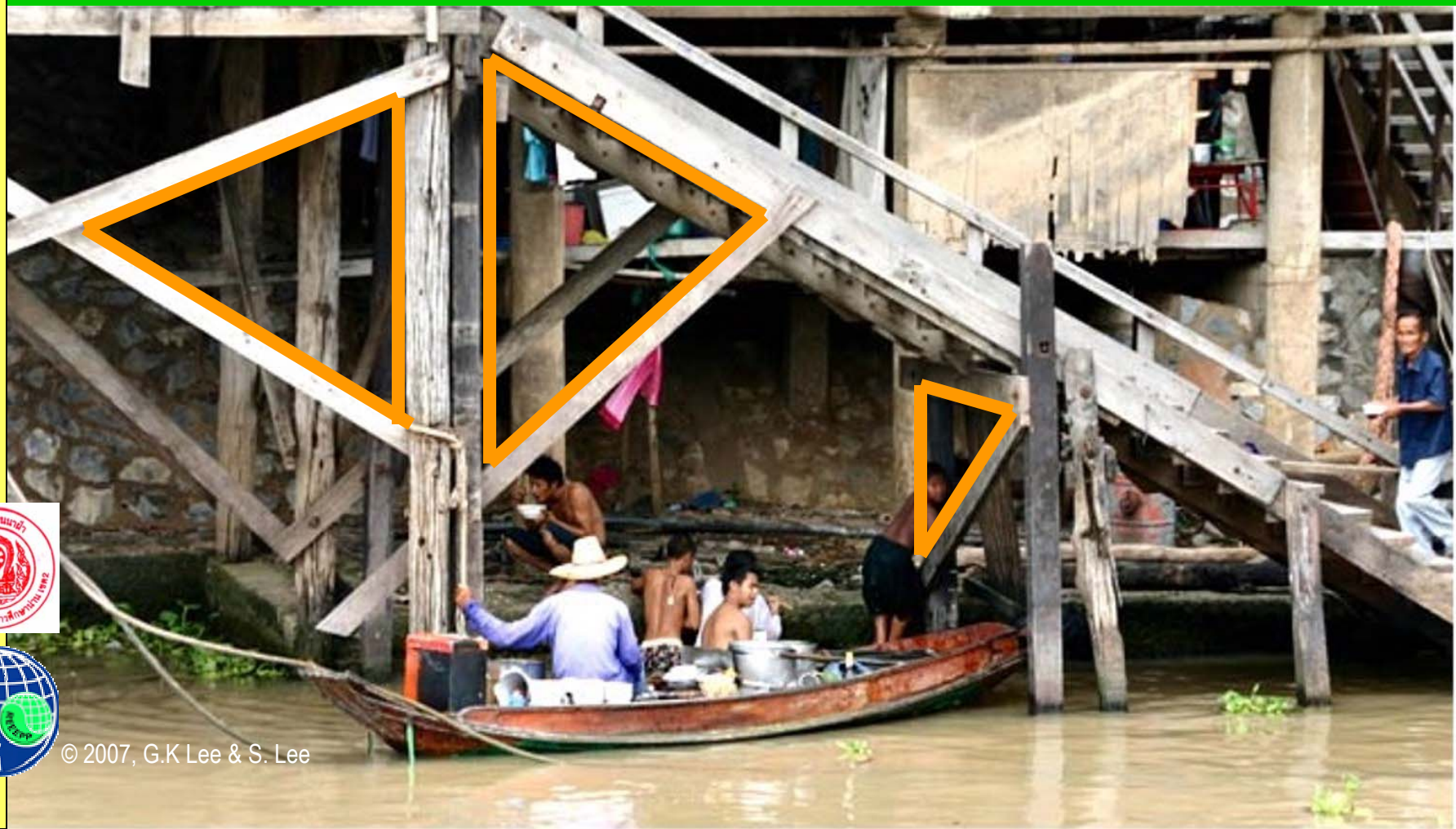

© 2007, G.K Lee & S. Lee

What shape do you see?

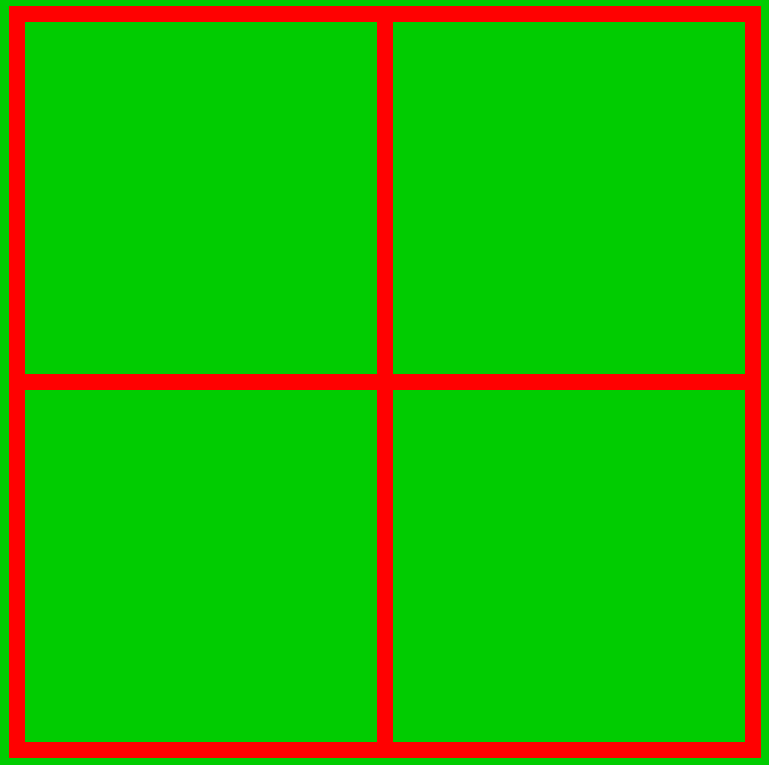

© 2007, G.K Lee & S. Lee

These are squares.

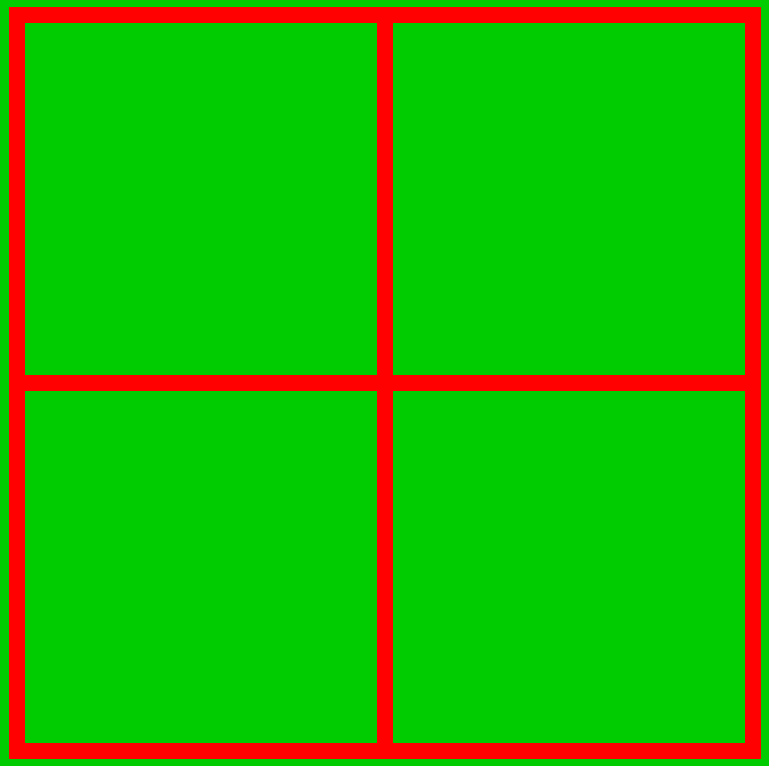

How many squares do you see?

© 2007, G.K Lee & S. Lee

There are five squares.

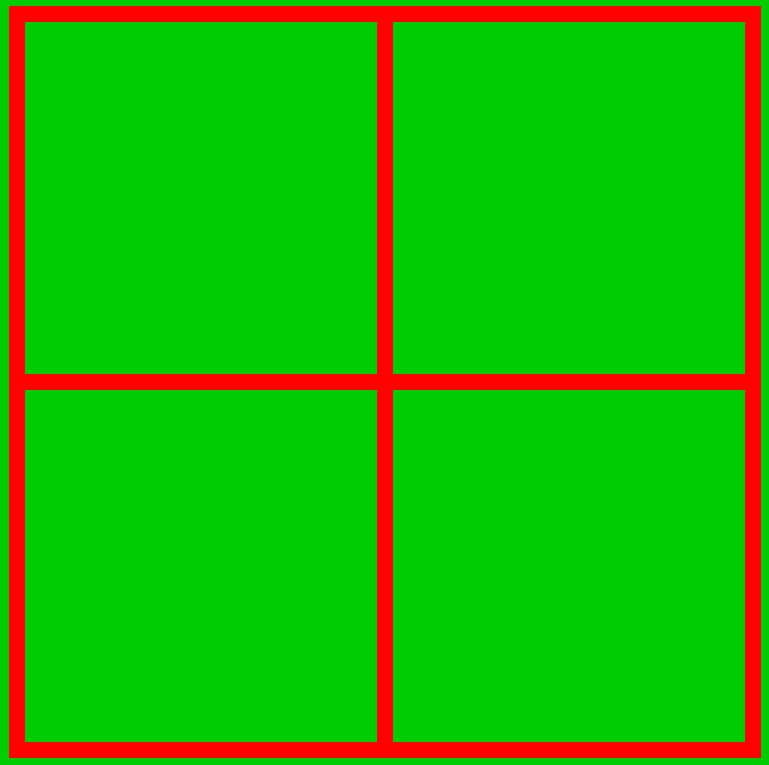

Can you see them?

© 2007, G.K Lee & S. Lee

Count them.

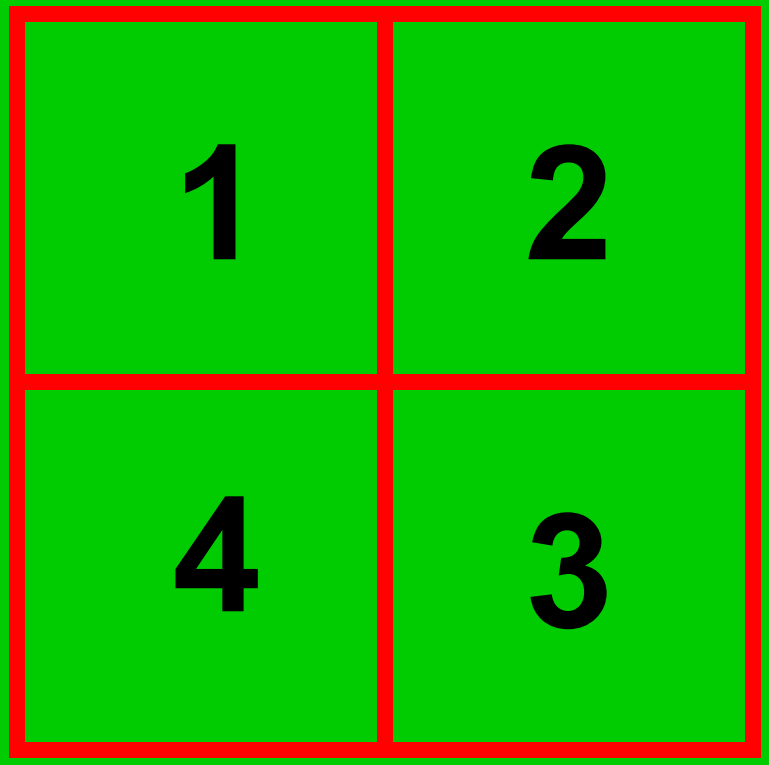

© 2007, G.K Lee & S. Lee

Count them.

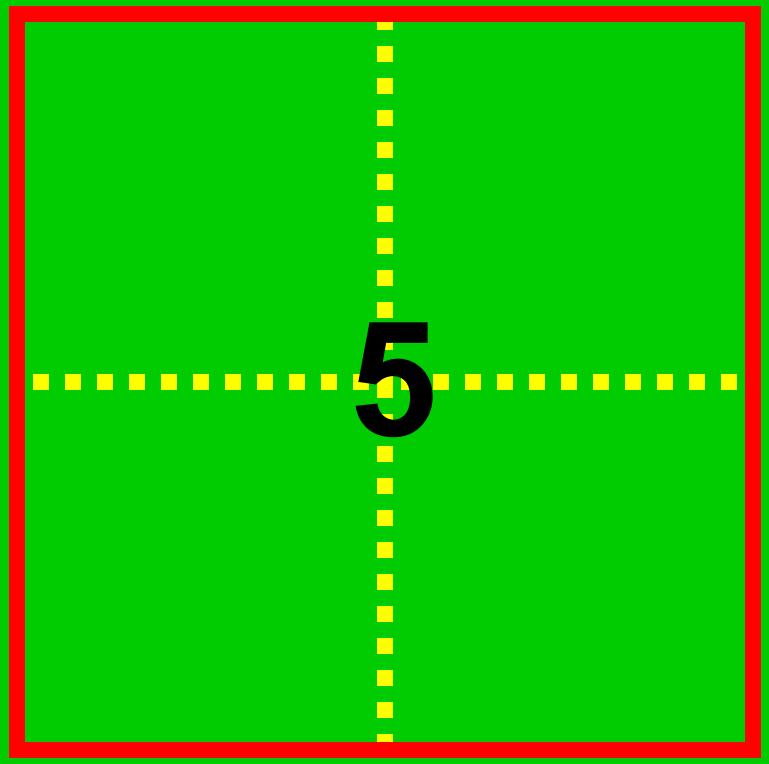

© 2007, G.K Lee & S. Lee

RTC-TH

Rural Training Center-Thailand is dedicated to providing community-based environmental education for the self-sufficiency and sustainability of small rural family farms

© 2007, G.K Lee & S. Lee

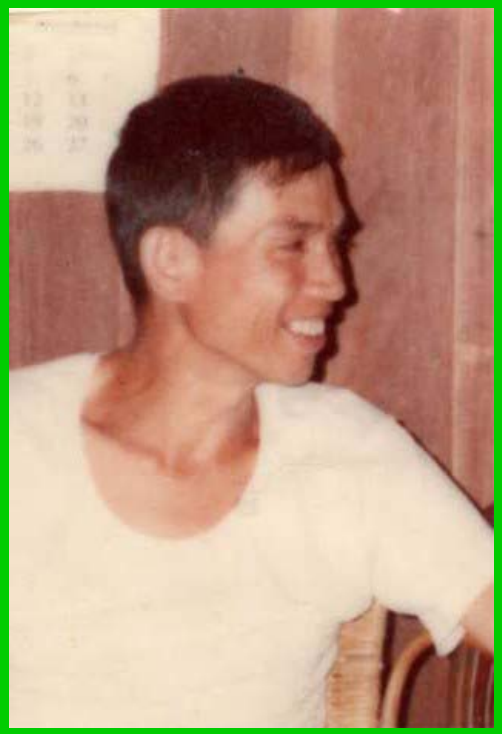

The RTC-TH was created to honor the memory of Mr. Tang Suttisan, a father, a farmer, and a man who valued education and used it in starting his family farm

© 2007, G.K Lee & S. Lee

REEEPP

Rural Environmental Education Enhancement Pilot Program

An innovative, non-traditional community-based environmental education program integrating math, science, geography, English language, and technology lessons for environmental stewardship using interactive experiential learning in outdoor settings at Ban Na Fa Elementary School, Nan Province, Thailand..

© 2007, G.K Lee & S. Lee

The End

© 2007, G.K Lee & S. Lee